# Working with Time

## Higher Ability

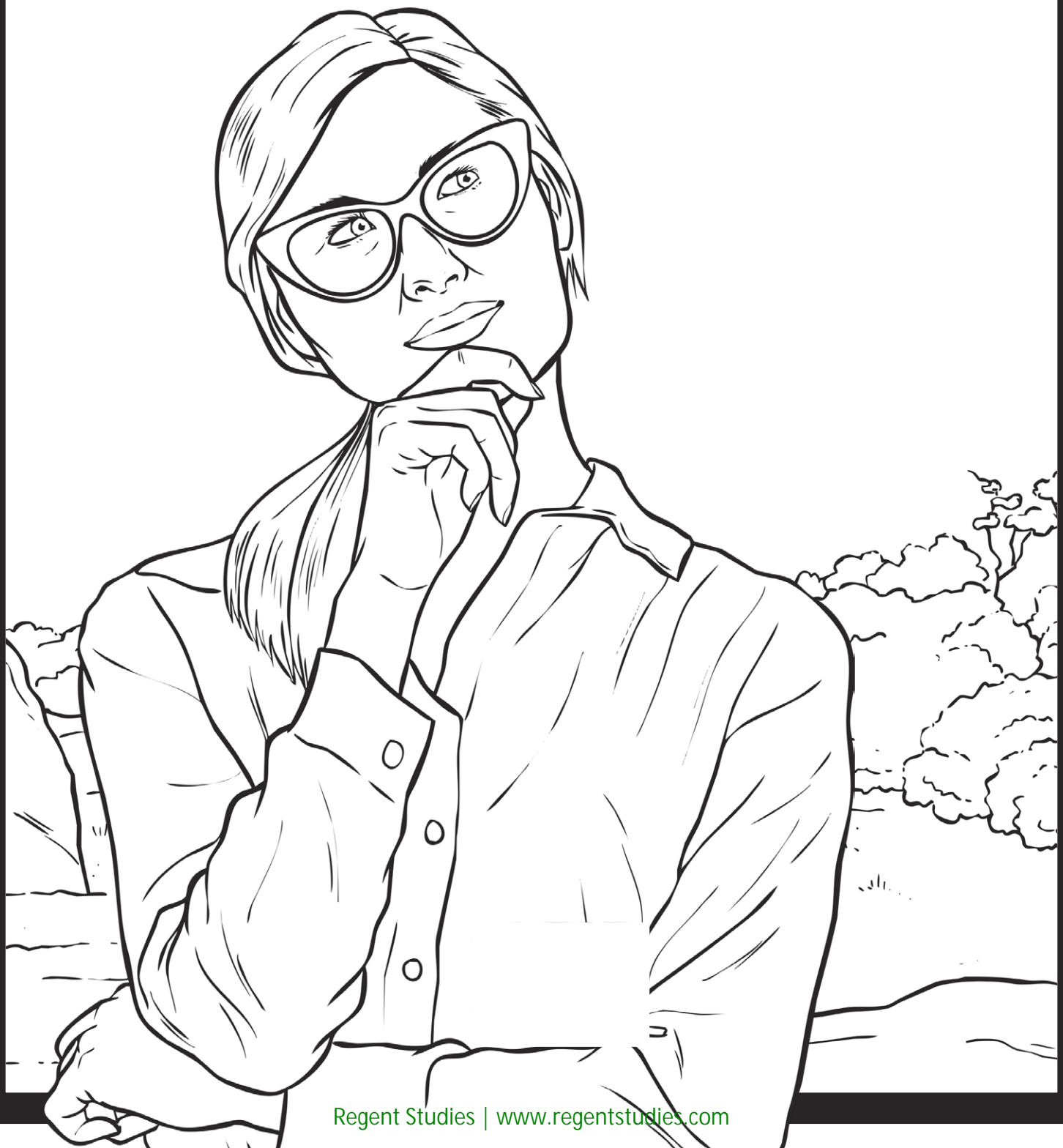

# Read, Write and Compare the Time: Before and After

Read the clock and work out the time before or after. Write your answer in 24-hour format.

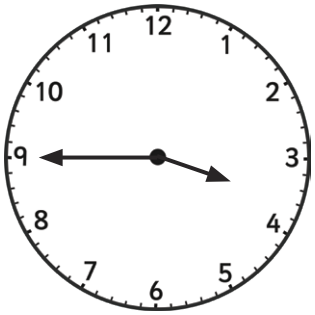

Twenty minutes after

_____

_____

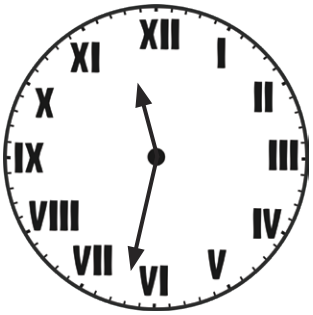

One hour and fifty minutes before

_____

_____

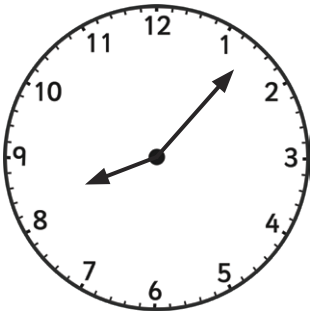

3 hours and 27 minutes after

_____

_____

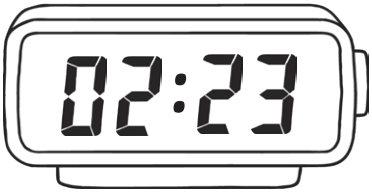


Ninety minutes before

_____

_____

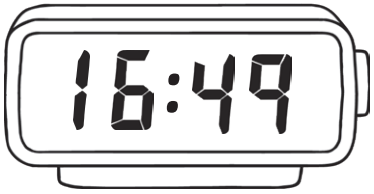


One hour and forty-two minutes after

_____

_____

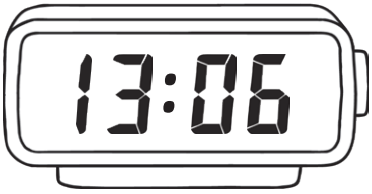


93 minutes before

_____

_____

Draw or write the time on the clock.

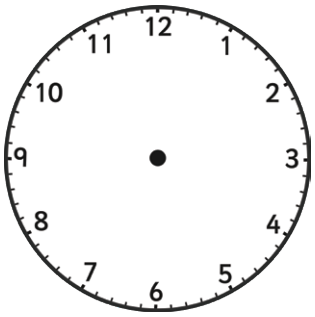


Twenty minutes after 14:52

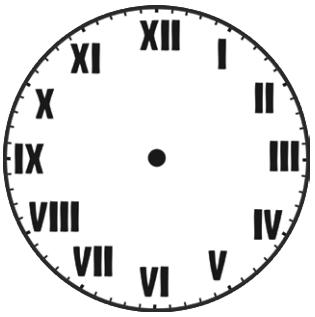


One hour and twenty minutes before 5:19 a.m.

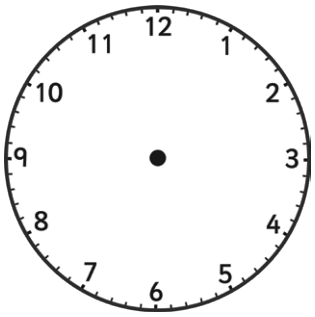


5 hours and 40 minutes after 19:44

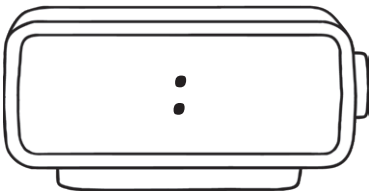

Eighty minutes before 10:15 a.m.

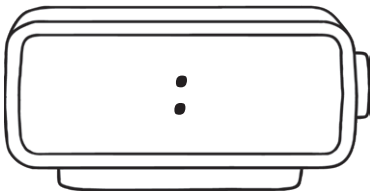

Two hours and forty-six minutes before 20:04

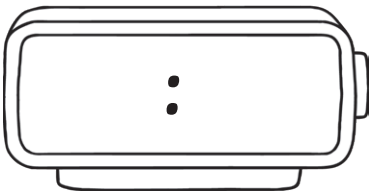

104 minutes after 22:42

# Read, Write and Compare the Time: What's the Difference?

All clocks show the time on the same day unless indicated.

Write the difference between each pair of clocks in:

a) hours and minutes

b) minutes alone

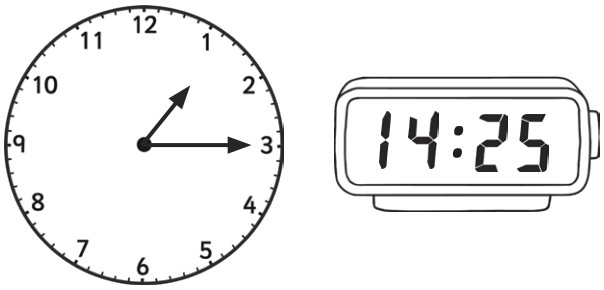

Afternoon

a) _____

b) _____

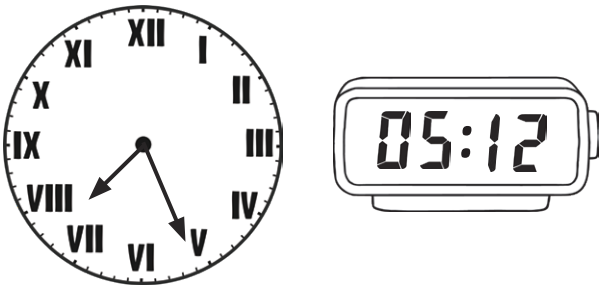

Morning

a) _____

b) _____

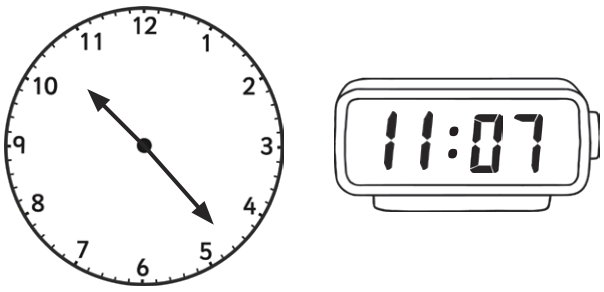

Morning

a) _____

b) _____

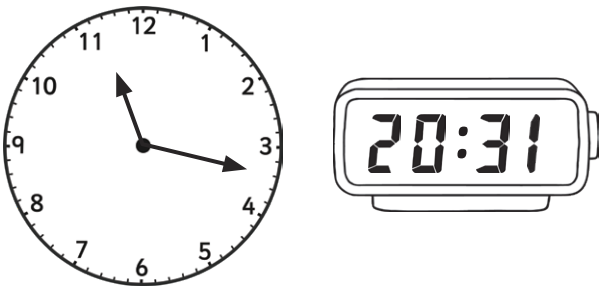

Evening

a) _____

b) _____

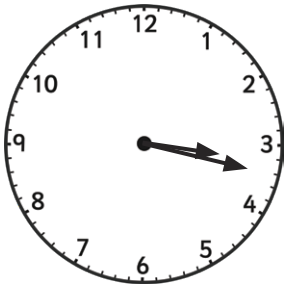

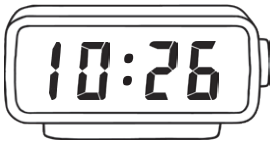


Afternoon

a) _____

b) _____

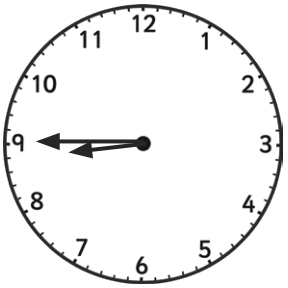

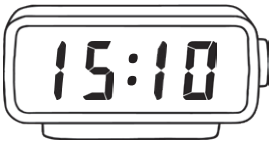


Morning

a) _____

b) _____

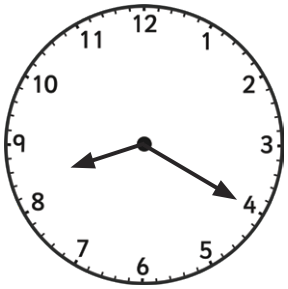

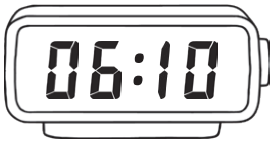


The next day

Evening

a) _____

b) _____

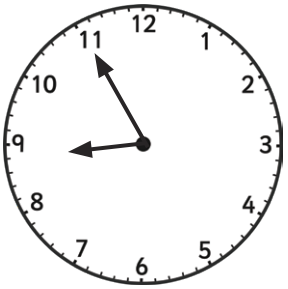

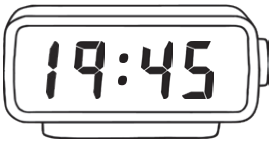


The previous day

Morning

a) _____

b) _____

# Read, Write and Compare the Time: Before and After Answers

Read the clock and work out the time before or after. Write your answer in 24-hour format.

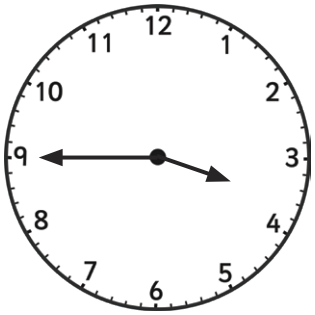

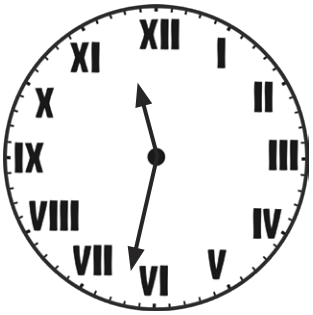

Twenty minutes after

**04:05 or 16:05**

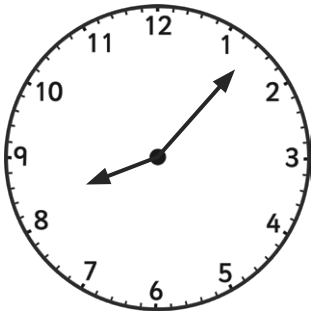

One hour and fifty minutes before

**09:42 or 21:42**

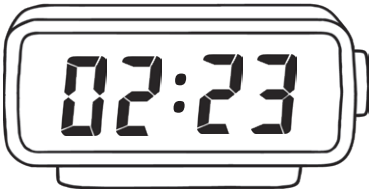

3 hours and 27 minutes after

**11:34 or 23:34**

Ninety minutes before

**00:53**

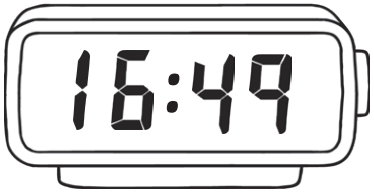


One hour and forty-two minutes after

**18:31**

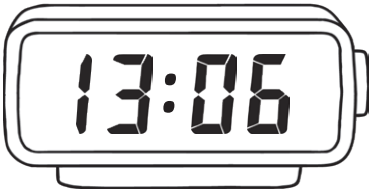


93 minutes before

**11:33**

# Read, Write and Compare the Time: Before and After Answers

Draw or write the time on the clock.

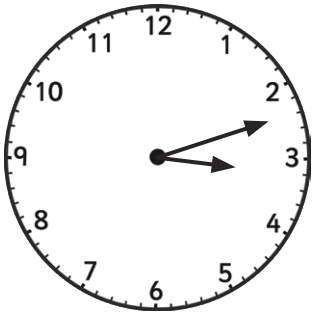

Twenty minutes after 14:52

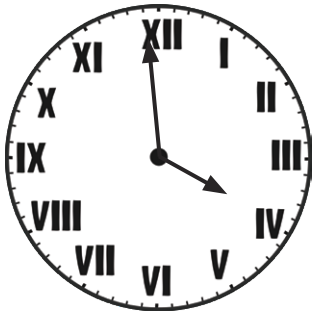

One hour and twenty minutes before 5:19 a.m.

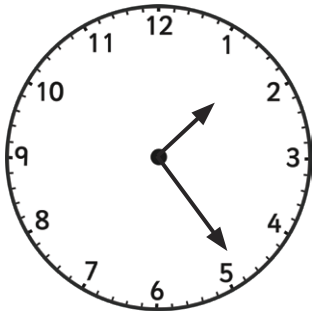

5 hours and 40 minutes after 19:44

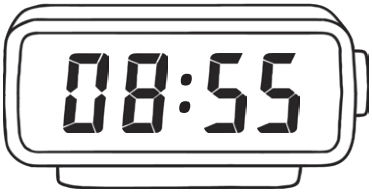


Eighty minutes before 10:15 a.m.

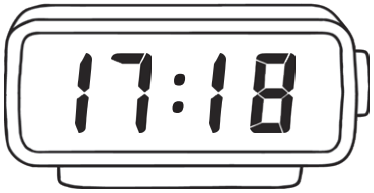


Two hours and forty-six minutes before 20:04

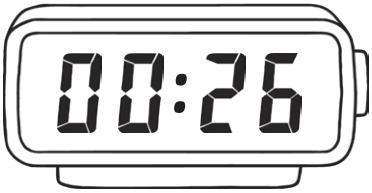


104 minutes after 22:42

# Read, Write and Compare the Time: What's the Difference? Answers

All clocks show the time on the same day unless indicated.

Write the difference between each pair of clocks in:

a) hours and minutes

b) minutes alone

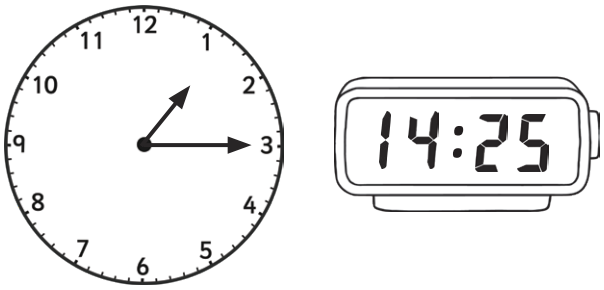

Afternoon

a) **1 hour 10 minutes**

b) **70 minutes**

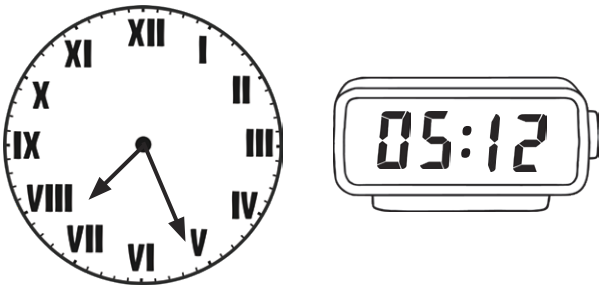

Morning

a) **2 hours 14 minutes**

b) **134 minutes**

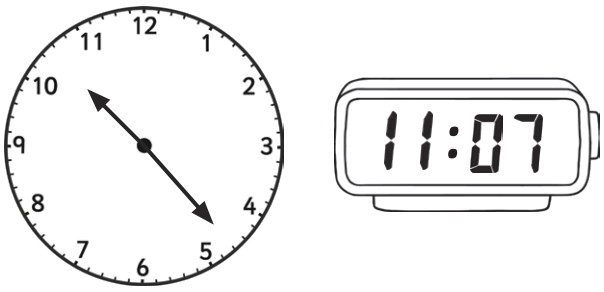

Morning

a) **44 minutes**

b) **44 minutes**

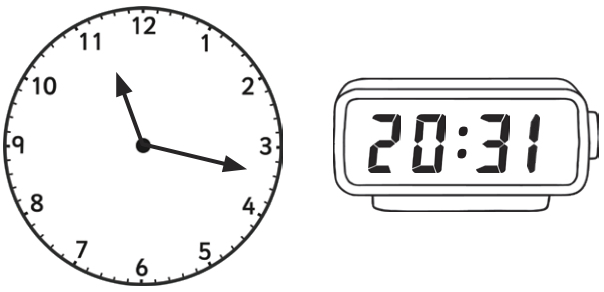

Evening

a) **2 hours 46 minutes**

b) **166 minutes**

# Read, Write and Compare the Time: What's the Difference? Answers

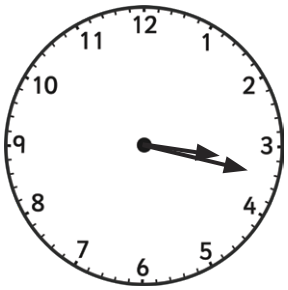


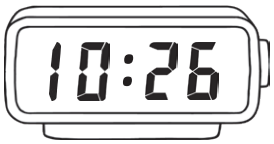


Afternoon

a) **4 hours 51 minutes**

b) **291 minutes**

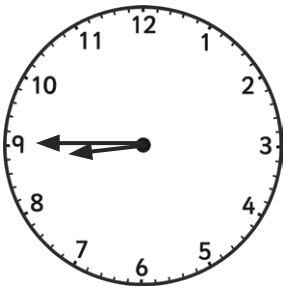


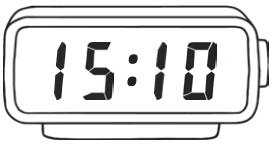


Morning

a) **6 hours 25 minutes**

b) **385 minutes**

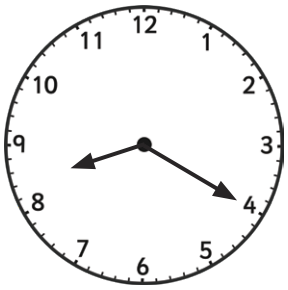


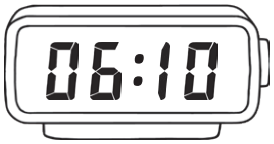


The next day

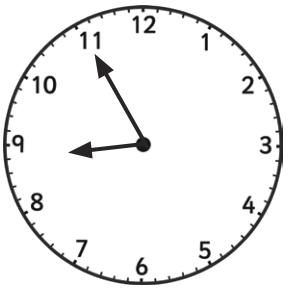

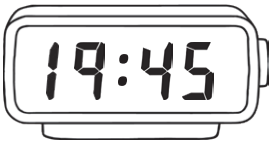

Evening

a) **9 hours 50 minutes**

b) **590 minutes**

The previous day

Morning

a) **13 hours 10 minutes**

b) **790 minutes**

# Tell the Time: Writing the Time

Write the time that is **1 hour before** the time on each clock.

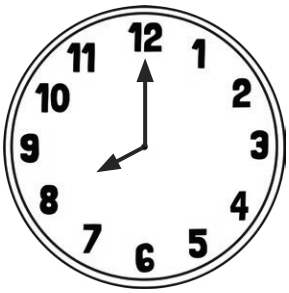

_____

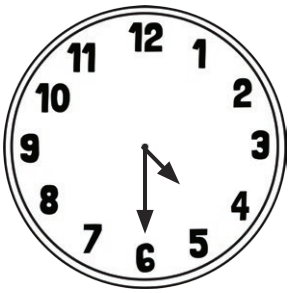

_____

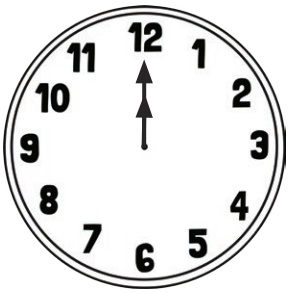

_____

Write the time that is **1 hour after** the time on each clock.

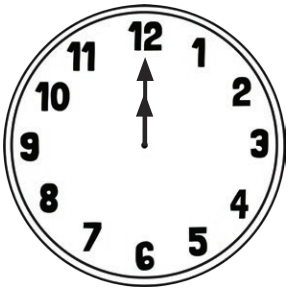

_____

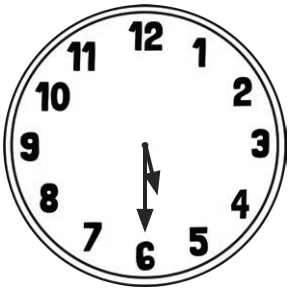

_____

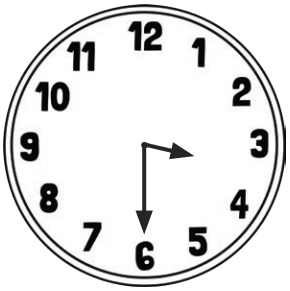

_____

Write the time that is **2 hours before** the time on each clock.

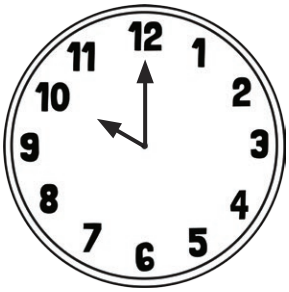

_____

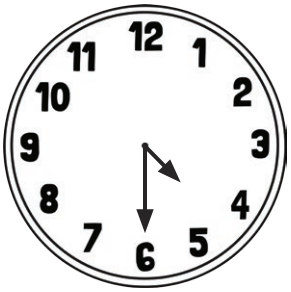

_____

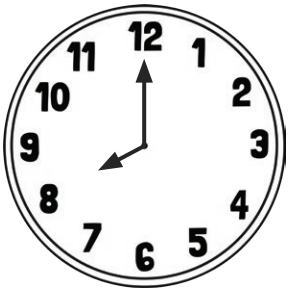

_____

Write the time that is **2 hours after** the time on each clock.

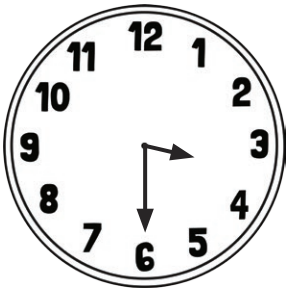

_____

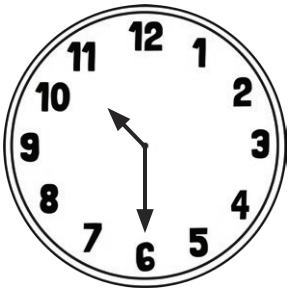

_____

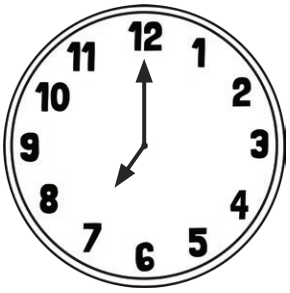

_____

# Tell the Time: Drawing the Time

Draw the time on each clock that is **1 hour before** the given time.

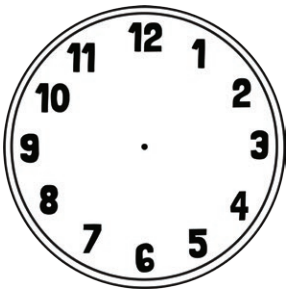

4 o'clock

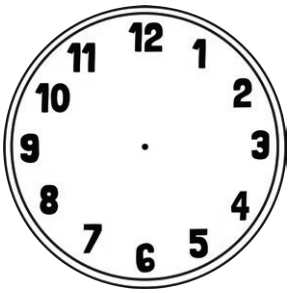

half past 1

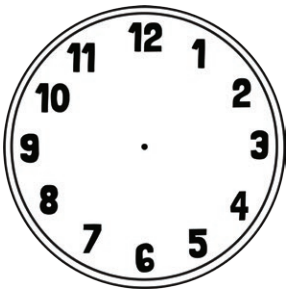

10 o'clock

Draw the time on each clock that is **1 hour after** the given time.

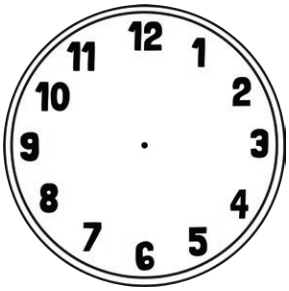

9 o'clock

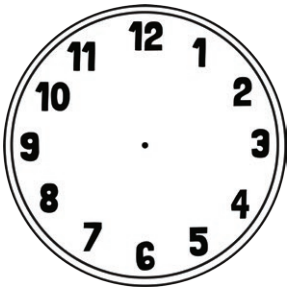

half past 2

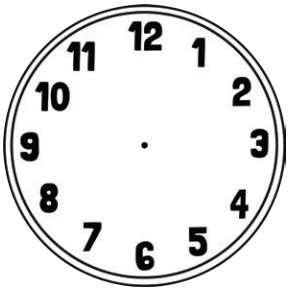

half past 11

Draw the time on each clock that is **2 hours before** the given time.

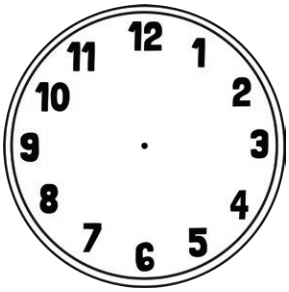

3 o'clock

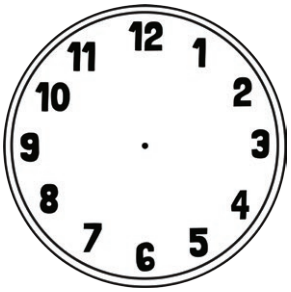

half past 12

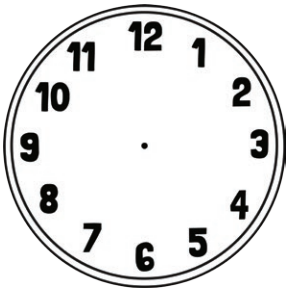

6 o'clock

Draw the time on each clock that is **2 hours after** the given time.

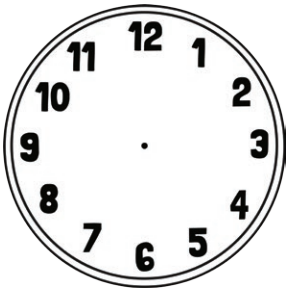

half past 7

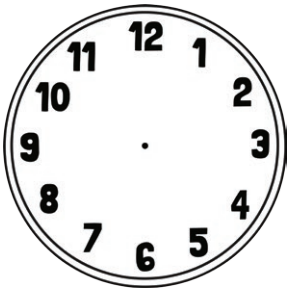

half past 5

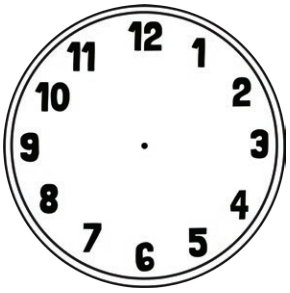

8 o'clock

# Writing the Time **Answers**

Write the time that is **1 hour before** the time on each clock.

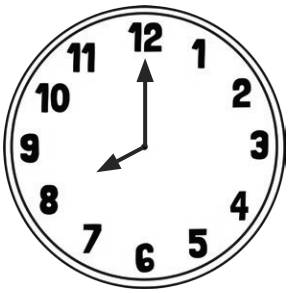

7 o'clock

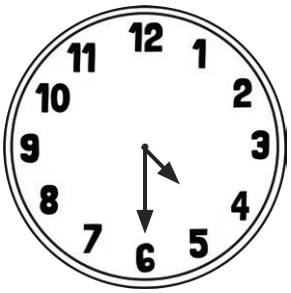

half past 3

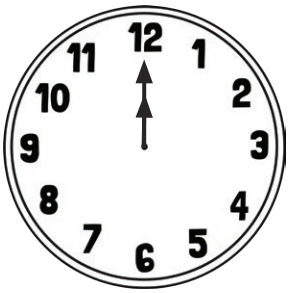

11 o'clock

Write the time that is **1 hour after** the time on each clock.

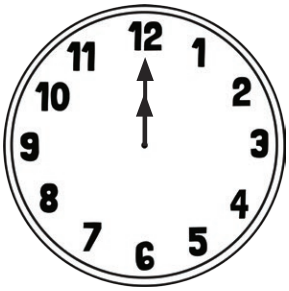

1 o'clock

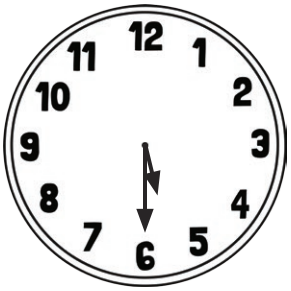

half past 6

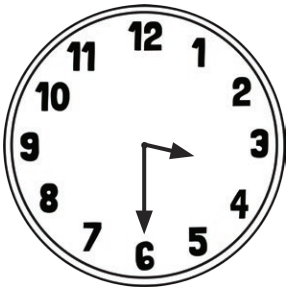

half past 4

Write the time that is **2 hours before** the time on each clock.

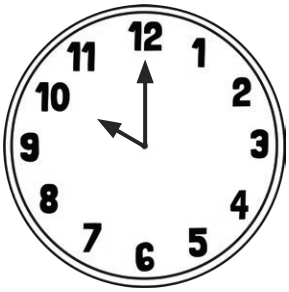

8 o'clock

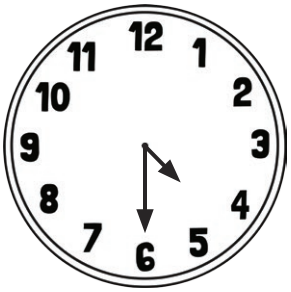

half past 2

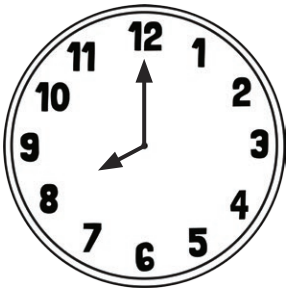

6 o'clock

Write the time that is **2 hours after** the time on each clock.

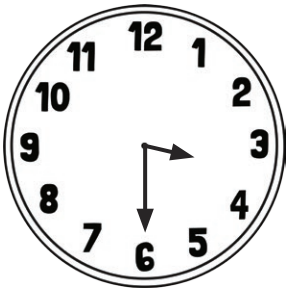

half past 5

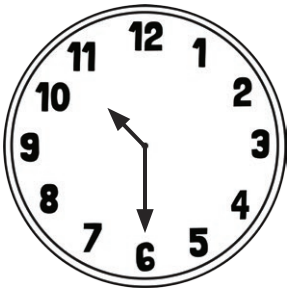

half past 12

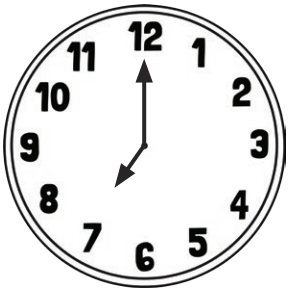

9 o'clock

# Drawing the Time **Answers**

Draw the time on each clock that is **1 hour before** the given time.

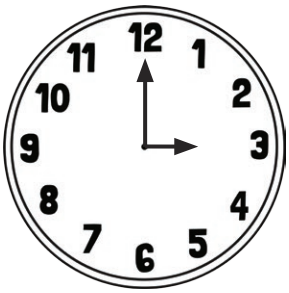

4 o'clock

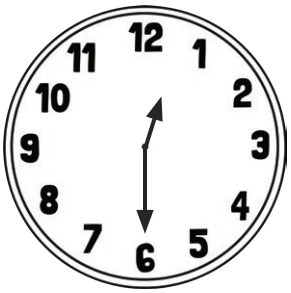

half past 1

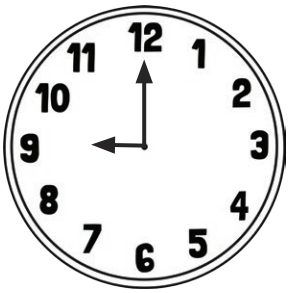

10 o'clock

Draw the time on each clock that is **1 hour after** the given time.

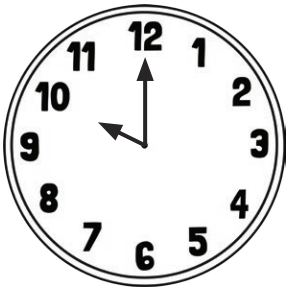

9 o'clock

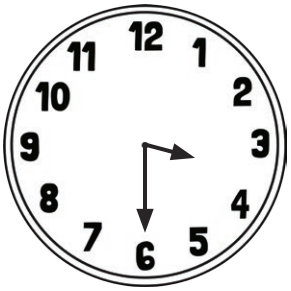

half past 2

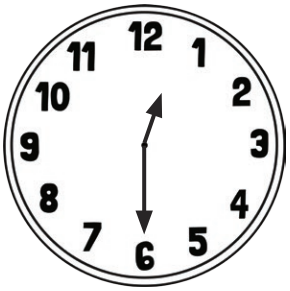

half past 11

Draw the time on each clock that is **2 hours before** the given time.

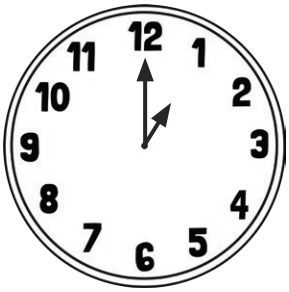

3 o'clock

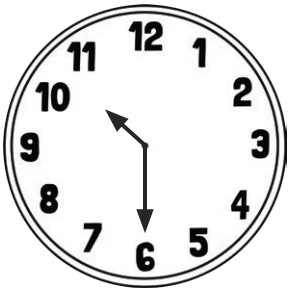

half past 12

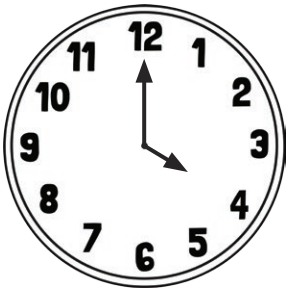

6 o'clock

Draw the time on each clock that is **2 hours after** the given time.

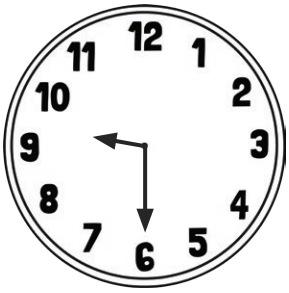

half past 7

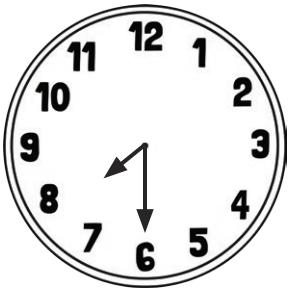

half past 5

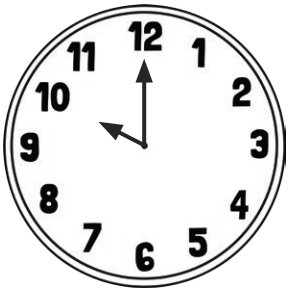

8 o'clock

# Tell the Time: Writing the Time

Write the time...

1 hour before

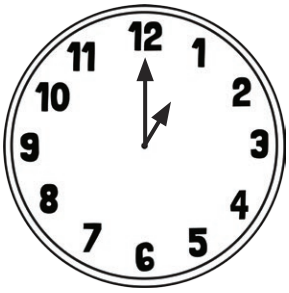

1 hour after

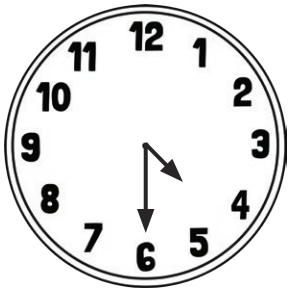

3 hours before

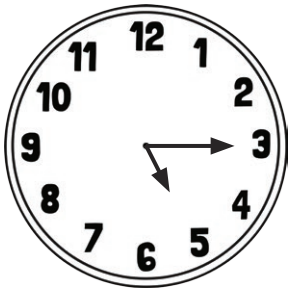

4 hours after

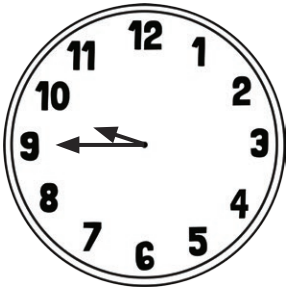

20 minutes before

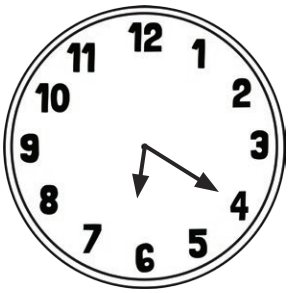

40 minutes after

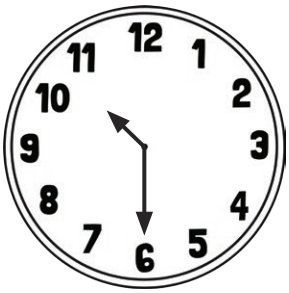

half an hour before

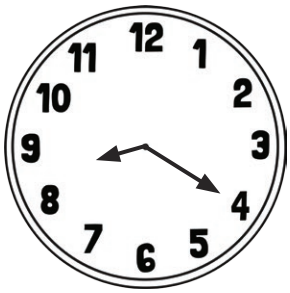

three quarters of an hour after

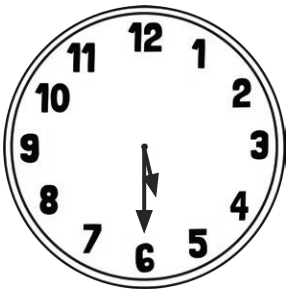

one hour and a half before

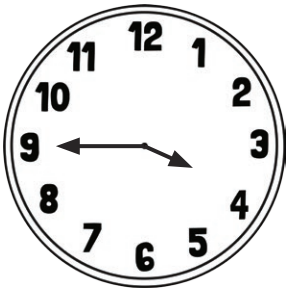

two and a half hours after

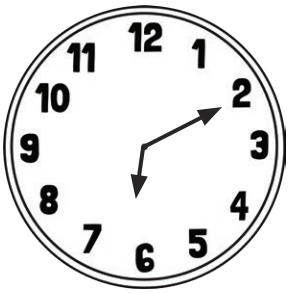

two hours, 40 minutes after

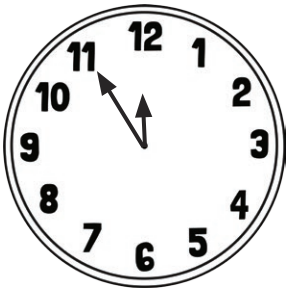

one hour fifty-five minutes before

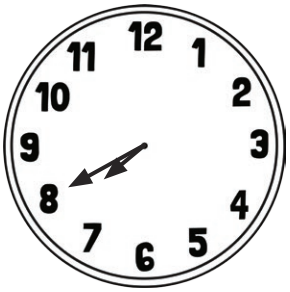

# Tell the Time: Drawing the Time

Draw the time...

1 hour before 4 o'clock

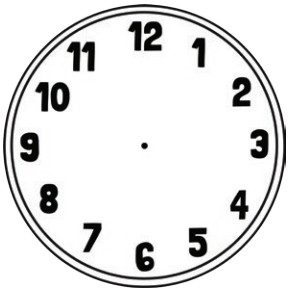

1 hour after half past 8

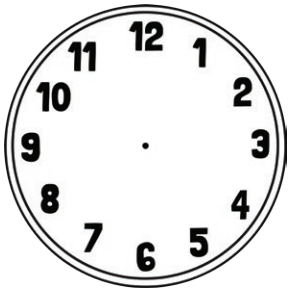

3 hours before quarter past 3

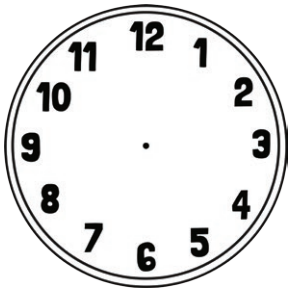

4 hours after quarter to 7

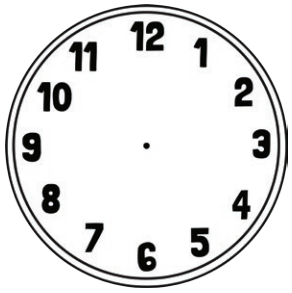

40 minutes before 5:40

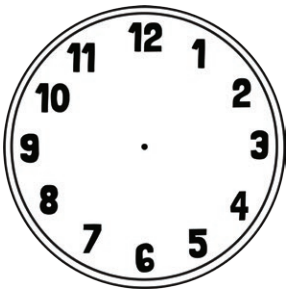

40 minutes after 2:05

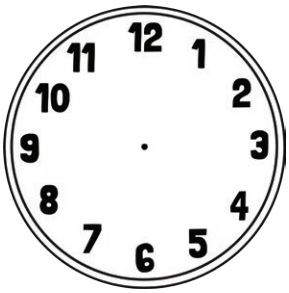

half an hour before 9:20

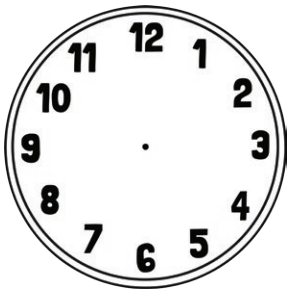

three quarters of an hour after 3:05

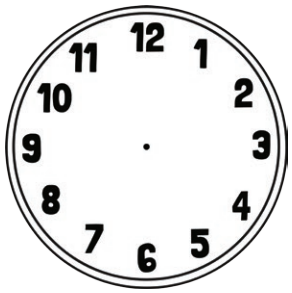

one hour and a half before 6:50

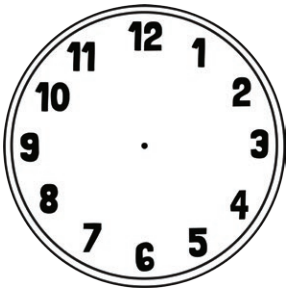

two and a half hours after 11:10

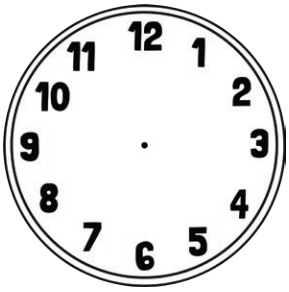

two hours, 40 minutes after 1:35

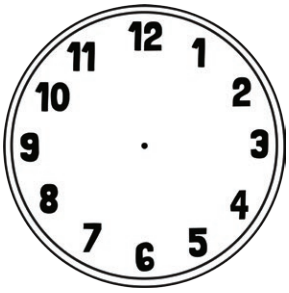

one hour fifty-five minutes before 3:25

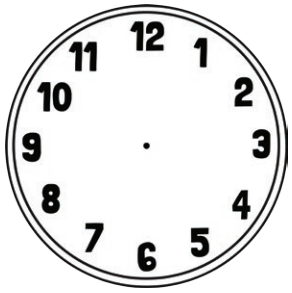

# Writing the Time **Answers**

Write the time...

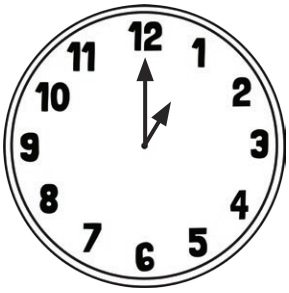

**1 hour before**

12 o'clock

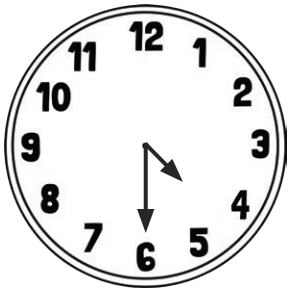

**1 hour after**

half past 5

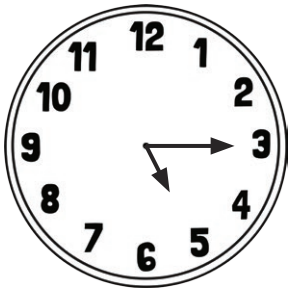

**3 hours before**

quarter past 2

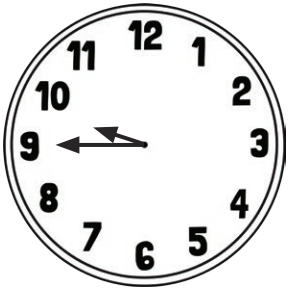

**4 hours after**

quarter to 2

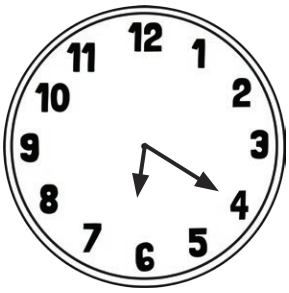

**20 minutes before**

6 o'clock

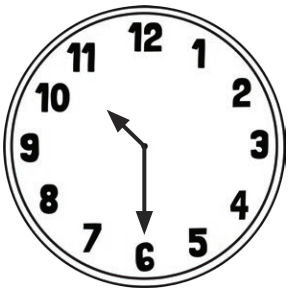

**40 minutes after**

11:10

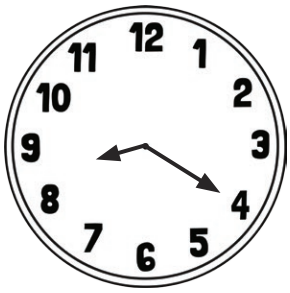

**half an hour before**

7:50

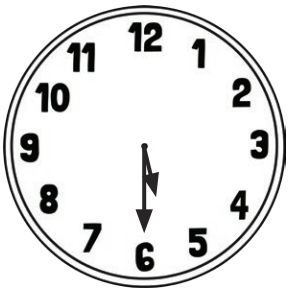

**three quarters of an hour after**

6:15

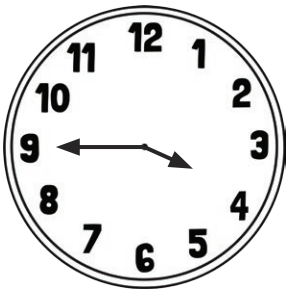

**one hour and a half before**

2:15

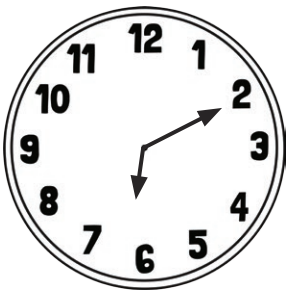

**two and a half hours after**

8:40

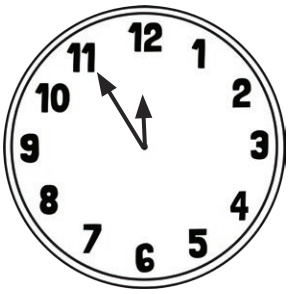

**two hours, 40 minutes after**

2:35

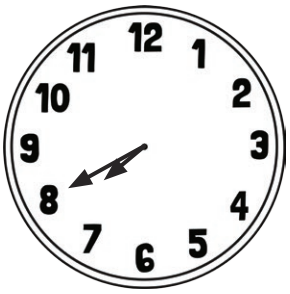

**one hour fifty-five minutes before**

5:45

# Drawing the Time **Answers**

Draw the time...

1 hour before 4 o'clock

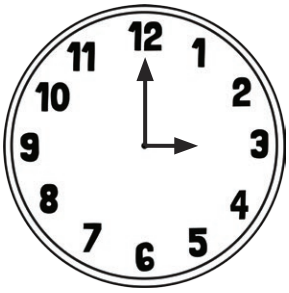

1 hour after half past 8

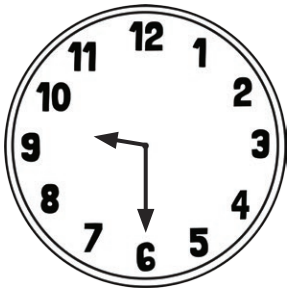

3 hours before quarter past 3

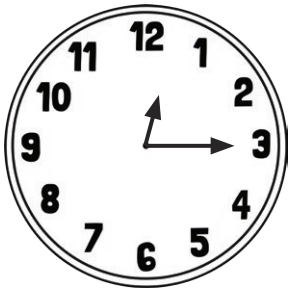

4 hours after quarter to 7

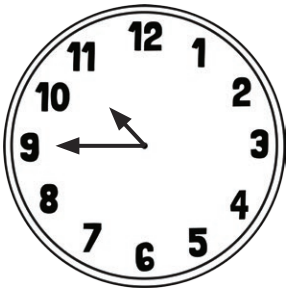

40 minutes before 5:40

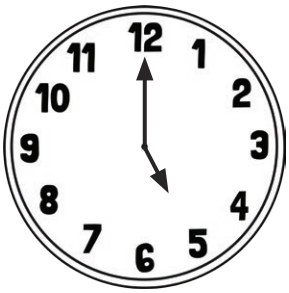

40 minutes after 2:05

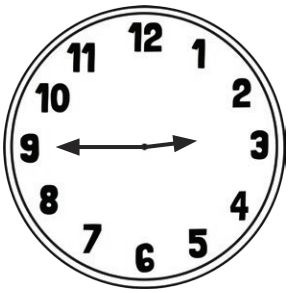

half an hour before 9:20

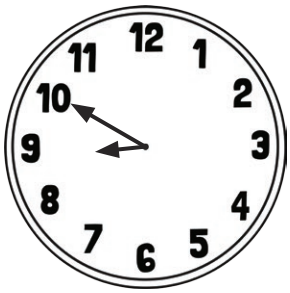

three quarters of an hour after 3:05

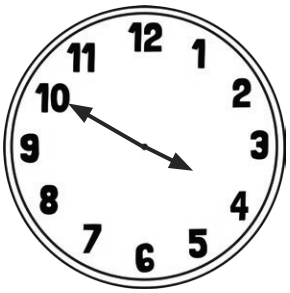

one hour and a half before 6:50

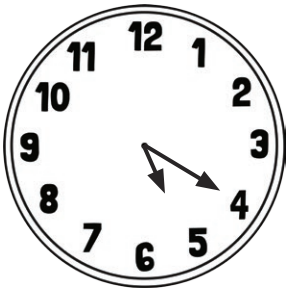

two and a half hours after 11:10

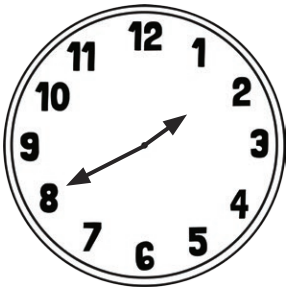

two hours, 40 minutes after 1:35

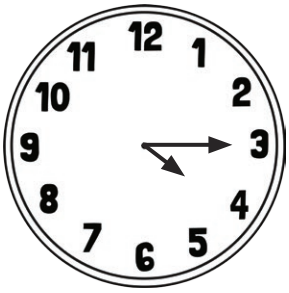

one hour fifty-five minutes before 3:25

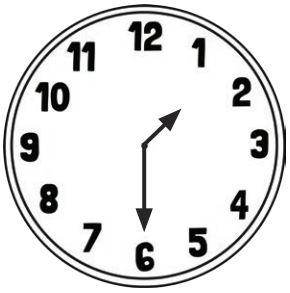

# Tell the Time in 24-Hour Format: Writing the Time Before and After

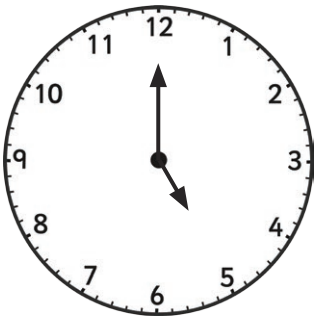

Tell the time on each clock, follow the instruction, and write in 24-hour format.
All the times are between noon and midnight.

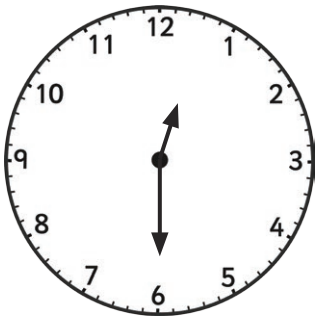

45 minutes before:

1 hour after:

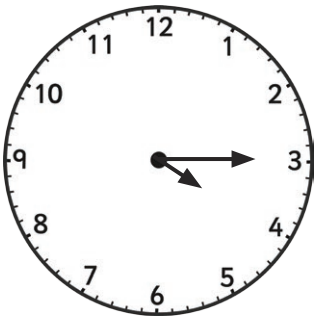

35 minutes before:

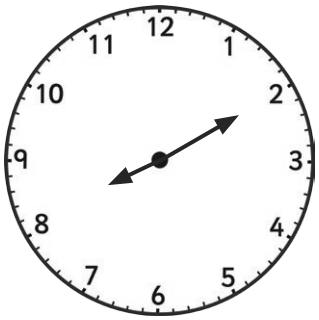

an hour and a half after

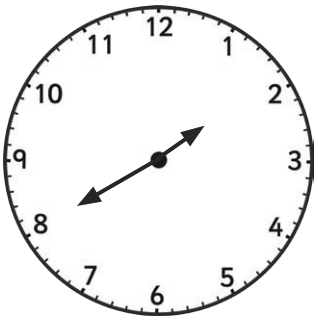

25 minutes before:

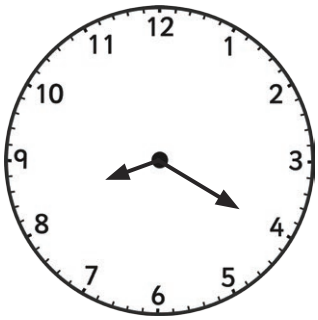

55 minutes after:

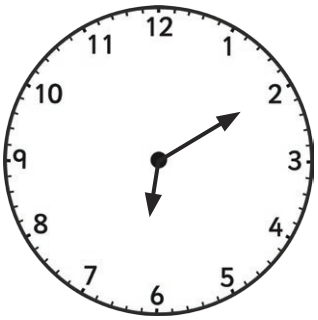

40 minutes before:

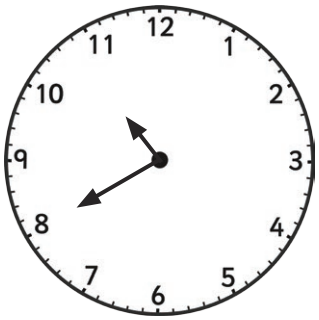

an hour and a quarter after:

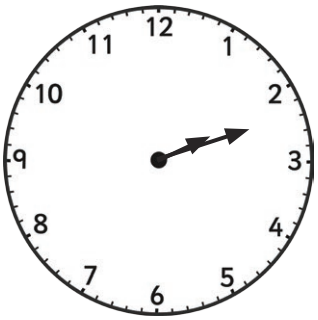

19 minutes before:

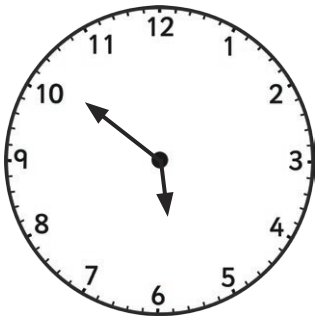

48 minutes after:

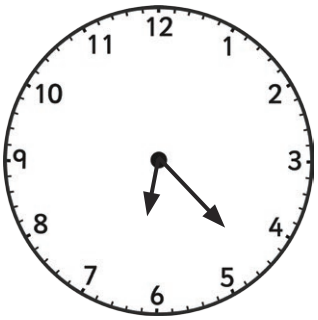

62 minutes before:

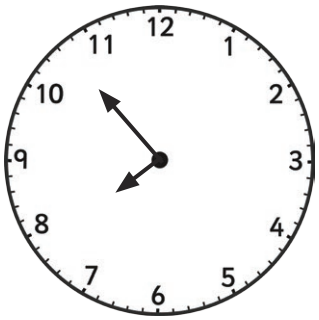

94 minutes after:

# Tell the Time in 24-Hour Format: Drawing the Time Before and After

Draw the time on each clock.

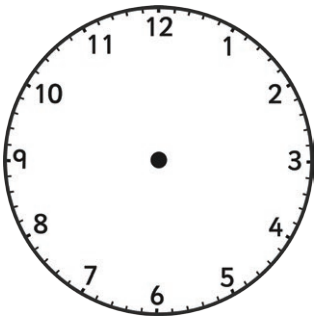

1 hour before
14:00

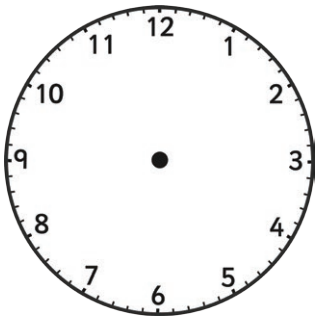

45 minutes after
15:15

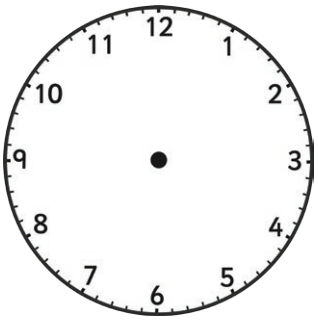

15 minutes before
20:10

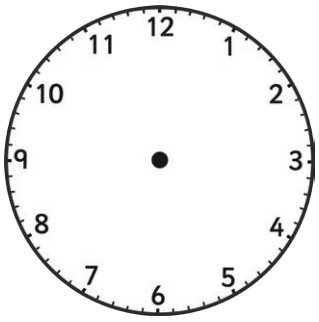

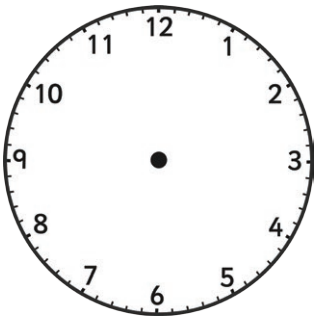

an hour and a quarter
after 19:50

25 minutes before
13:10

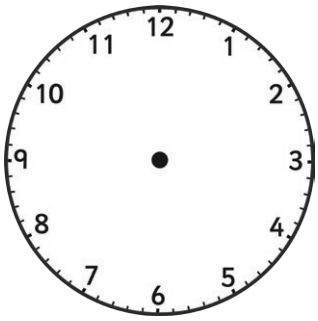

50 minutes after
22:35

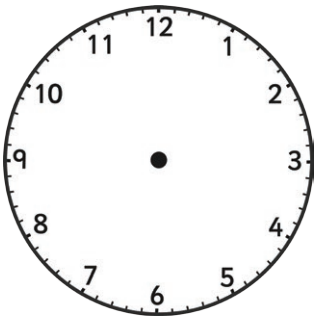

35 minutes before
16:50

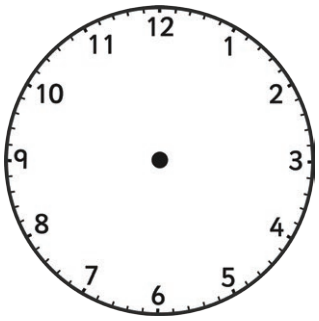

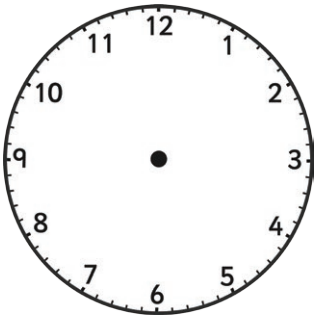

an hour and 50
minutes after 20:25

16 minutes before
12:56

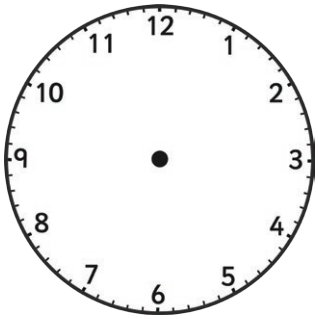

34 minutes after
19:52

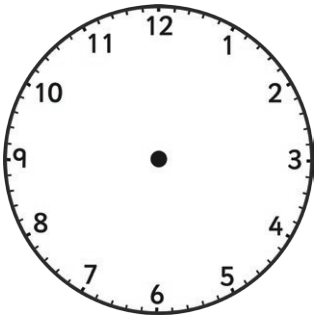

69 minutes before
16:23

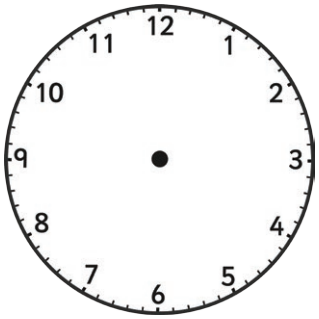

101 minutes after
18:54

# Tell the Time in 24-Hour Format:
## Writing the Time Before and After Answers

Tell the time on each clock, follow the instruction, and write in 24-hour format.
All the times are between noon and midnight.

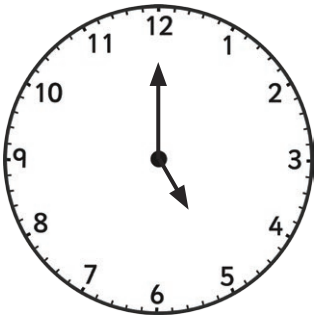

45 minutes before:

**16:15**

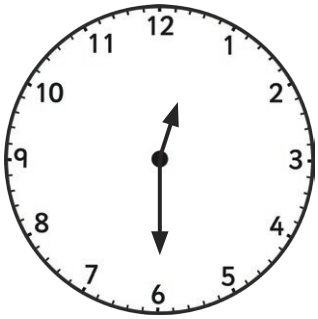

1 hour after:

**13:30**

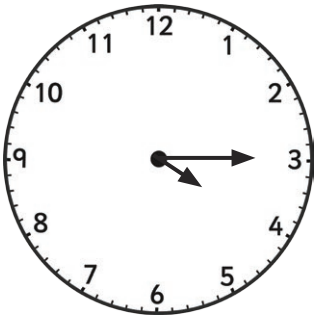

35 minutes before:

**15:40**

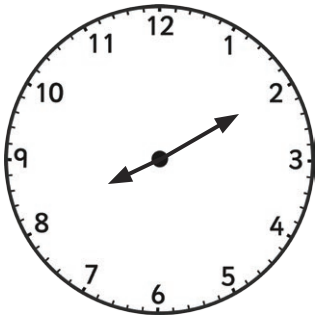

an hour and a half after:

**21:40**

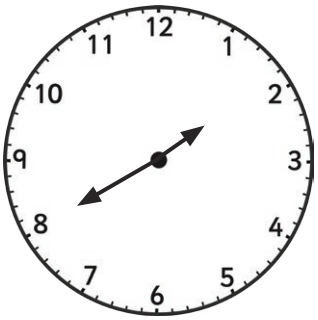

25 minutes before:

**13:15**

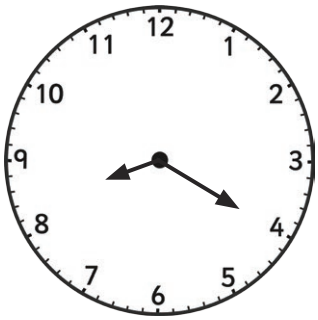

55 minutes after:

**21:15**

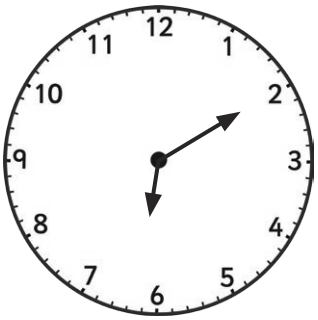

40 minutes before:

**17:30**

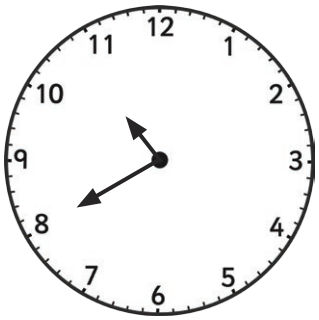

an hour and a quarter after:

**23:55**

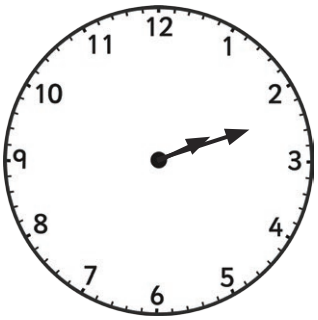

19 minutes before:

**13:53**

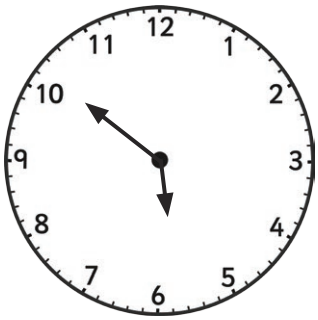

48 minutes after:

**18:39**

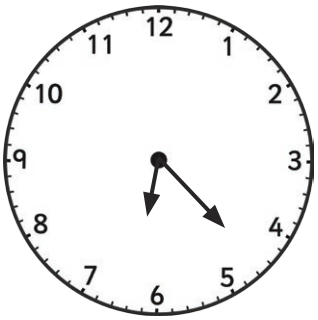

62 minutes before:

**17:21**

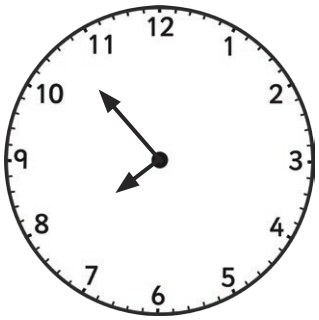

94 minutes after:

**21:27**

# Tell the Time in 24-Hour Format:
## Drawing the Time Before and After Answers

Draw the time on each clock.

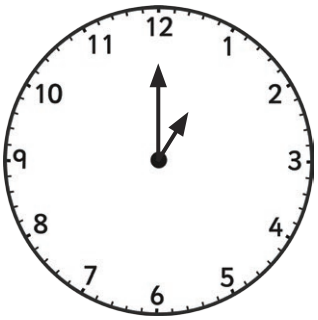

1 hour before
14:00

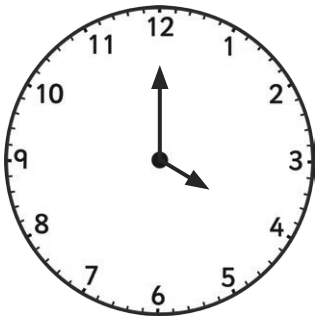

45 minutes after
15:15

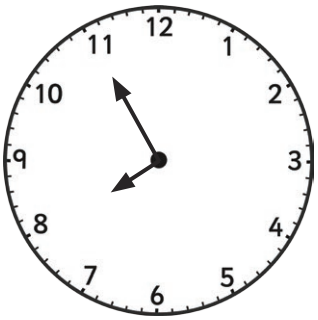

15 minutes before
20:10

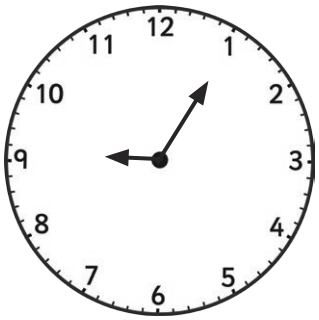

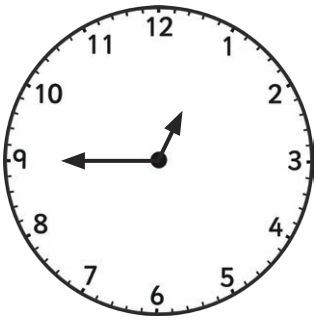

an hour and a quarter
after 19:50

25 minutes before
13:10

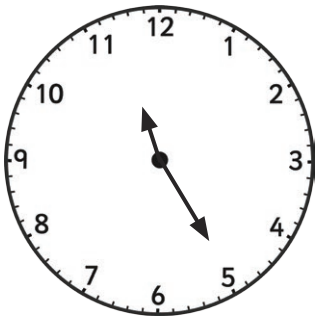

50 minutes after
22:35

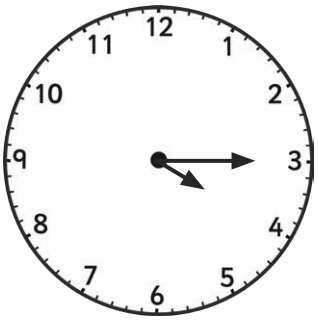

35 minutes before
16:50

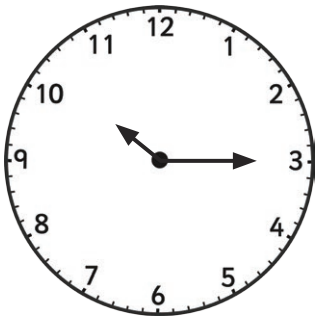

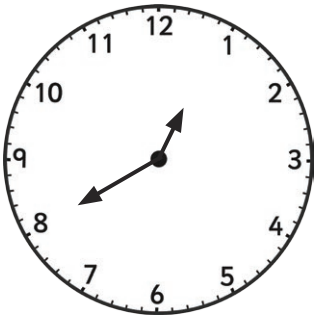

an hour and 50
minutes after 20:25

16 minutes before
12:56

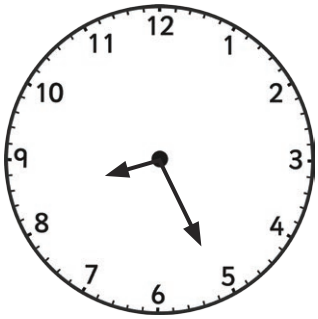

34 minutes after
19:52

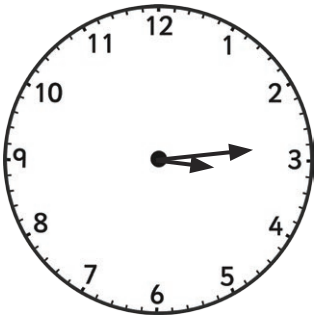

69 minutes before
16:23

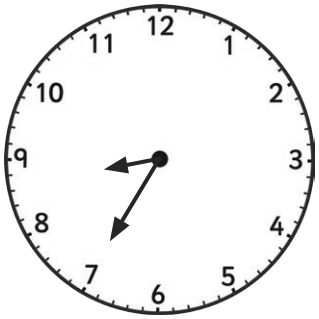

101 minutes after
18:54

# Read, Write and Compare the Time: Before and After

Read the clock and work out the time before or after. Write your answer in 24-hour format.

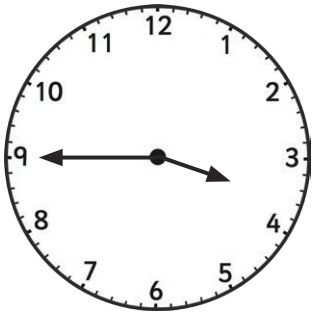

Twenty minutes after

_____

_____

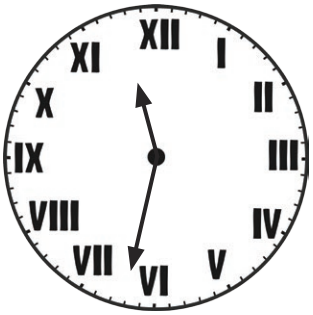

One hour and fifty minutes before

_____

_____

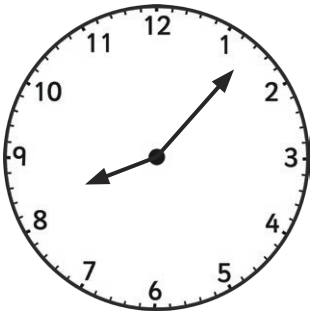

3 hours and 27 minutes after

_____

_____

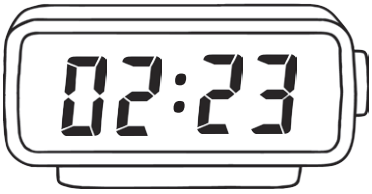


Ninety minutes before

_____

_____

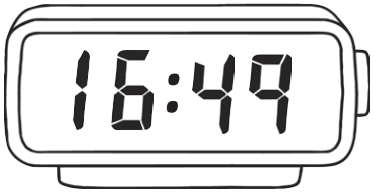


One hour and forty-two minutes after

_____

_____

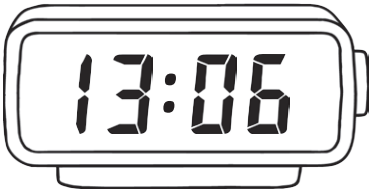


93 minutes before

_____

_____

Draw or write the time on the clock.

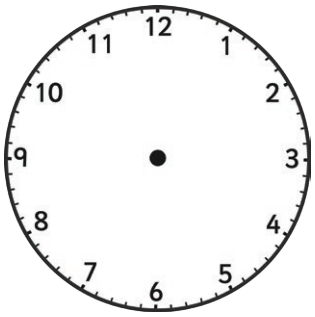


Twenty minutes after 14:52

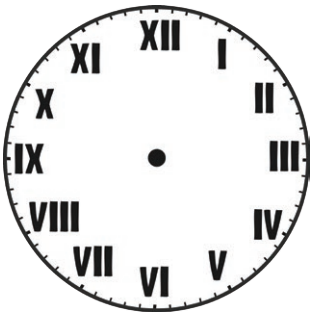


One hour and twenty minutes before 5:19 a.m.

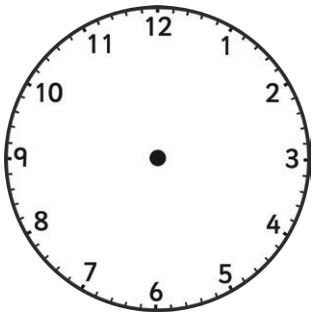


5 hours and 40 minutes after 19:44

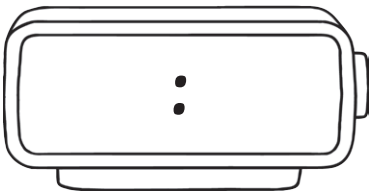

Eighty minutes before 10:15 a.m.

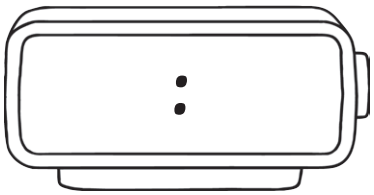

Two hours and forty-six minutes before 20:04

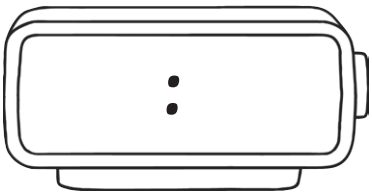

104 minutes after 22:42

# Read, Write and Compare the Time: What's the Difference?

All clocks show the time on the same day unless indicated.

Write the difference between each pair of clocks in:

a) hours and minutes

b) minutes alone

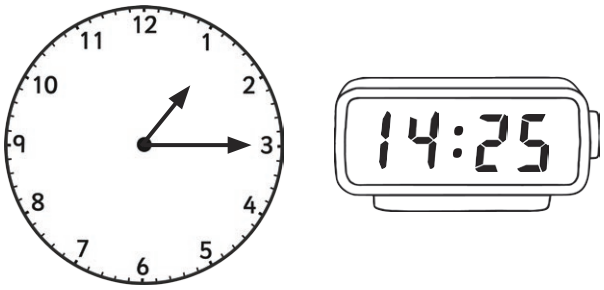

Afternoon

a) _____

b) _____

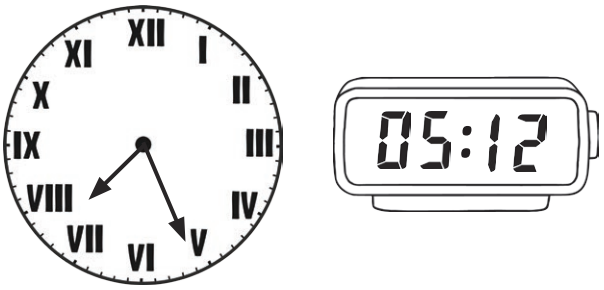

Morning

a) _____

b) _____

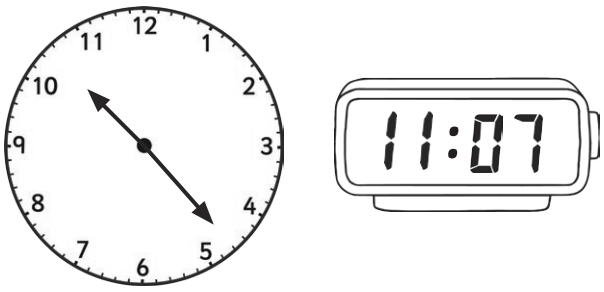

Morning

a) _____

b) _____

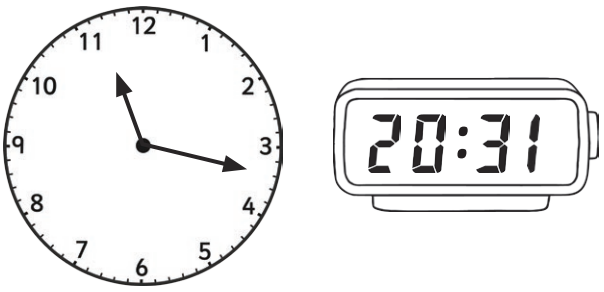

Evening

a) _____

b) _____

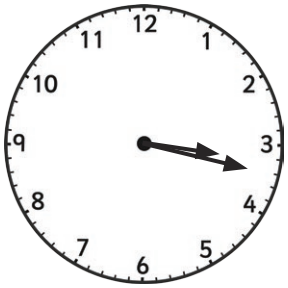

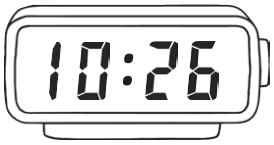


Afternoon

a) _____

b) _____

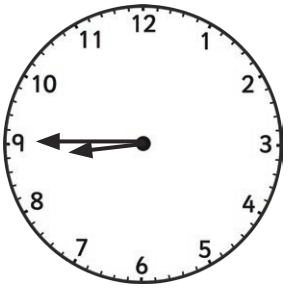

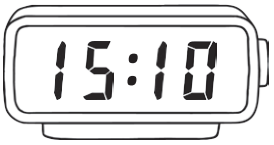


Morning

a) _____

b) _____

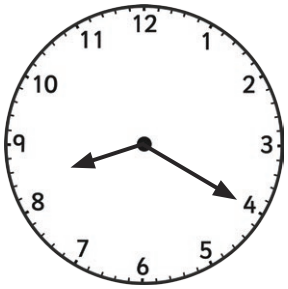

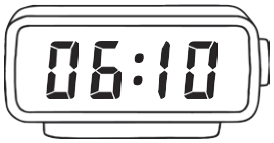


The next day

Evening

a) _____

b) _____

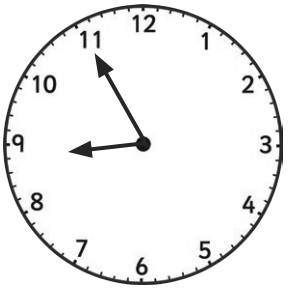

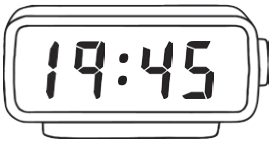


The previous day

Morning

a) _____

b) _____

# Read, Write and Compare the Time: Before and After Answers

Read the clock and work out the time before or after. Write your answer in 24-hour format.

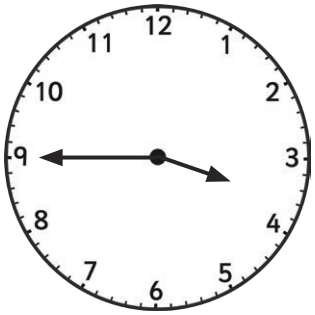

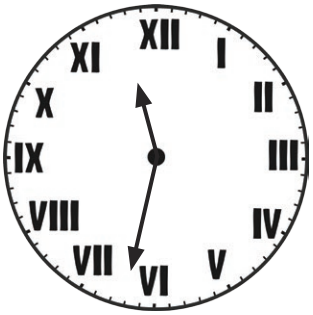

Twenty minutes after

**04:05 or 16:05**

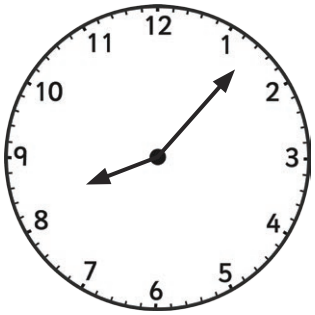

One hour and fifty minutes before

**09:42 or 21:42**

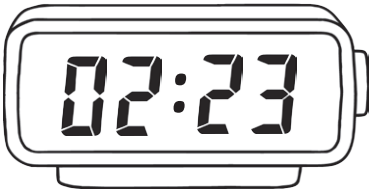

3 hours and 27 minutes after

**11:34 or 23:34**

Ninety minutes before

**00:53**

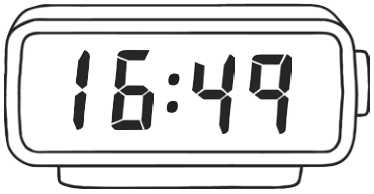


One hour and forty-two minutes after

**18:31**

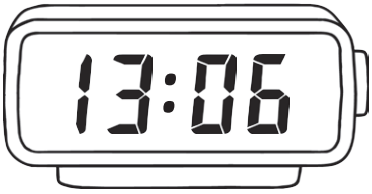


93 minutes before

**11:33**

# Read, Write and Compare the Time: Before and After Answers

Draw or write the time on the clock.

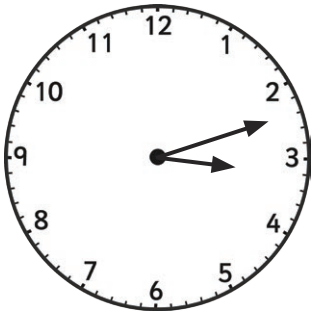

Twenty minutes after 14:52

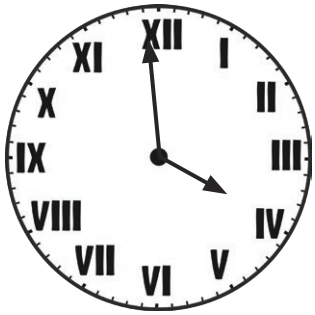

One hour and twenty minutes before 5:19 a.m.

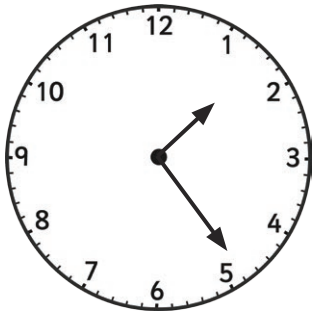

5 hours and 40 minutes after 19:44

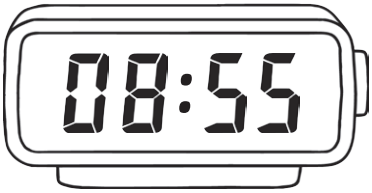


Eighty minutes before 10:15 a.m.

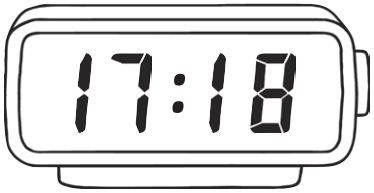


Two hours and forty-six minutes before 20:04

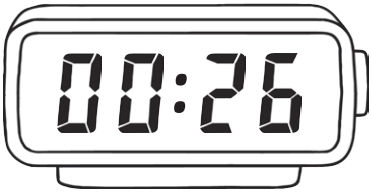


104 minutes after 22:42

# Read, Write and Compare the Time: What's the Difference? Answers

All clocks show the time on the same day unless indicated.

Write the difference between each pair of clocks in:

a) hours and minutes

b) minutes alone

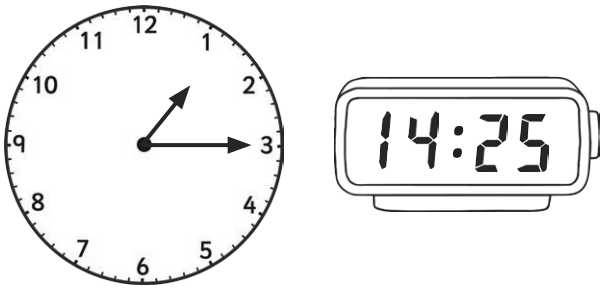

Afternoon

a) **1 hour 10 minutes**

b) **70 minutes**

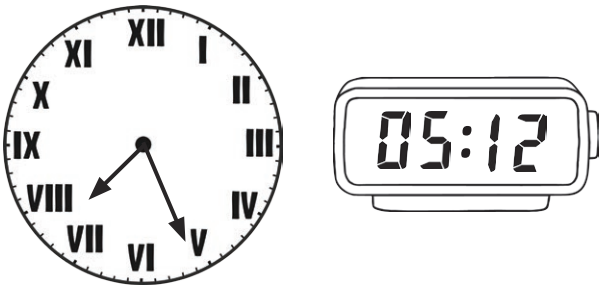

Morning

a) **2 hours 14 minutes**

b) **134 minutes**

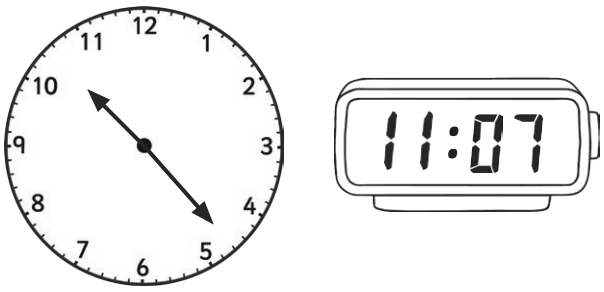

Morning

a) **44 minutes**

b) **44 minutes**

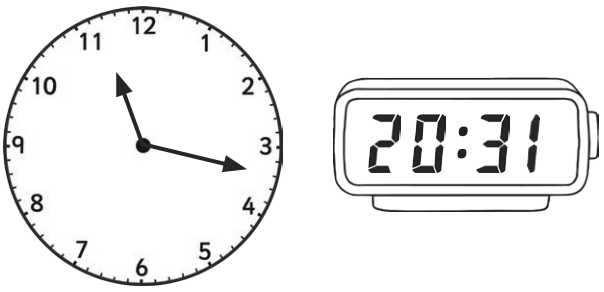

Evening

a) **2 hours 46 minutes**

b) **166 minutes**

# Read, Write and Compare the Time: What's the Difference? Answers

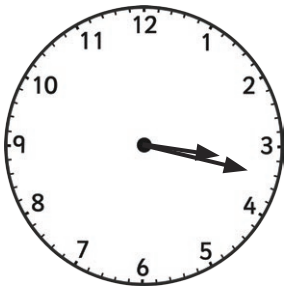


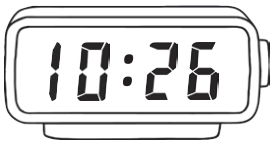


Afternoon

a) **4 hours 51 minutes**

b) **291 minutes**

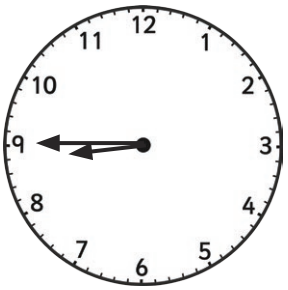


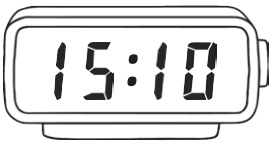


Morning

a) **6 hours 25 minutes**

b) **385 minutes**

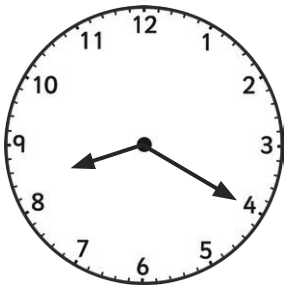


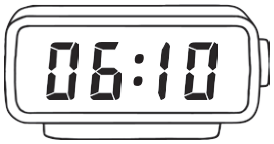


The next day

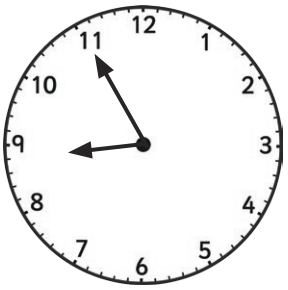

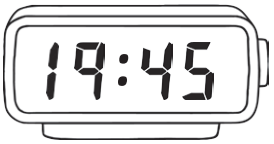

Evening

a) **9 hours 50 minutes**

b) **590 minutes**

The previous day

Morning

a) **13 hours 10 minutes**

b) **790 minutes**

# Tell the Time: Writing the Time

Write the time that is **1 hour before** the time on each clock.

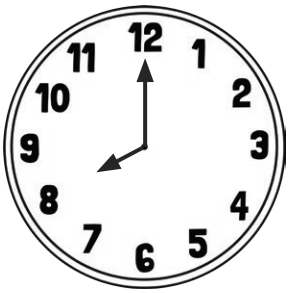

_____

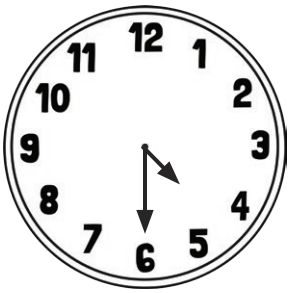

_____

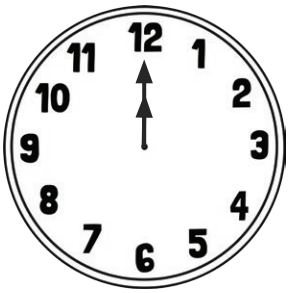

_____

Write the time that is **1 hour after** the time on each clock.

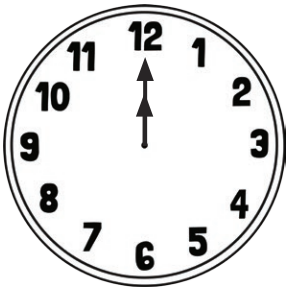

_____

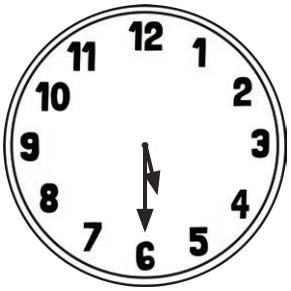

_____

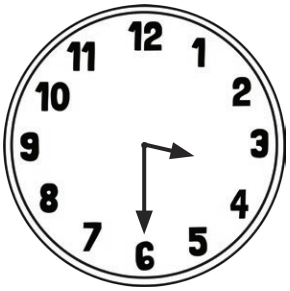

_____

Write the time that is **2 hours before** the time on each clock.

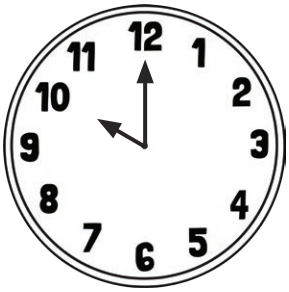

_____

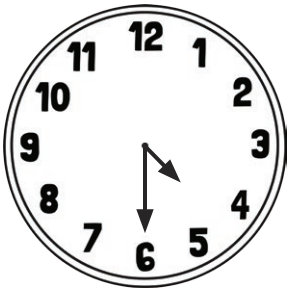

_____

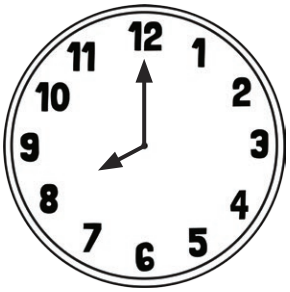

_____

Write the time that is **2 hours after** the time on each clock.

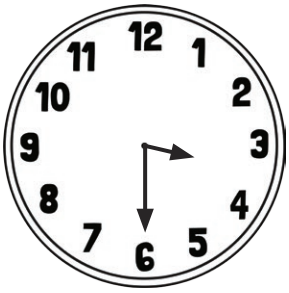

_____

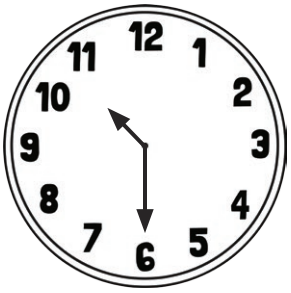

_____

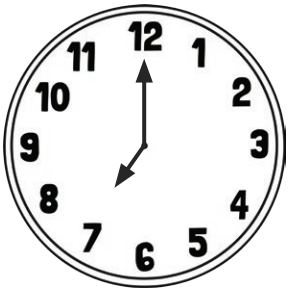

_____

# Tell the Time: Drawing the Time

Draw the time on each clock that is **1 hour before** the given time.

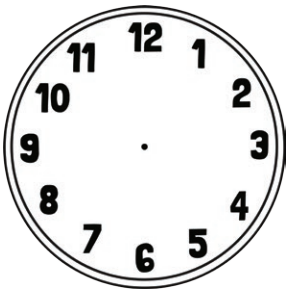

4 o'clock

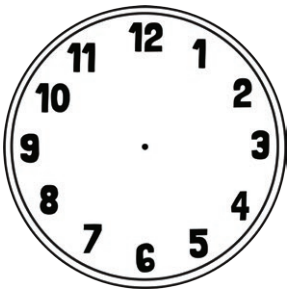

half past 1

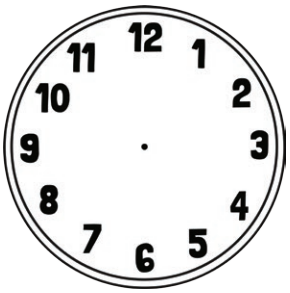

10 o'clock

Draw the time on each clock that is **1 hour after** the given time.

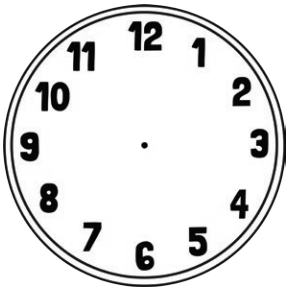

9 o'clock

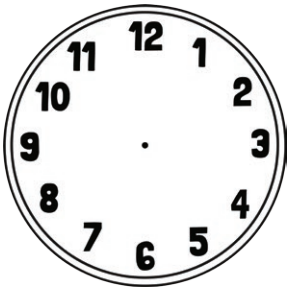

half past 2

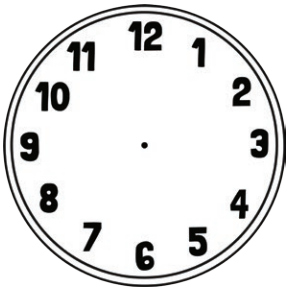

half past 11

Draw the time on each clock that is **2 hours before** the given time.

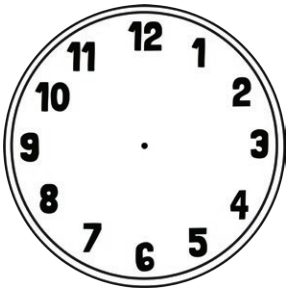

3 o'clock

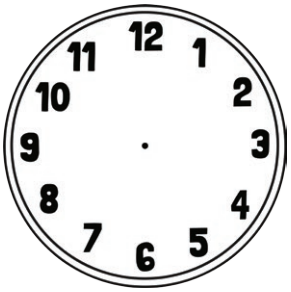

half past 12

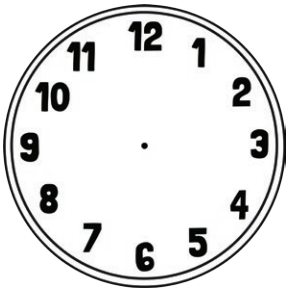

6 o'clock

Draw the time on each clock that is **2 hours after** the given time.

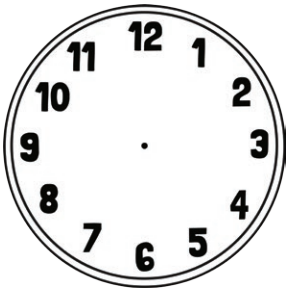

half past 7

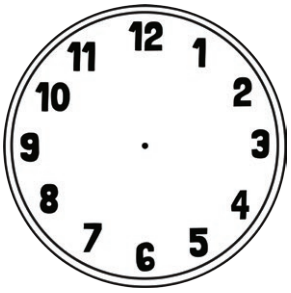

half past 5

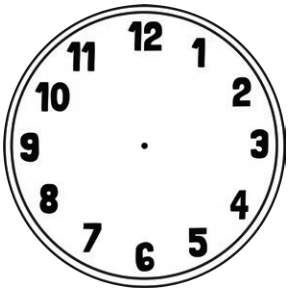

8 o'clock

# Writing the Time **Answers**

Write the time that is **1 hour before** the time on each clock.

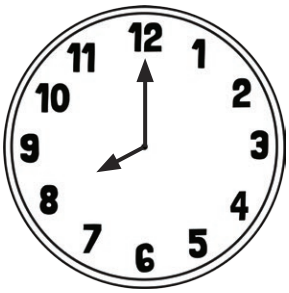

7 o'clock

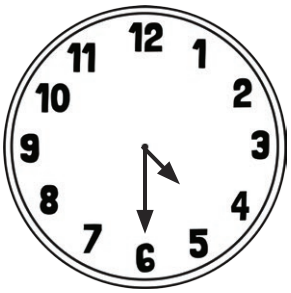

half past 3

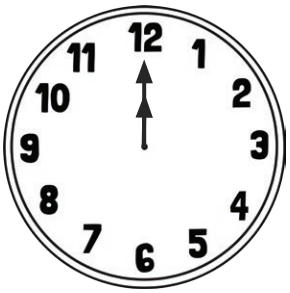

11 o'clock

Write the time that is **1 hour after** the time on each clock.

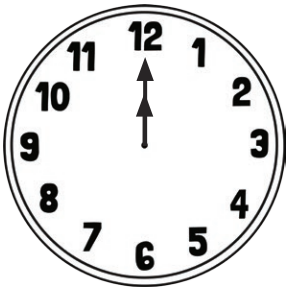

1 o'clock

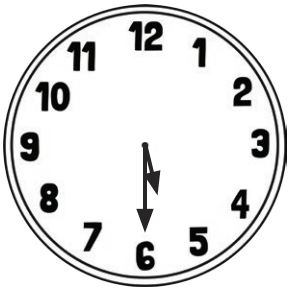

half past 6

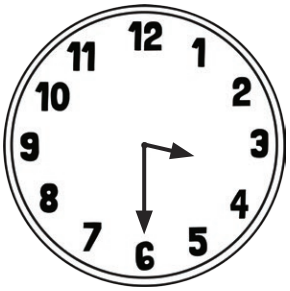

half past 4

Write the time that is **2 hours before** the time on each clock.

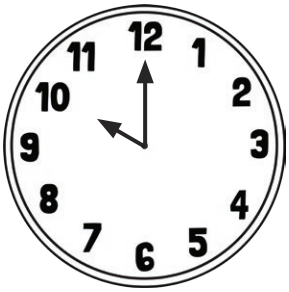

8 o'clock

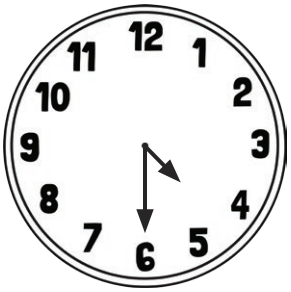

half past 2

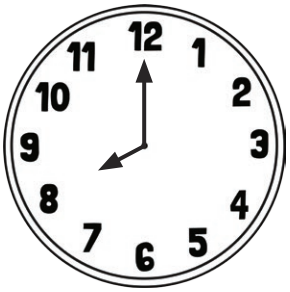

6 o'clock

Write the time that is **2 hours after** the time on each clock.

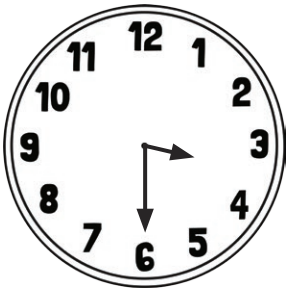

half past 5

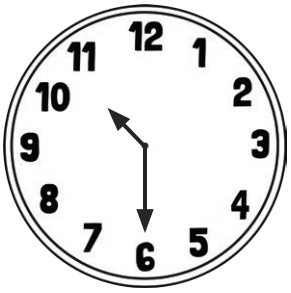

half past 12

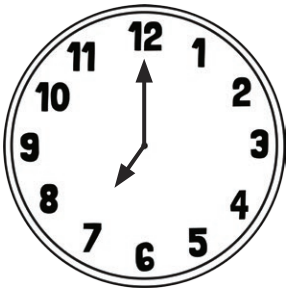

9 o'clock

# Drawing the Time **Answers**

Draw the time on each clock that is **1 hour before** the given time.

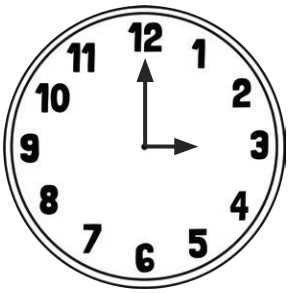

4 o'clock

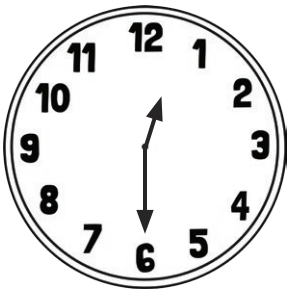

half past 1

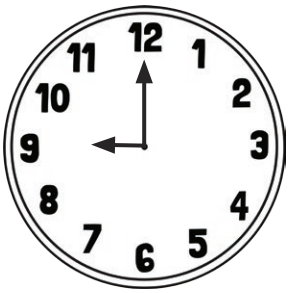

10 o'clock

Draw the time on each clock that is **1 hour after** the given time.

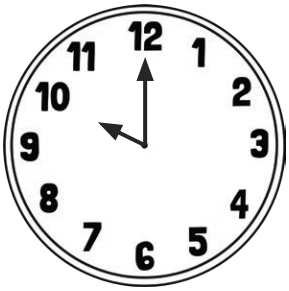

9 o'clock

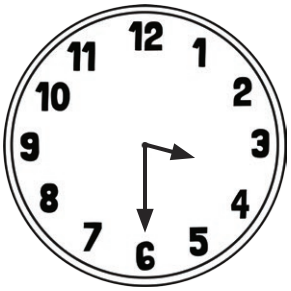

half past 2

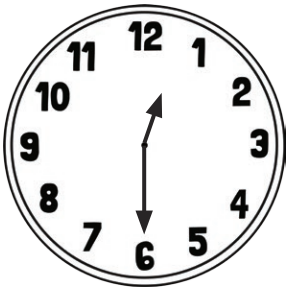

half past 11

Draw the time on each clock that is **2 hours before** the given time.

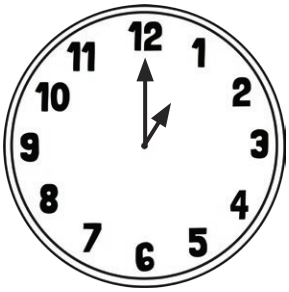

3 o'clock

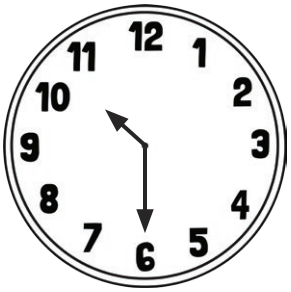

half past 12

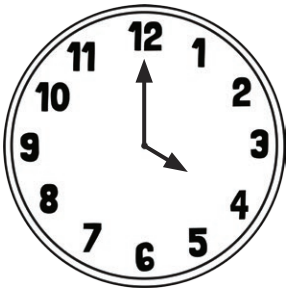

6 o'clock

Draw the time on each clock that is **2 hours after** the given time.

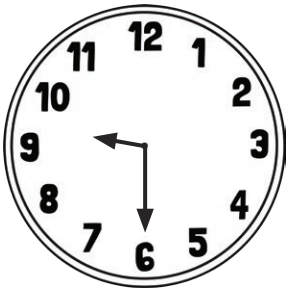

half past 7

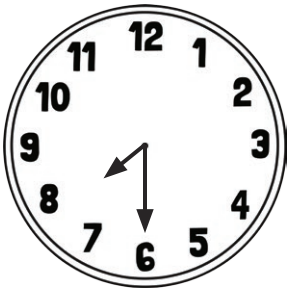

half past 5

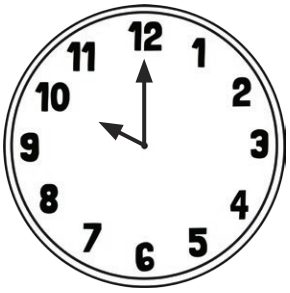

8 o'clock

# Working with Time

## Lower Ability

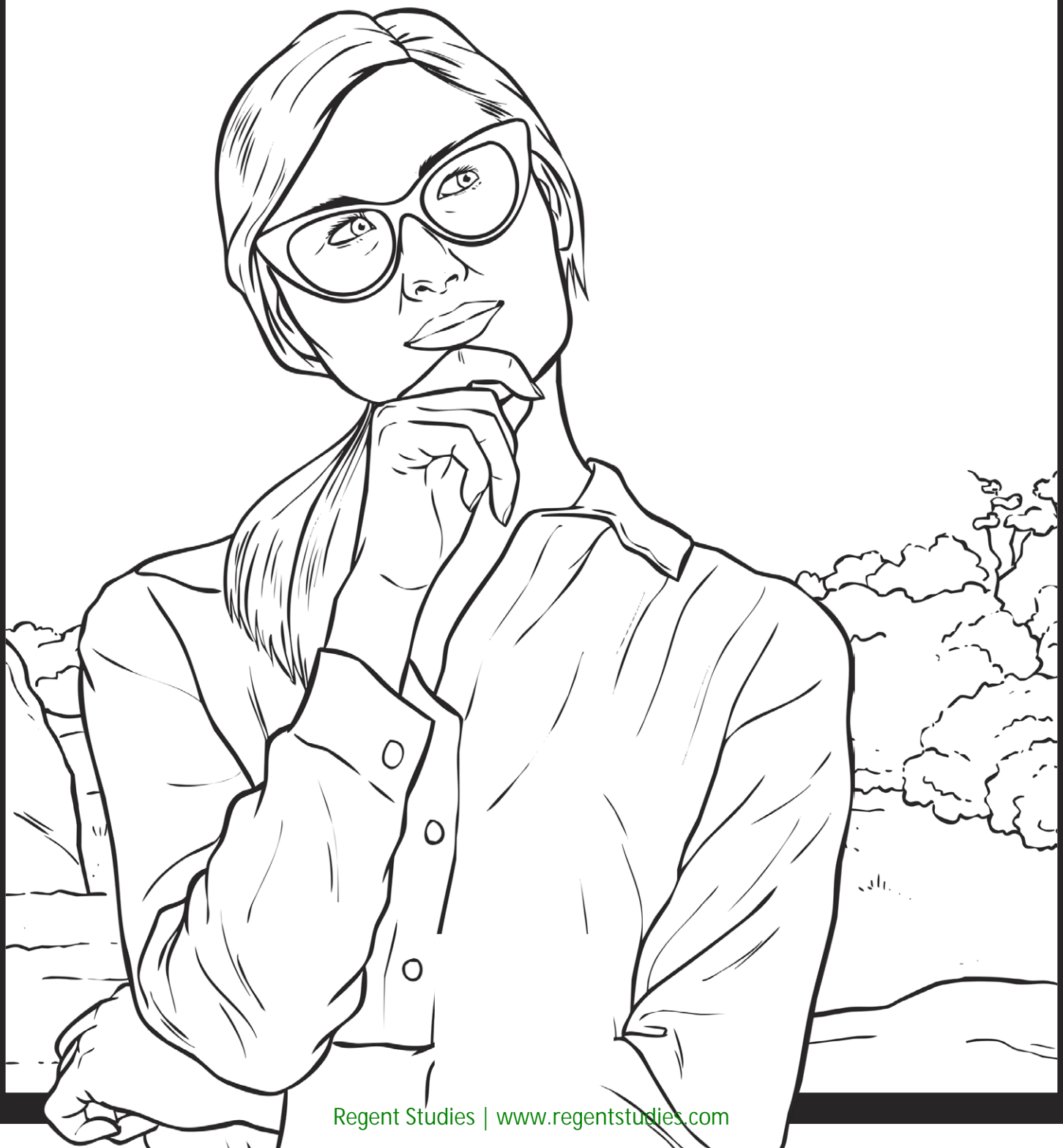

# Read, Write and Compare the Time: Analogue and Digital

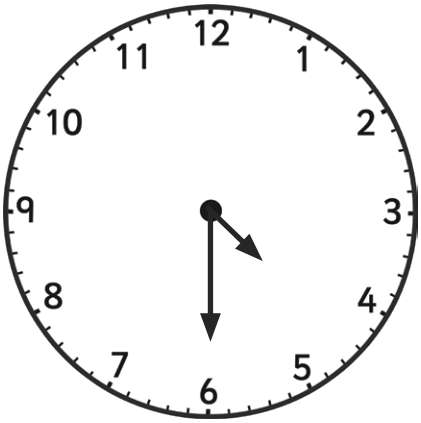

Write the time shown on these analogue clocks.

_____

_____

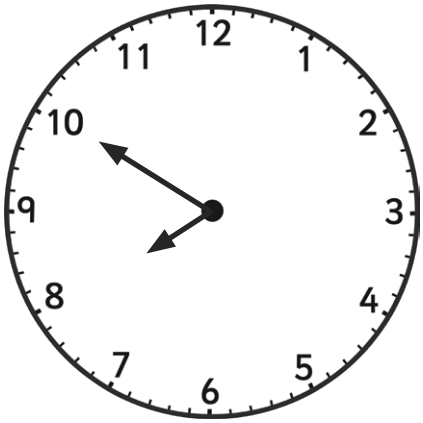

_____

_____

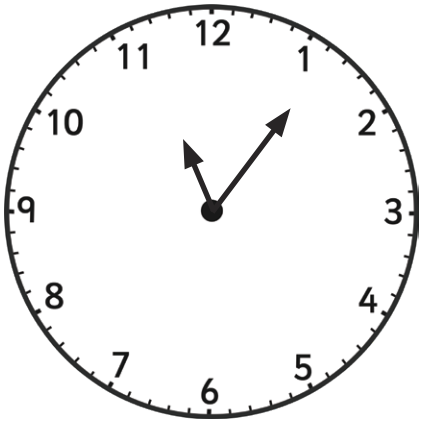

_____

_____

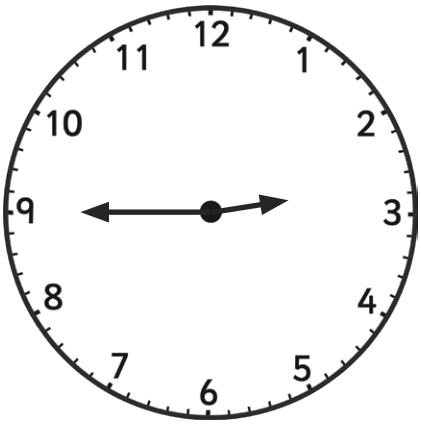

_____

_____

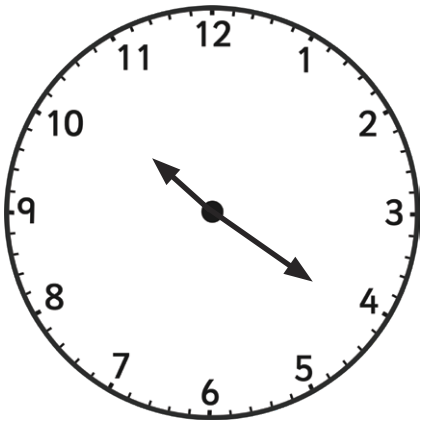

_____

_____

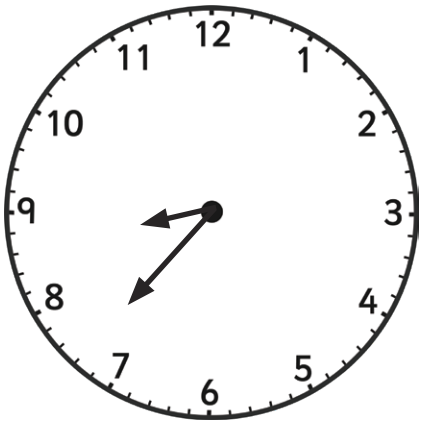

_____

_____

Match the analogue to the digital by drawing a line between clocks with the same time.

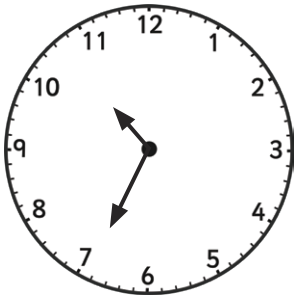

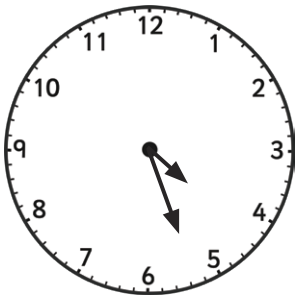

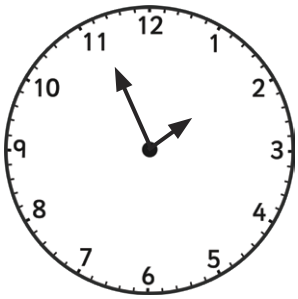

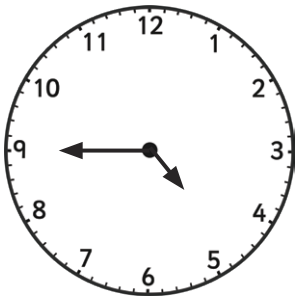

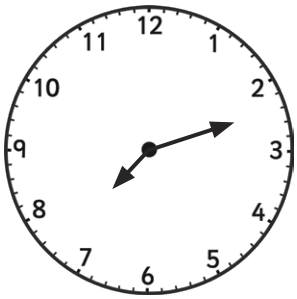

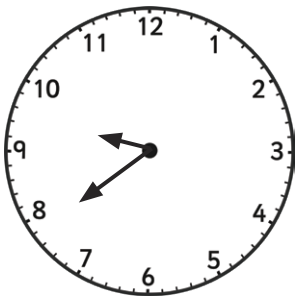

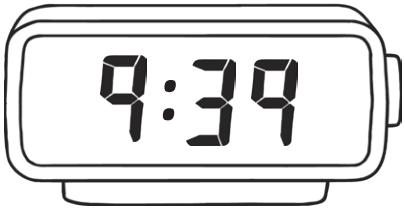


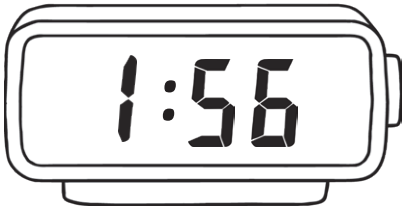


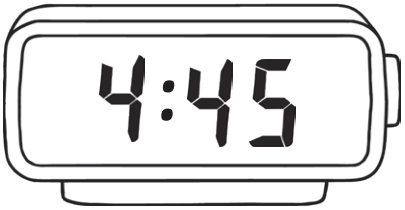


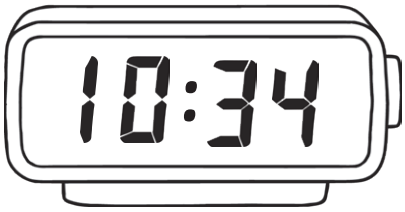


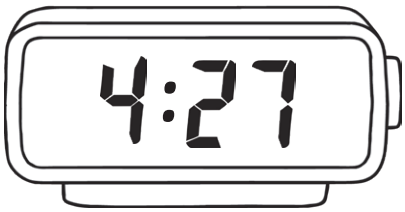


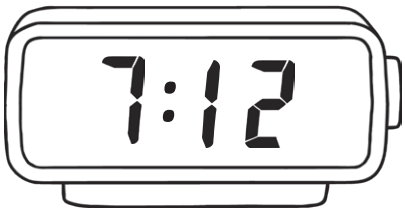

# Read, Write and Compare the Time: Analogue and Digital Answers

Write the time shown on these analogue clocks.

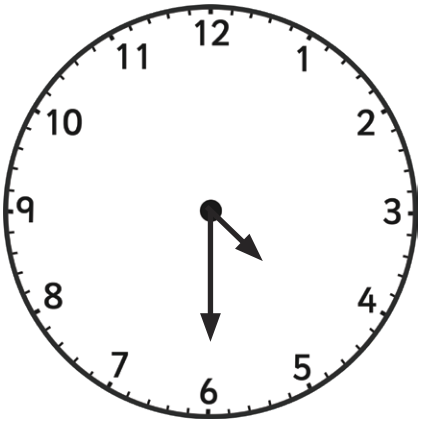

**4:30**

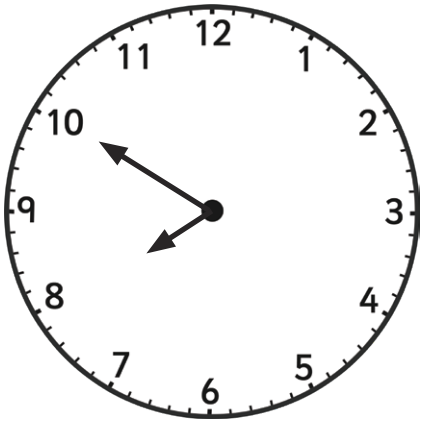

**7:50**

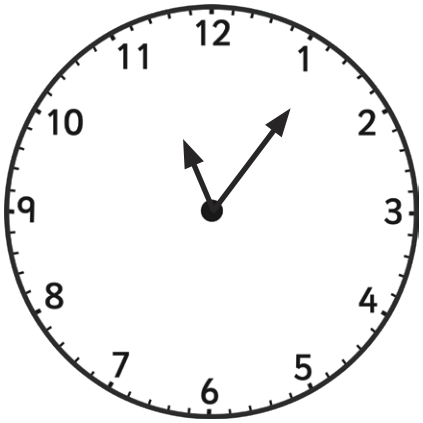

**11:06**

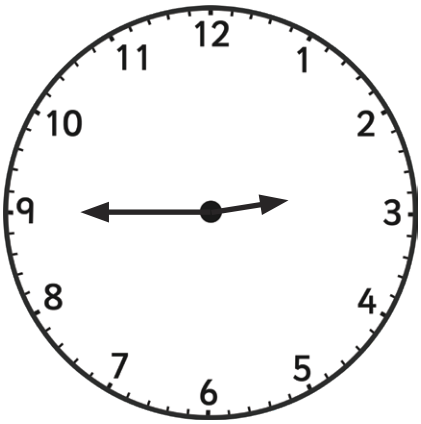

**2:45**

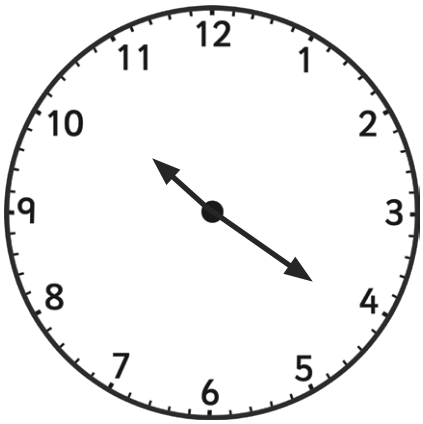

**10:21**

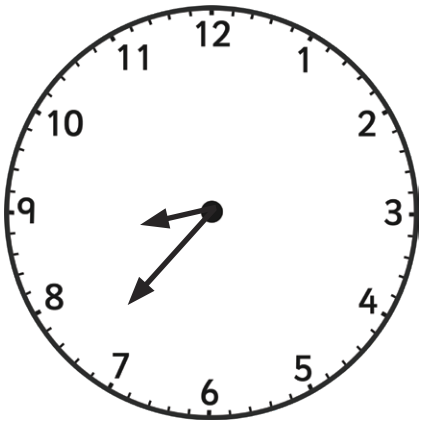

**8:37**

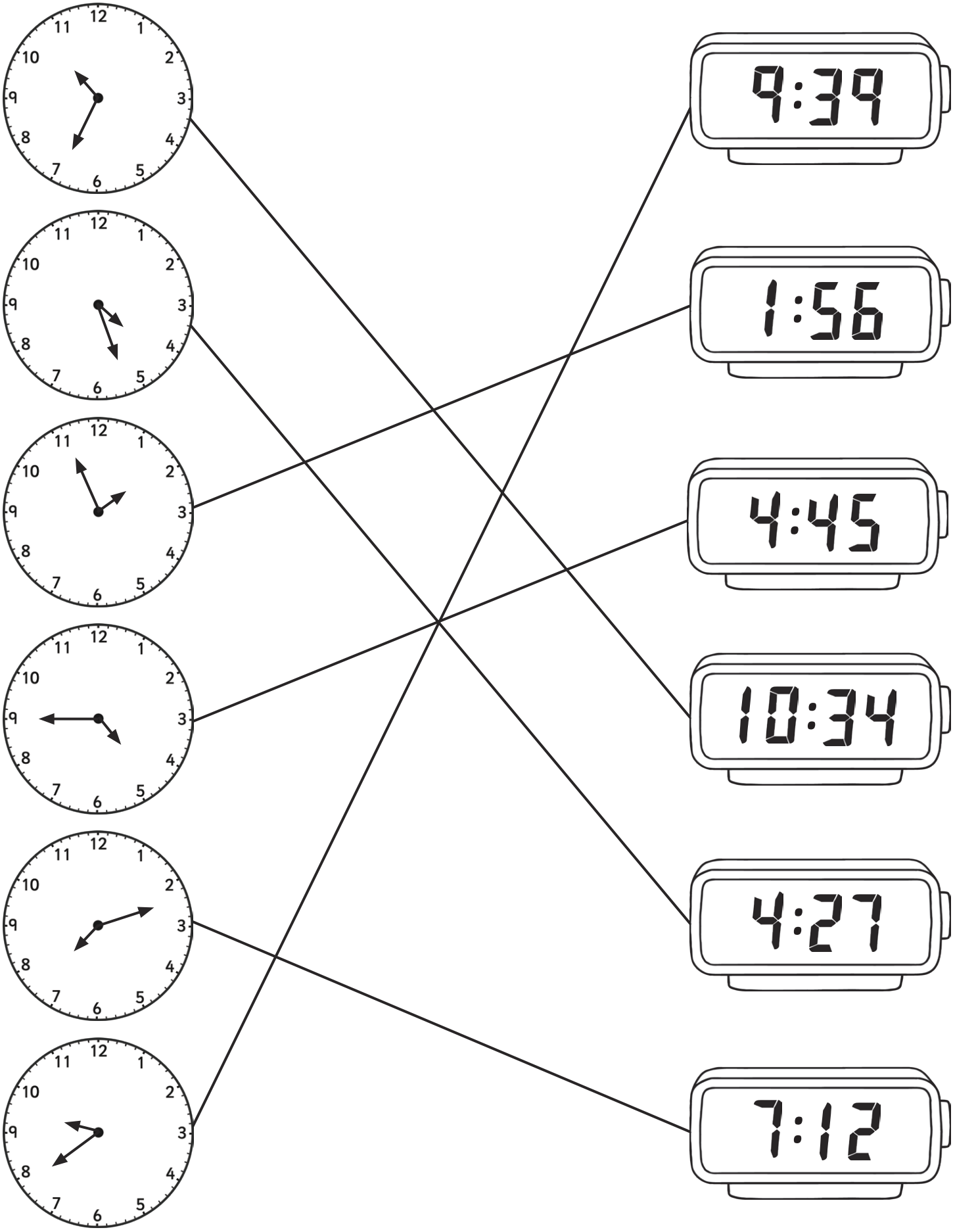

Match the analogue to the digital by drawing a line between clocks with the same time.

# Tell the Time: Writing the Time

Write the time shown on each clock.

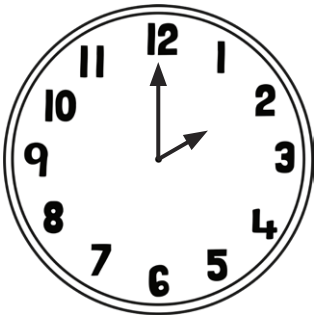

_____ o'clock

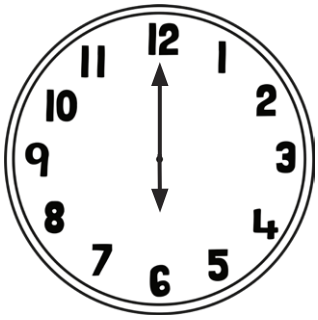

_____ o'clock

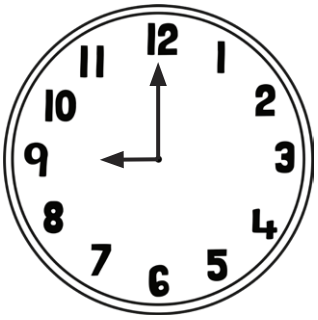

_____ o'clock

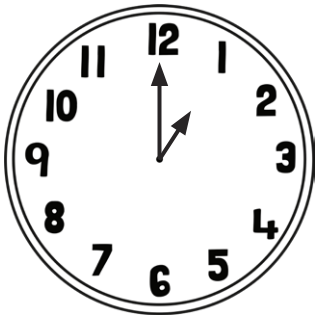

_____ o'clock

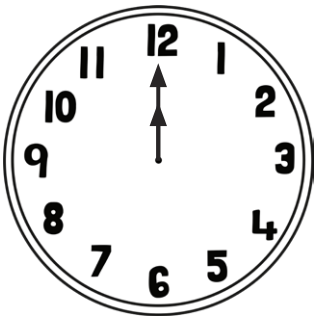

_____ o'clock

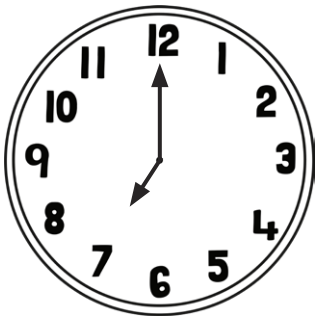

_____ o'clock

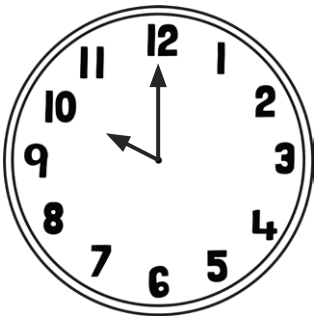

_____ o'clock

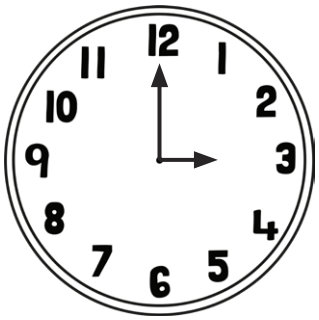

_____ o'clock

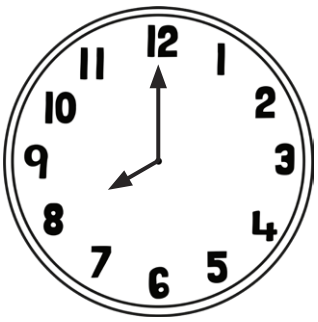

_____ o'clock

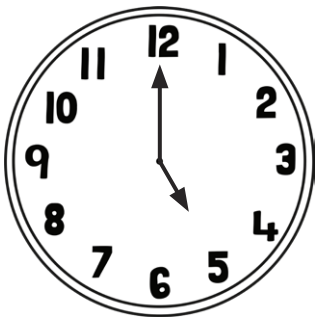

_____ o'clock

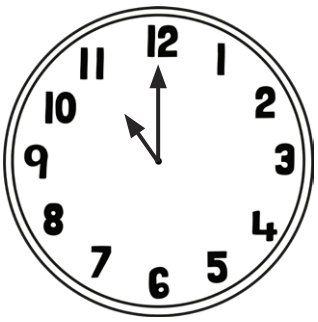

_____ o'clock

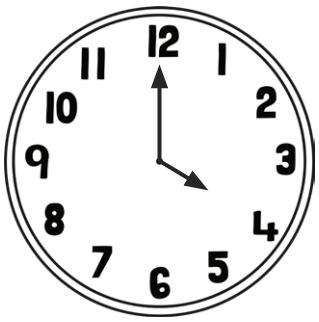

_____ o'clock

# Tell the Time: Drawing the Time

Draw the time on each clock.

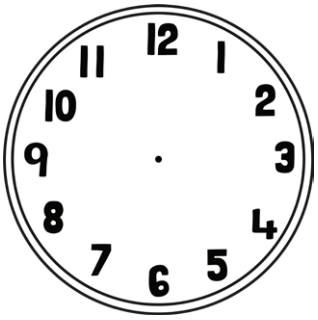

5 o'clock

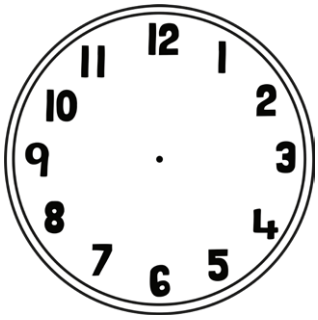

11 o'clock

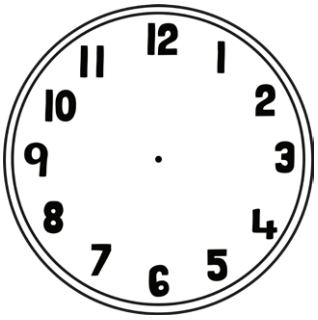

4 o'clock

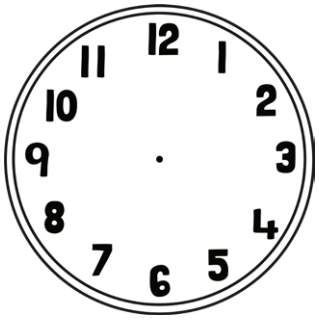

9 o'clock

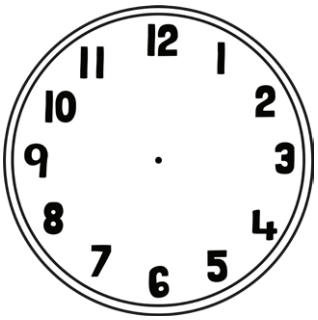

1 o'clock

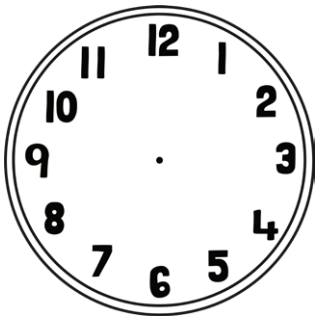

10 o'clock

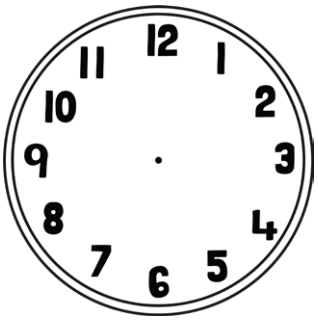

2 o'clock

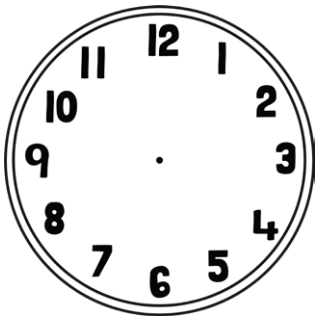

6 o'clock

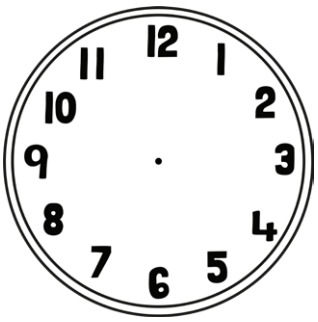

3 o'clock

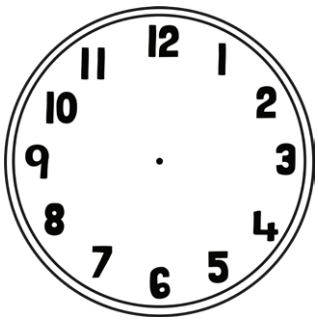

8 o'clock

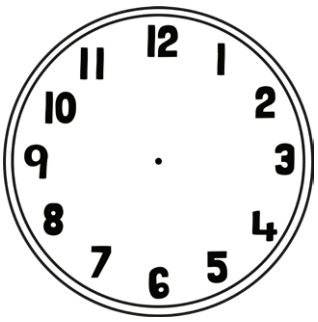

12 o'clock

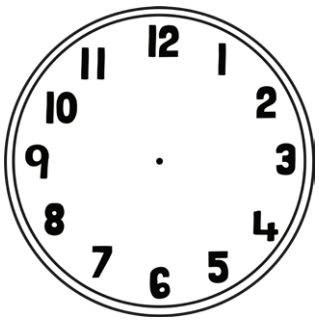

7 o'clock

# Tell the Time: Writing the Time
## **Answers**

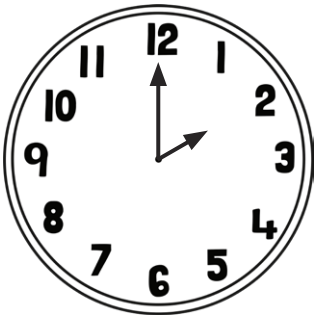

2 o'clock

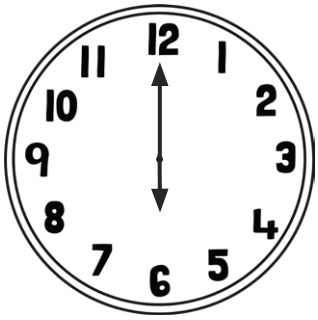

6 o'clock

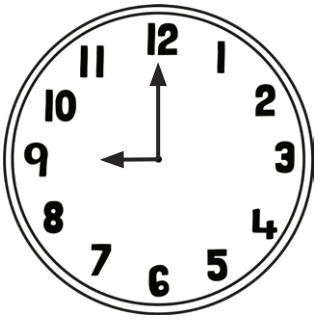

9 o'clock

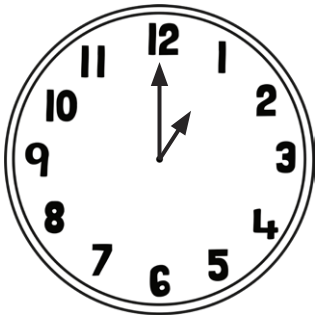

1 o'clock

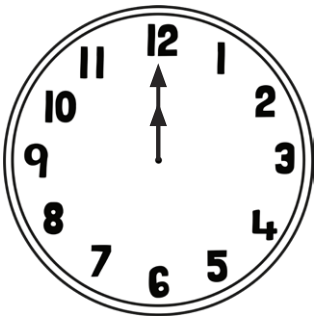

12 o'clock

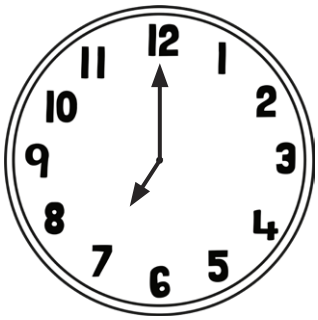

7 o'clock

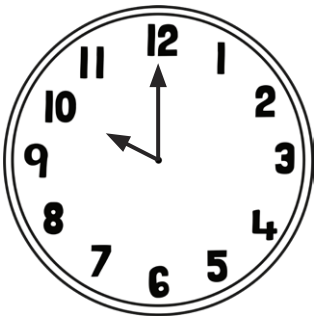

10 o'clock

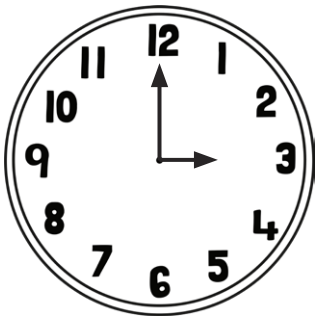

3 o'clock

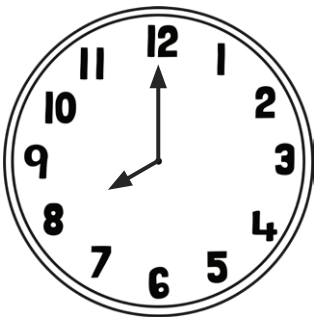

8 o'clock

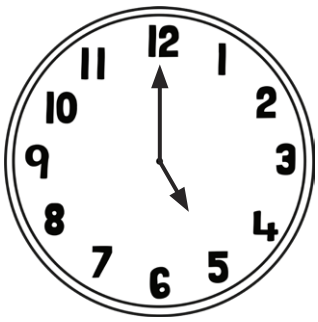

5 o'clock

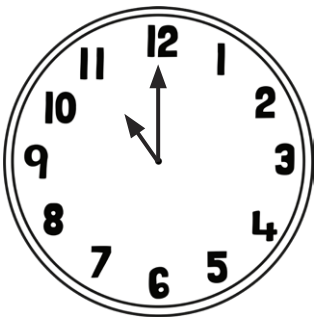

11 o'clock

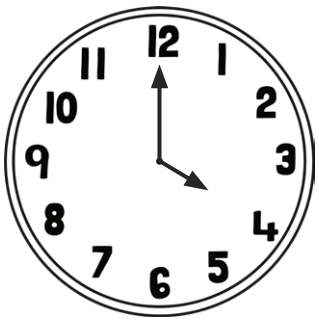

4 o'clock

# Tell the Time: Drawing the Time
## **Answers**

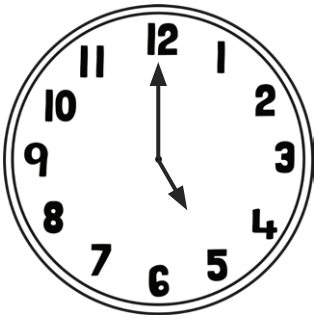

5 o'clock

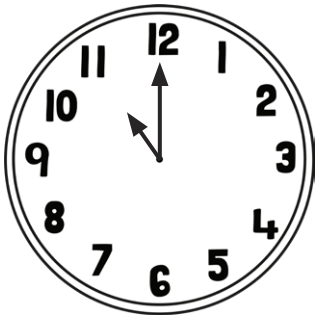

11 o'clock

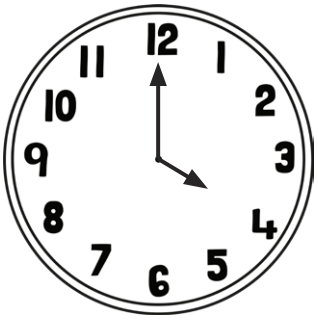

4 o'clock

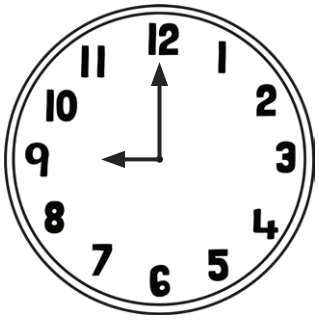

9 o'clock

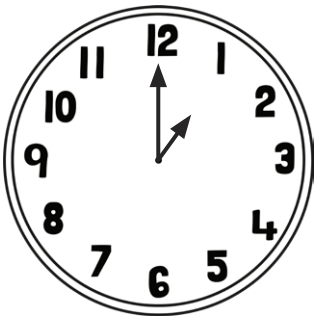

1 o'clock

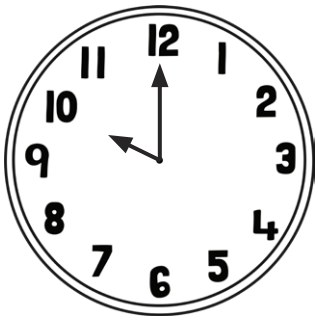

10 o'clock

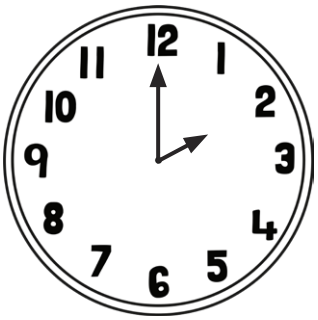

2 o'clock

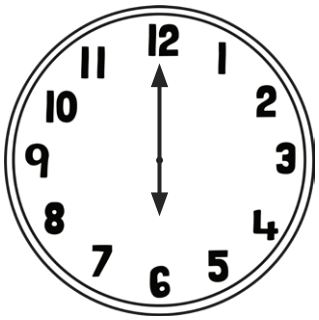

6 o'clock

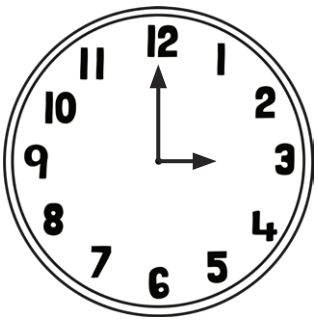

3 o'clock

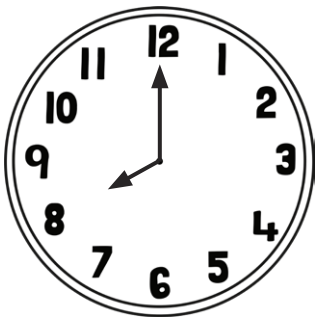

8 o'clock

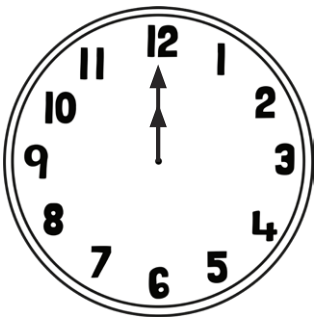

12 o'clock

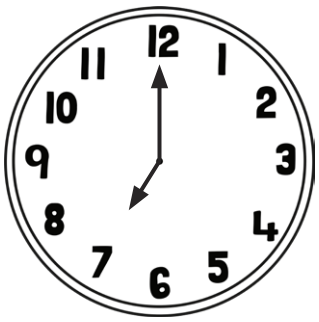

7 o'clock

# Tell the Time: Writing the Time

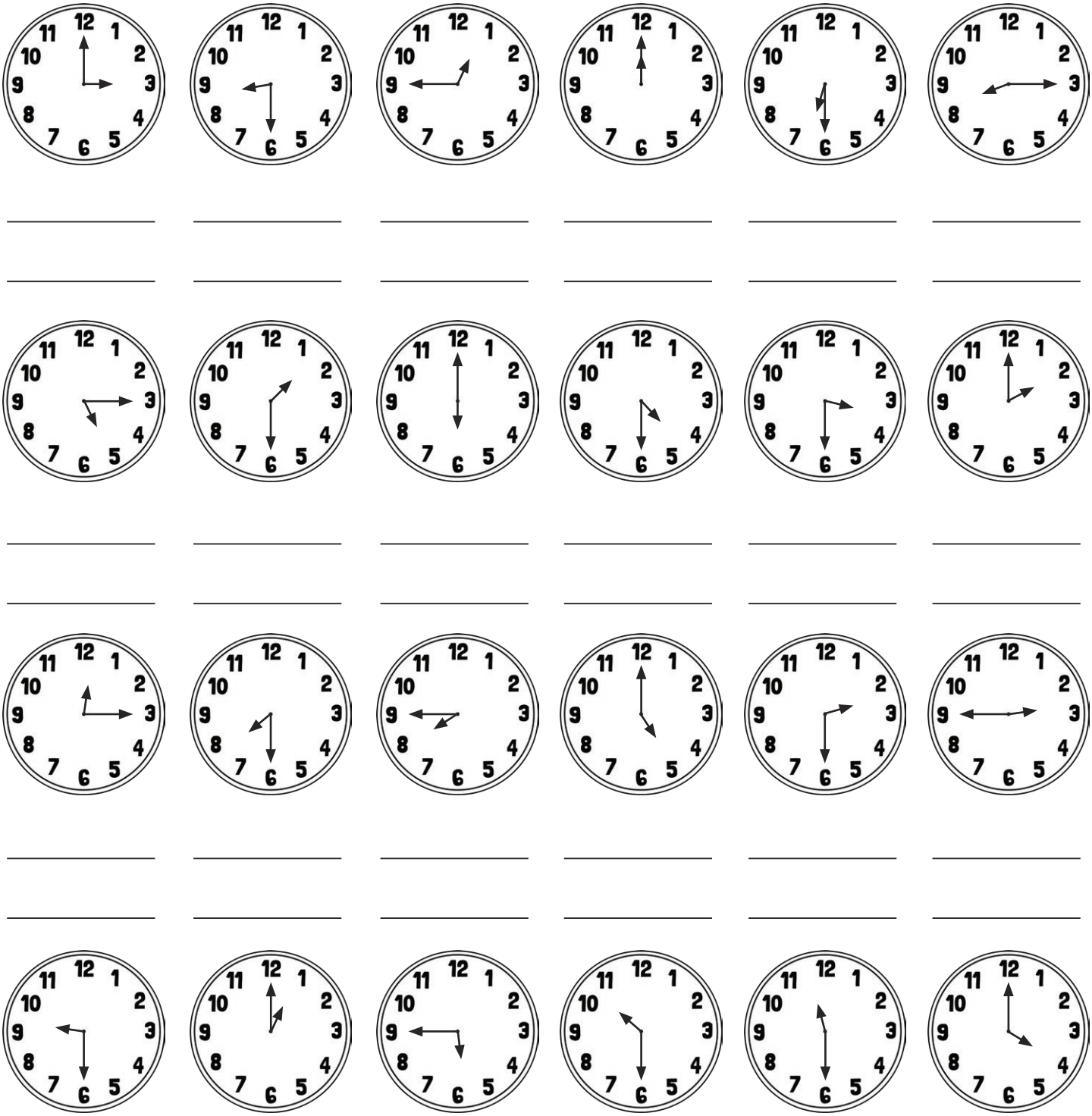

Write the time shown on each clock.

# Tell the Time: Drawing the Time

Draw the time on each clock.

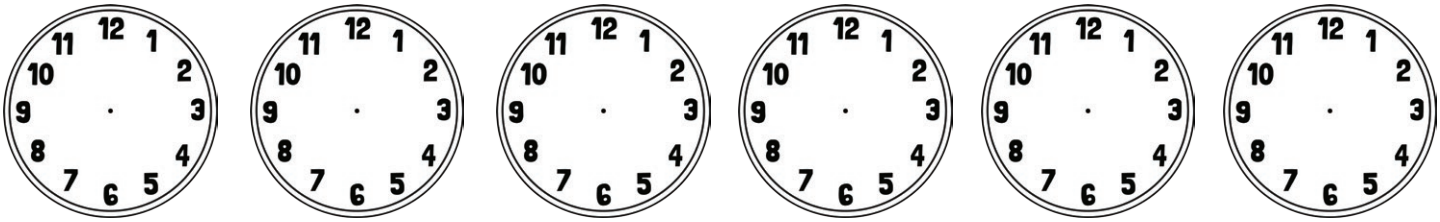

9 o'clock | half past 3 | 6 o'clock | half past 4 | quarter past 2 | half past 1

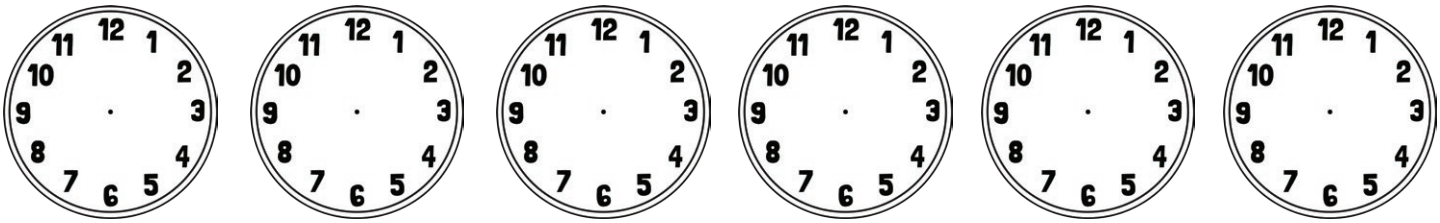

quarter to 11 | 11 o'clock | half past 2 | 5 o'clock | quarter past 1 | half past 5

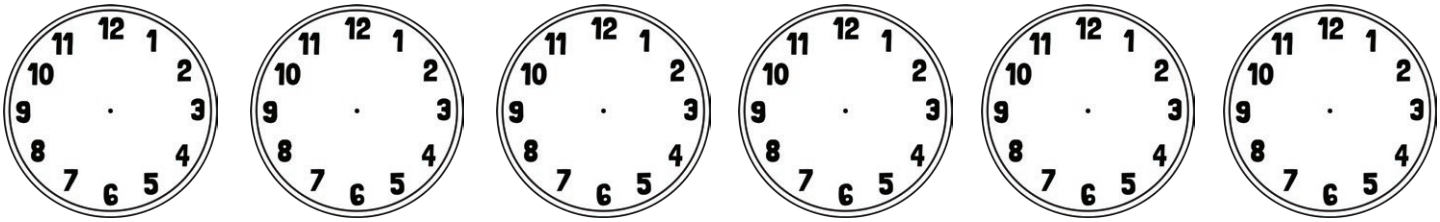

quarter to 8 | 3 o'clock | half past 6 | quarter to 1 | half past 7 | quarter past 8

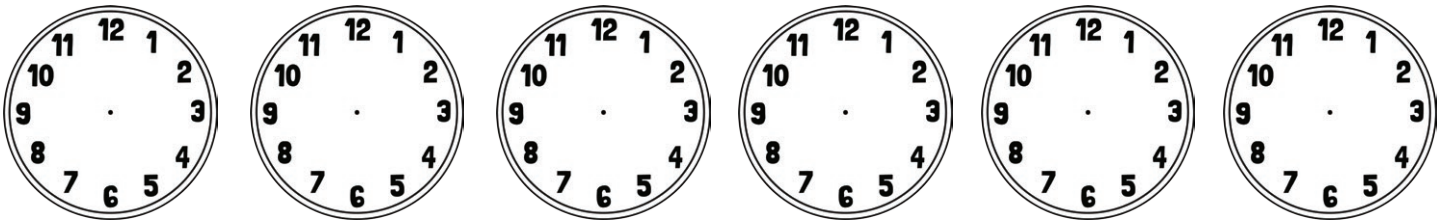

10 o'clock | half past 12 | quarter past 11 | quarter to 4 | half past 6 | 2 o'clock

# Tell the Time: Writing the Time
# **Answers**

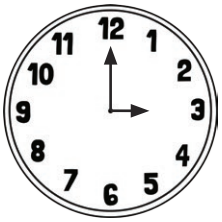
3 o'clock

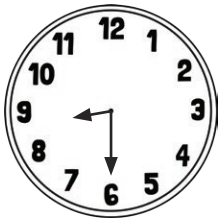
half past 8

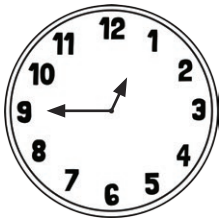
quarter to 1

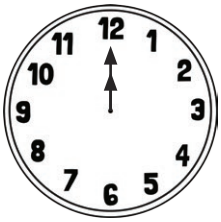
12 o'clock

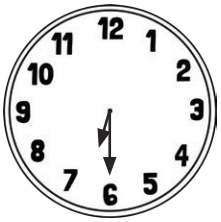
half past 6

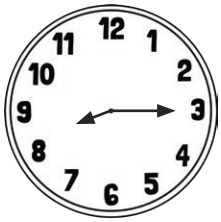
quarter past 8

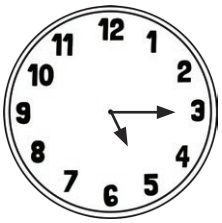
quarter past 5

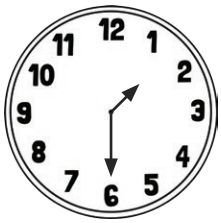
half past 1

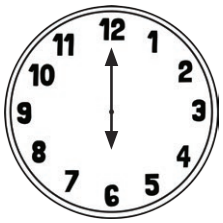
6 o'clock

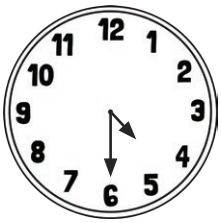
half past 4

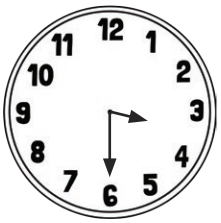
half past 3

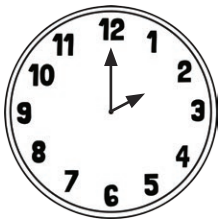
2 o'clock

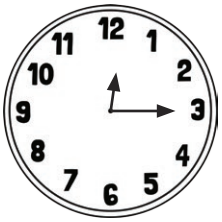
quarter past 12

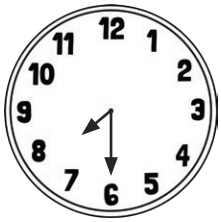
half past 7

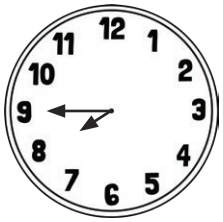
quarter to 8

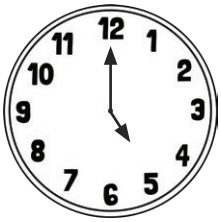
5 o'clock

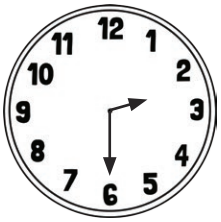
half past 2

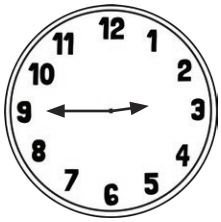
quarter to 3

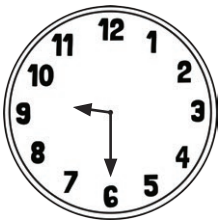
half past 9

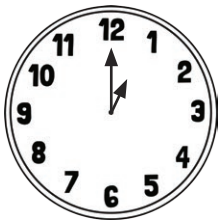
1 o'clock

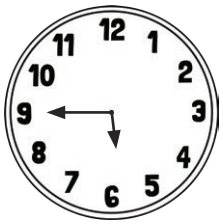
quarter to 6

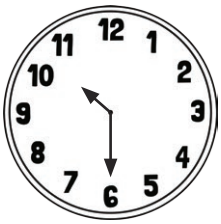
half past 10

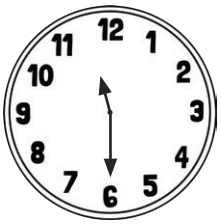
half past 11

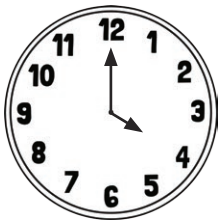
4 o'clock

# Tell the Time: Drawing the Time
# **Answers**

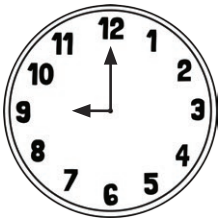
9 o'clock

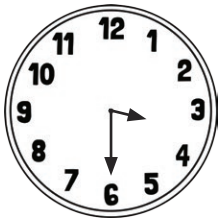
half past 3

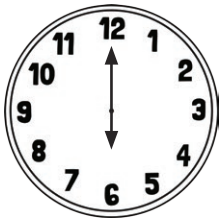
6 o'clock

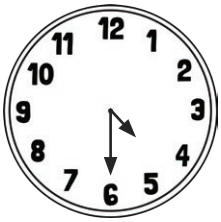
half past 4

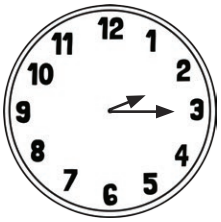
quarter past 2

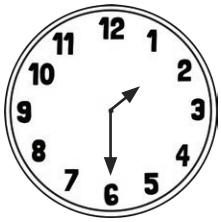
half past 1

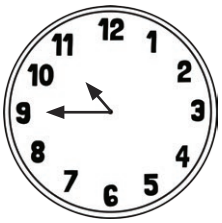
quarter to 11

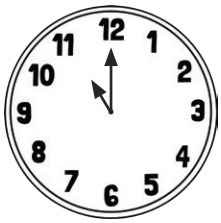
11 o'clock

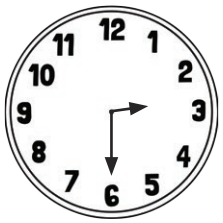
half past 2

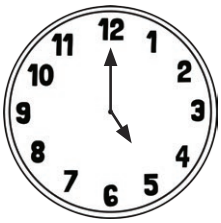
5 o'clock

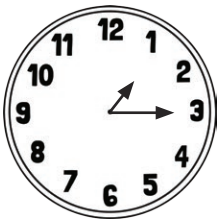
quarter past 1

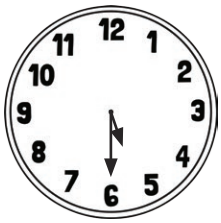
half past 5

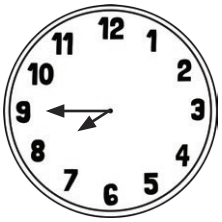
quarter to 8

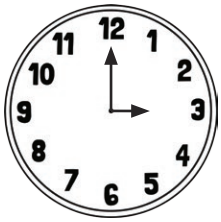
3 o'clock

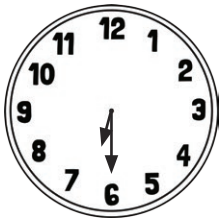
half past 6

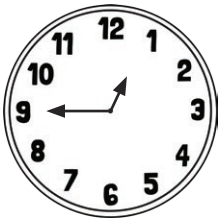
quarter to 1

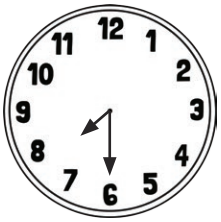
half past 7

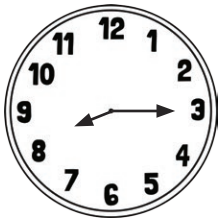
quarter past 8

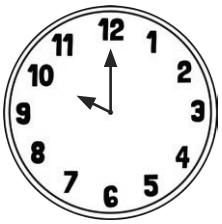
10 o'clock

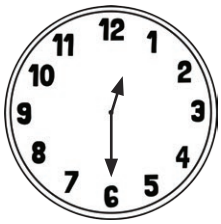
half past 12

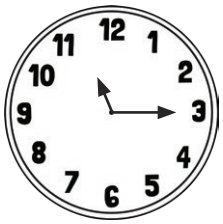
quarter past 11

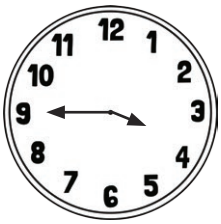
quarter to 4

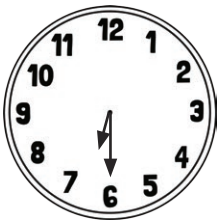
half past 6

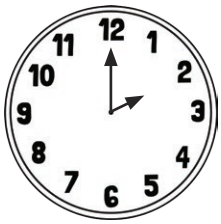
2 o'clock

# Tell the Time: Writing the Time

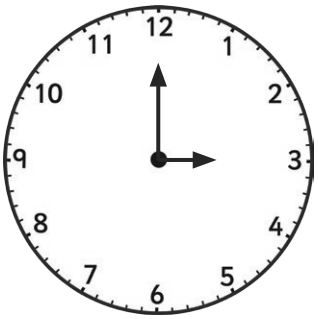

Write the time shown on each clock.

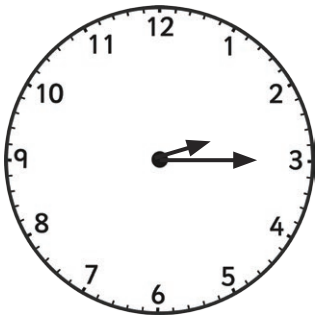

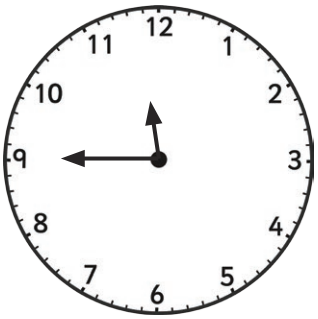

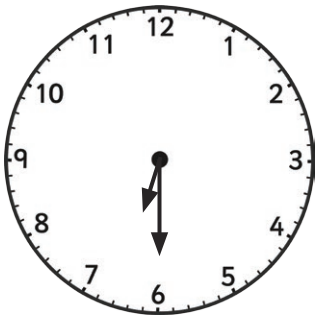

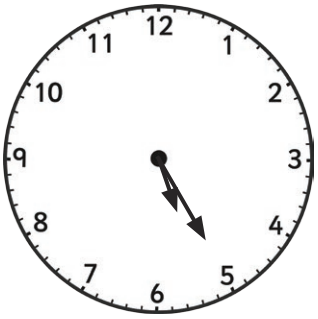

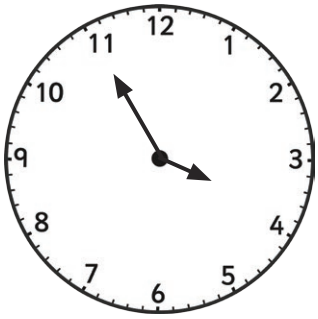

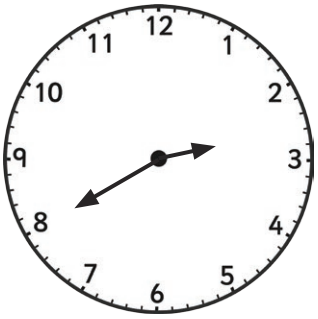

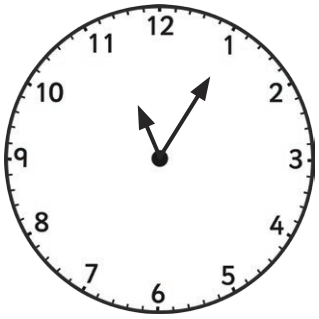

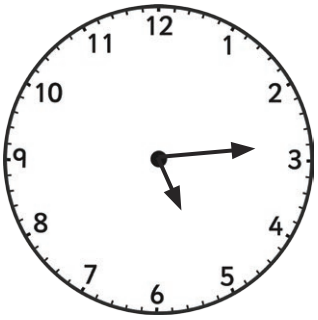

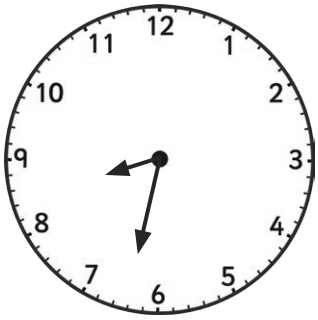

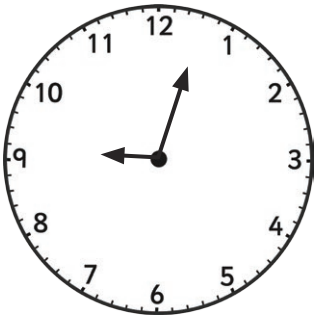

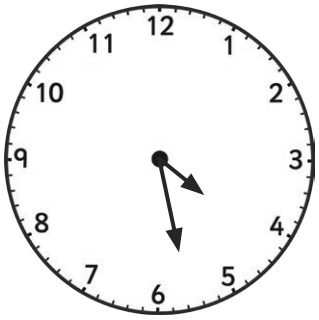

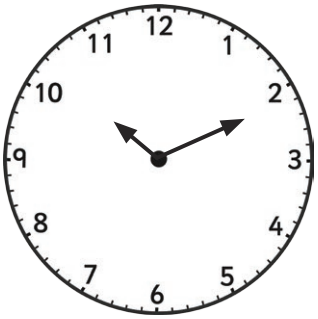

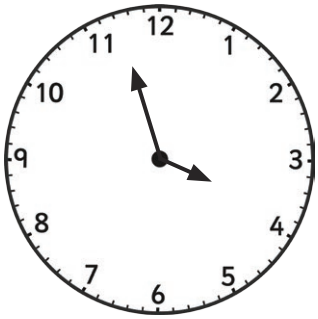

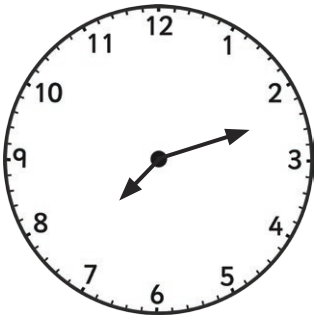

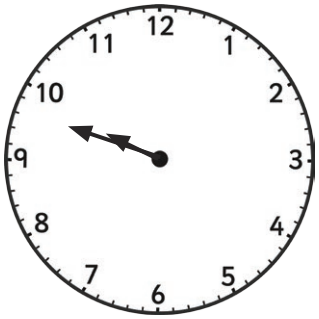

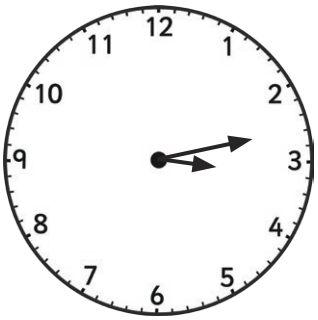

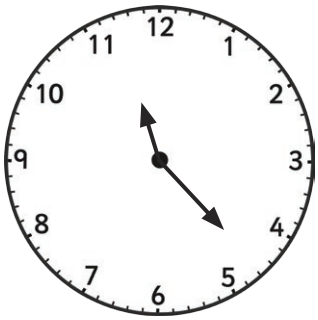

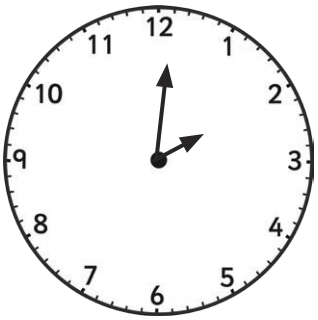

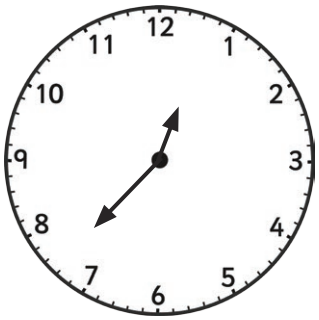

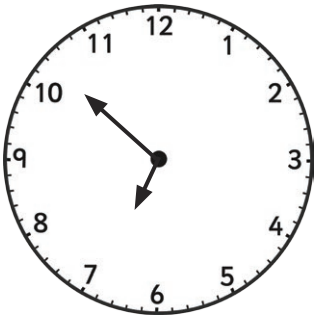

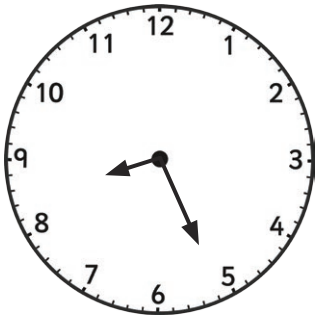

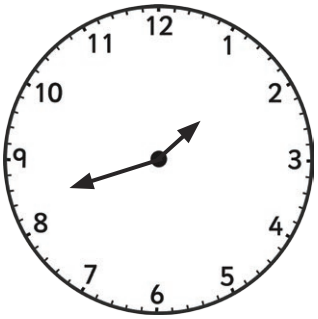

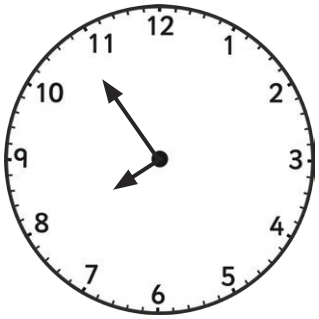

# Tell the Time: Drawing the Time

Draw the time on each clock.

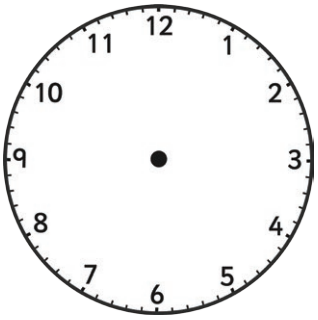

2 o'clock

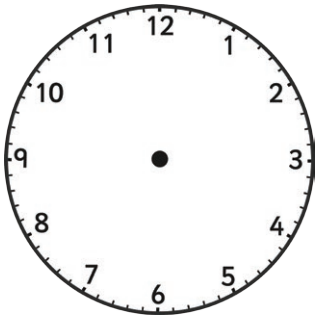

half past 11

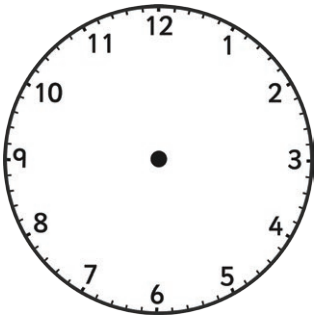

quarter to 3

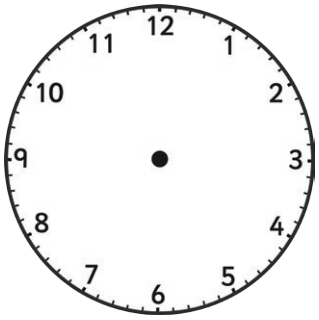

quarter past 8

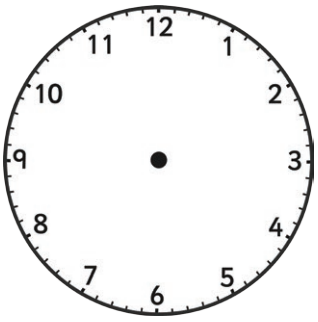

10:20

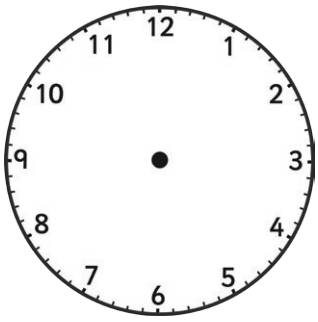

3:40

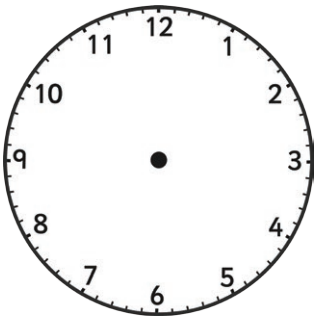

1:55

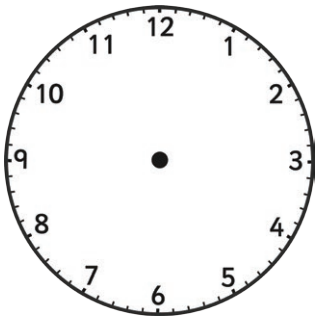

6:05

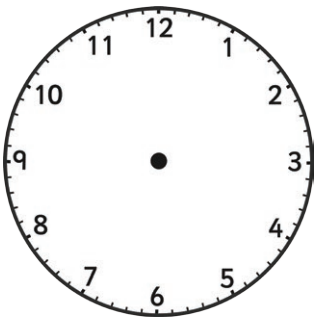

4:12

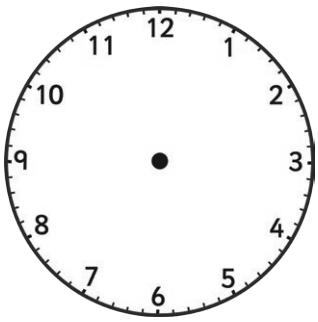

7:41

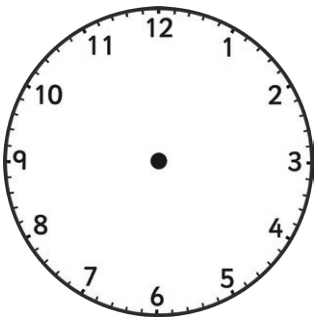

8:27

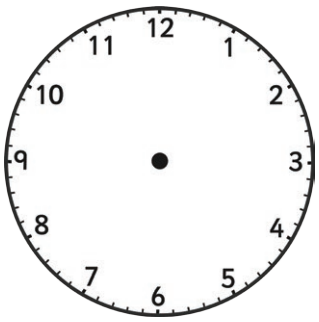

9:11

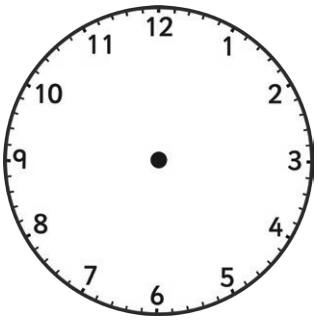

6:56

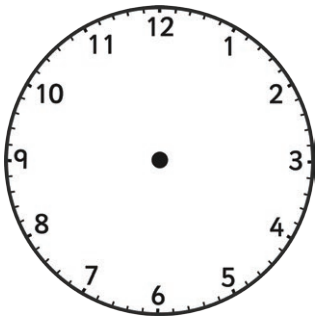

9:03

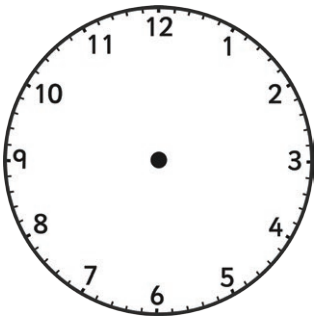

11:59

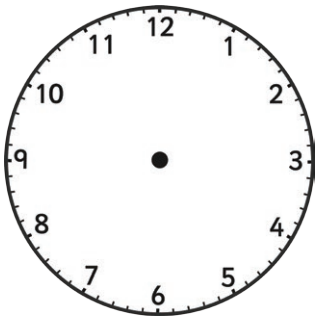

12:21

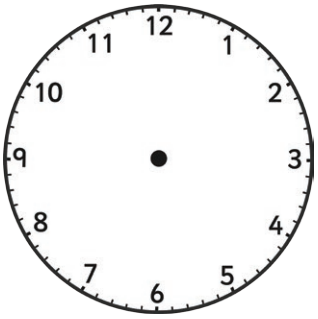

7:37

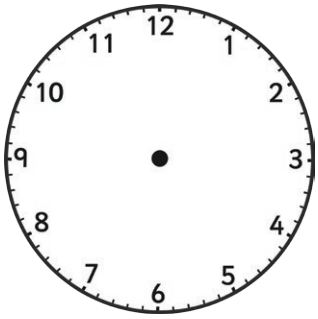

10:52

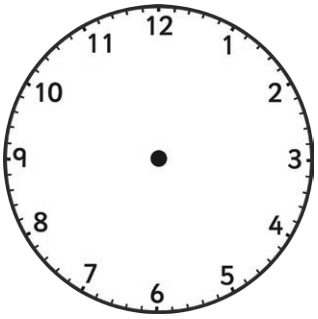

1:19

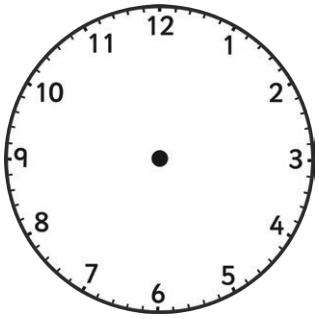

12:32

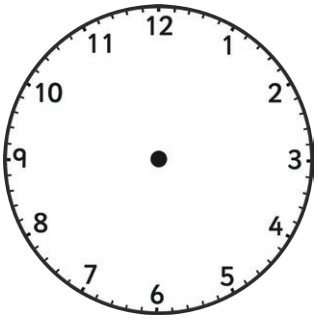

4:16

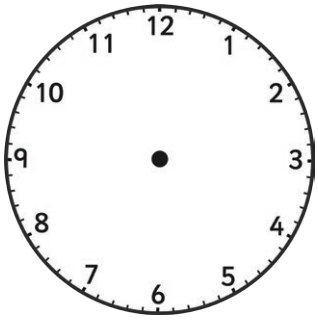

3:02

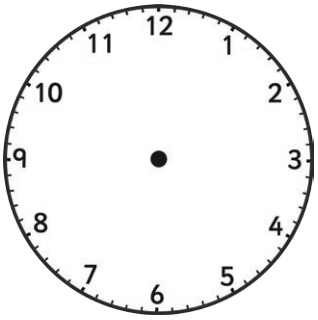

5:49

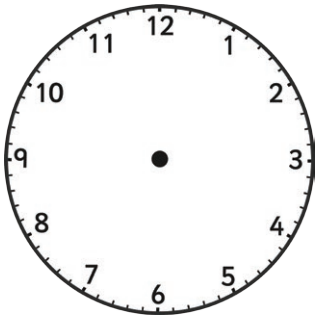

2:24

# Tell the Time: Writing the Time
# **Answers**

Answers can be written in any correct format.

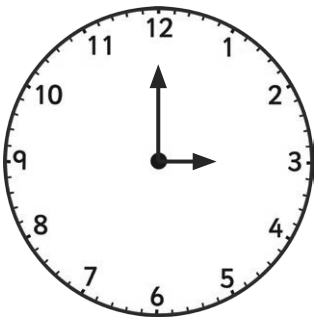

3 o'clock

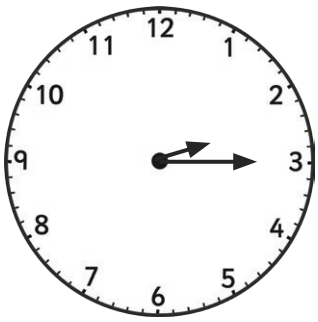

quarter past 2

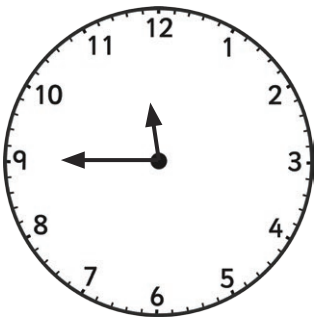

quarter to 12

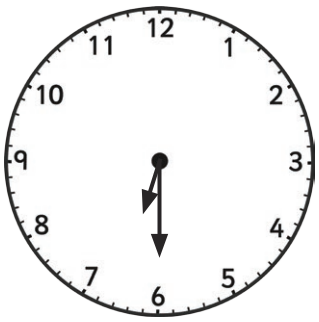

half past 6

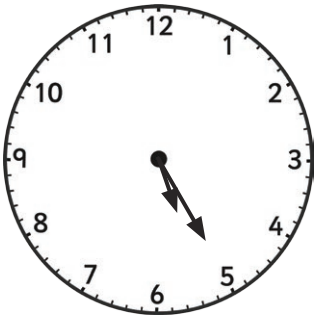

5:25

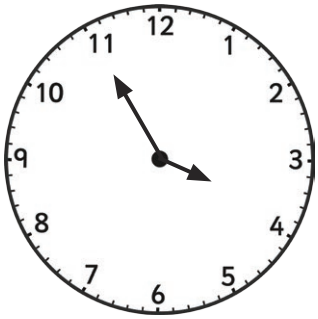

3:55

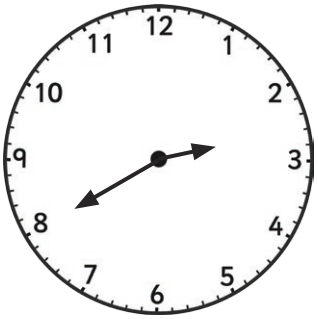

2:40

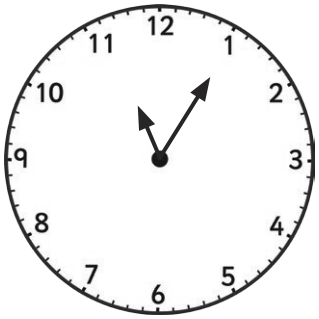

11:05

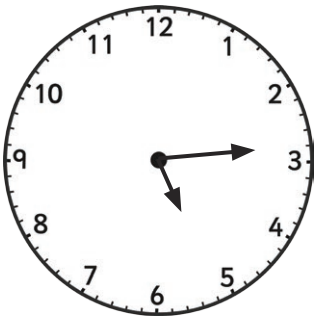

5:14

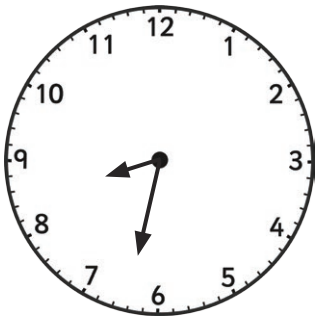

8:32

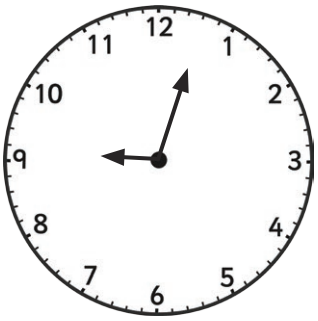

9:03

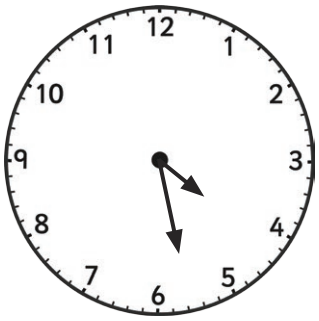

4:28

# Tell the Time: Writing the Time
# **Answers**

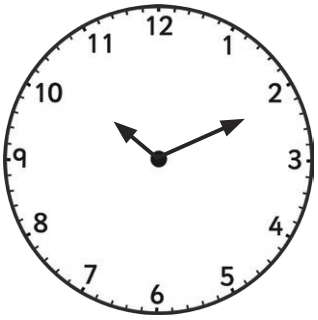

10:11

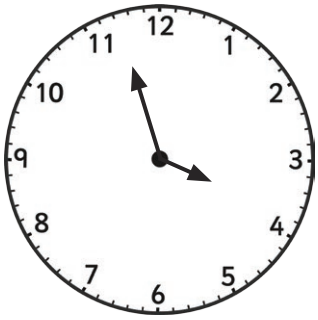

3:57

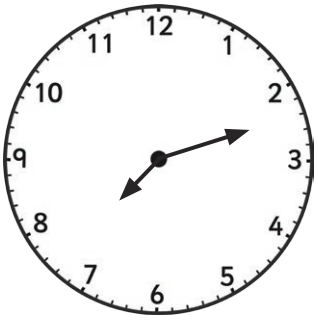

7:12

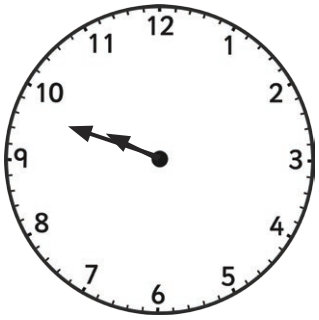

9:48

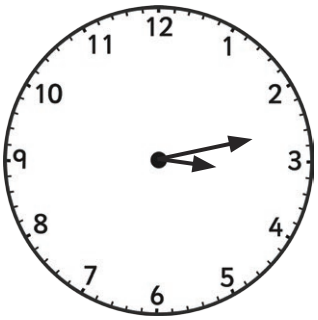

3:13

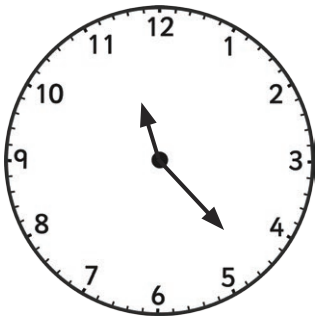

11:23

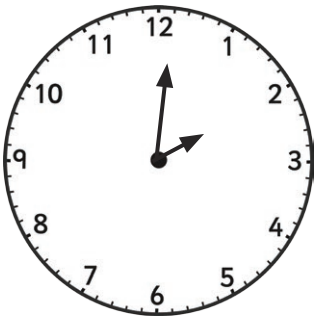

2:01

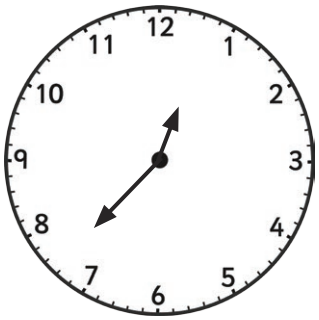

12:37

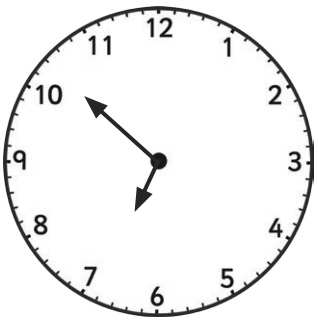

6:52

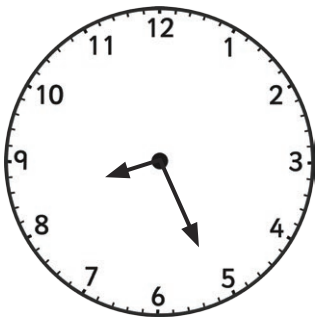

8:26

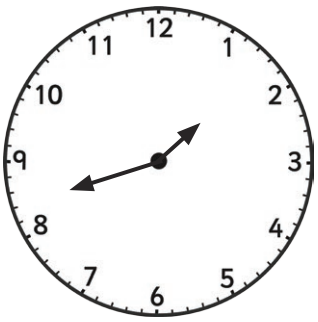

1:42

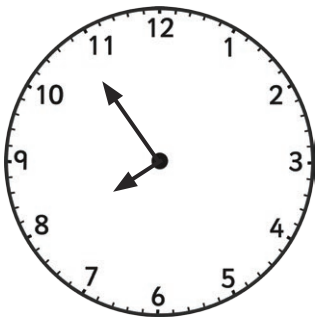

7:54

# Tell the Time: Drawing the Time
# **Answers**

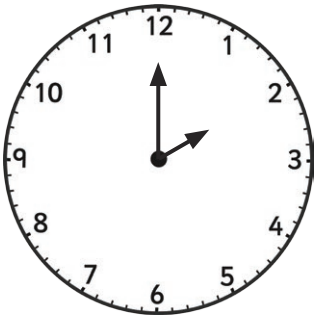

2 o'clock

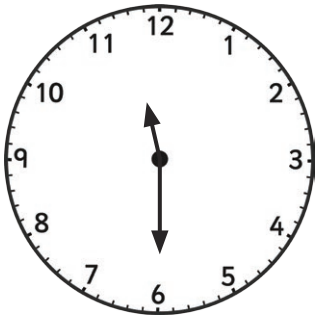

half past 11

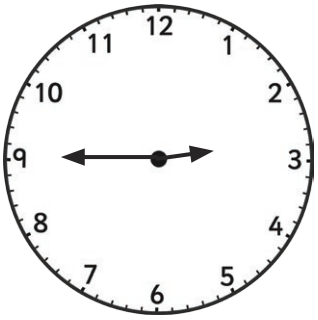

quarter to 3

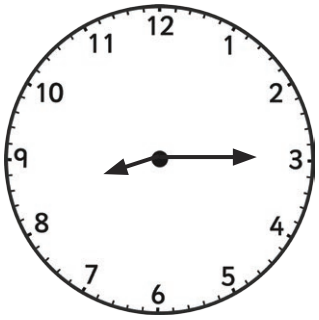

quarter past 8

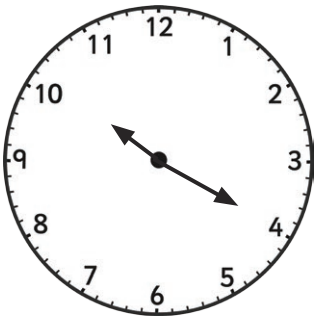

10:20

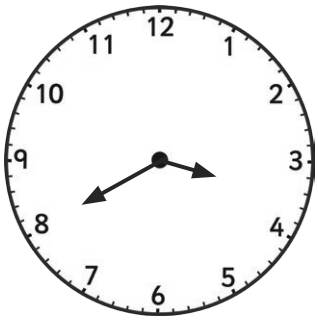

3:40

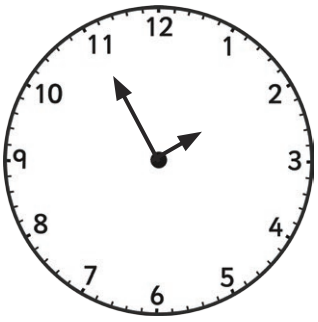

1:55

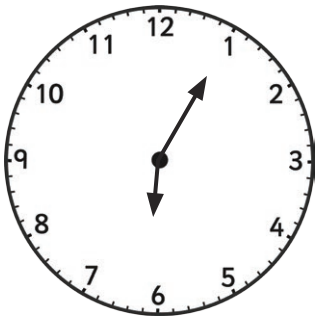

6:05

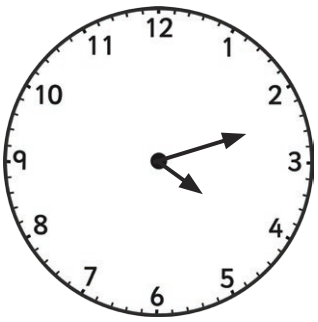

4:12

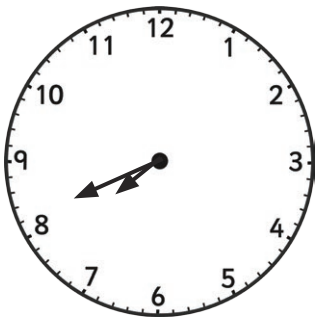

7:41

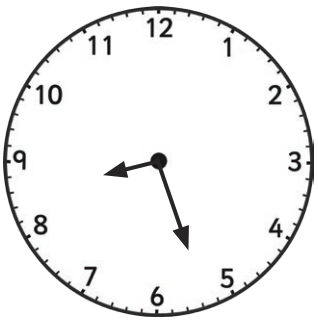

8:27

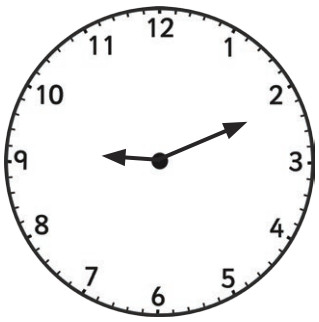

9:11

# Tell the Time: Drawing the Time
# **Answers**

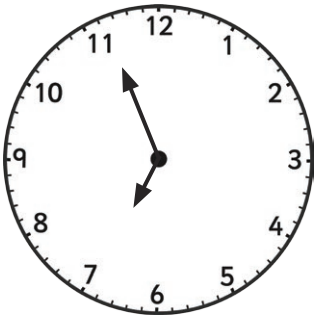
6:56

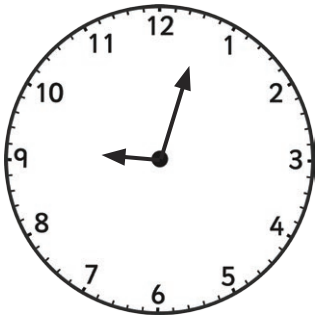
9:03

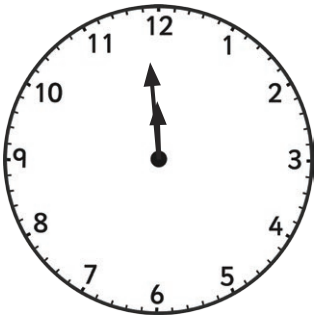
11:59

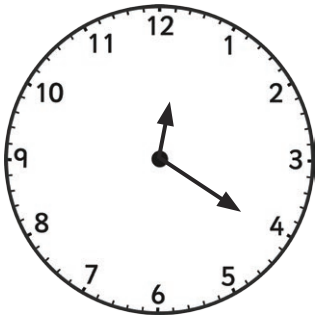
12:21

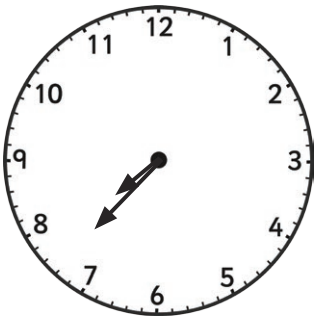
7:37

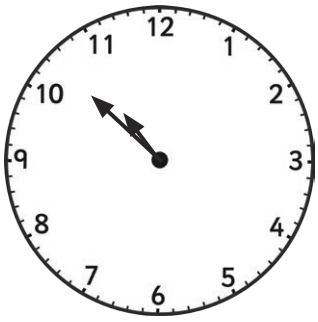
10:52

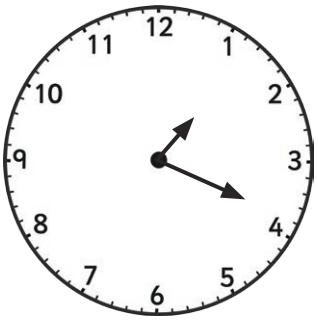
1:19

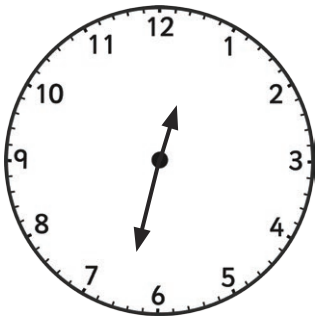
12:32

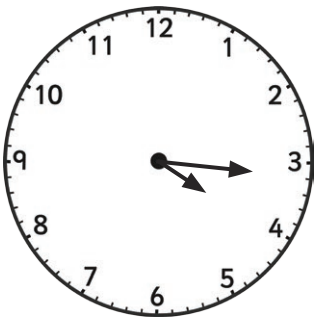
4:16

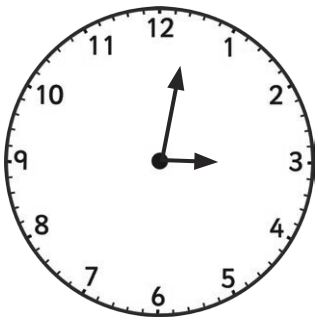
3:02

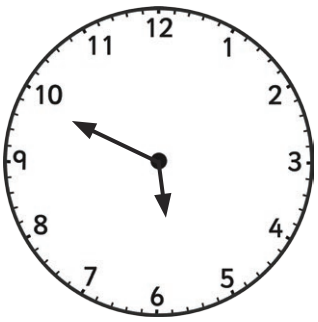
5:49

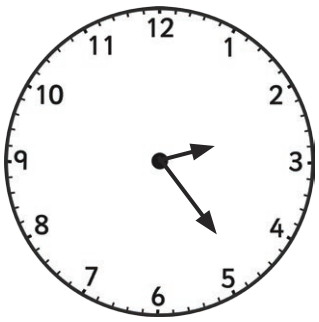
2:24

# Read, Write and Compare the Time: Analogue and Digital

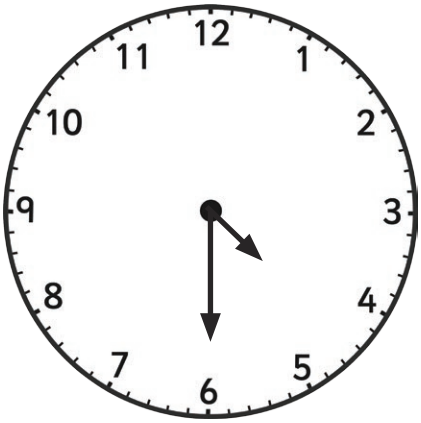

Write the time shown on these analogue clocks.

_____

_____

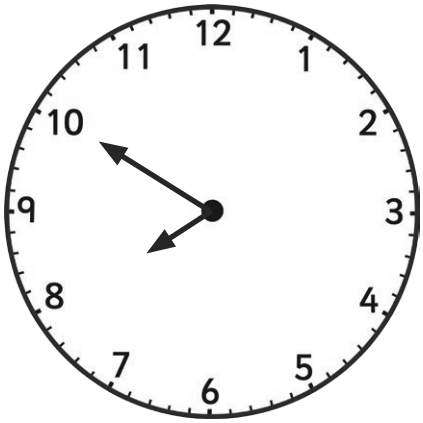

_____

_____

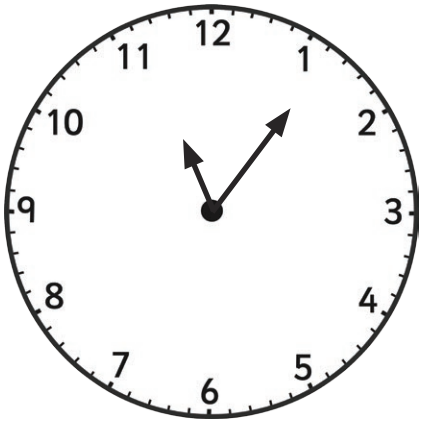

_____

_____

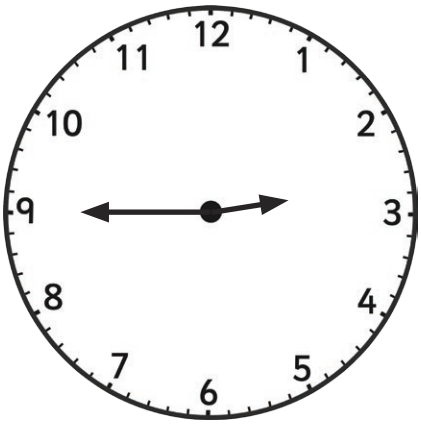

_____

_____

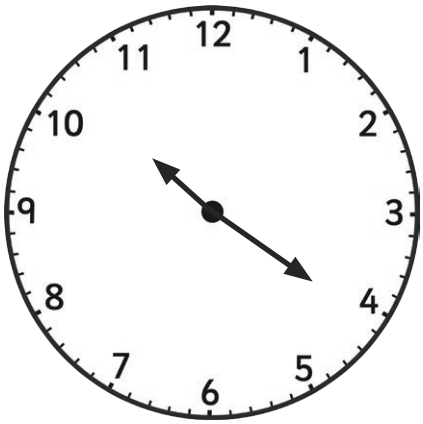

_____

_____

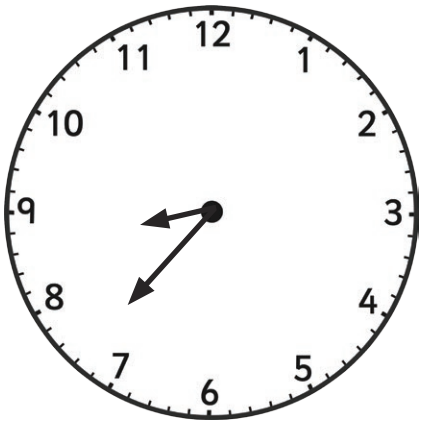

_____

_____

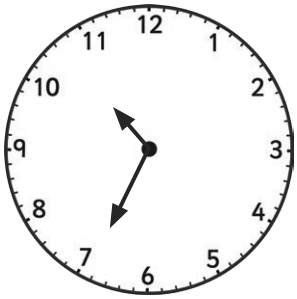

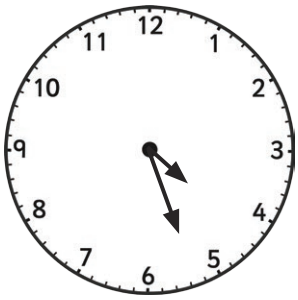

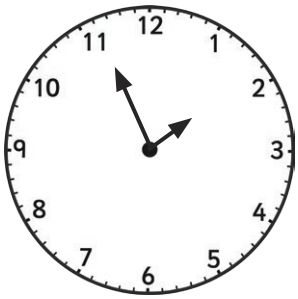

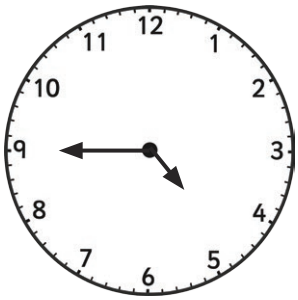

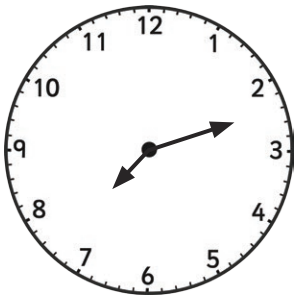

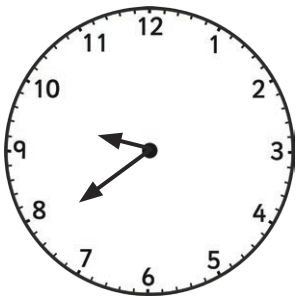

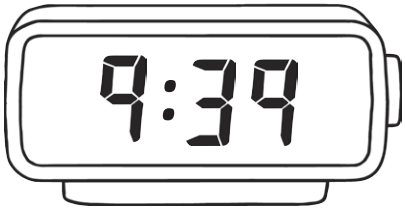

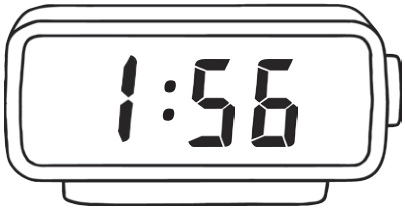

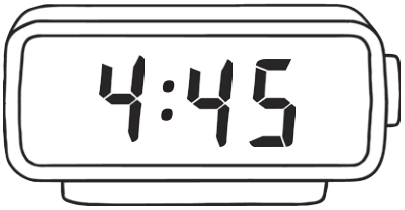

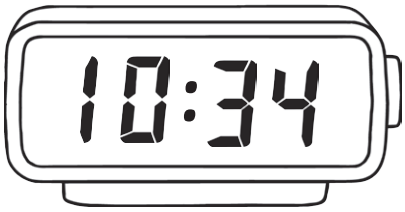

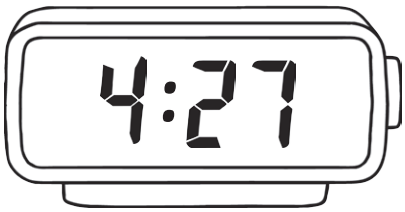

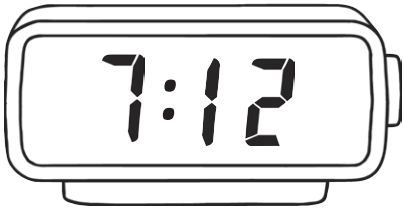

Match the analogue to the digital by drawing a line between clocks with the same time.

# Read, Write and Compare the Time: Analogue and Digital Answers

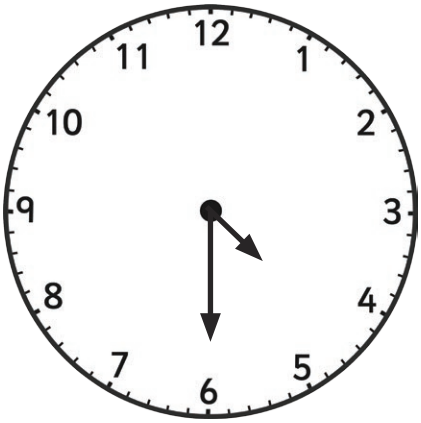

Write the time shown on these analogue clocks.

**4:30**

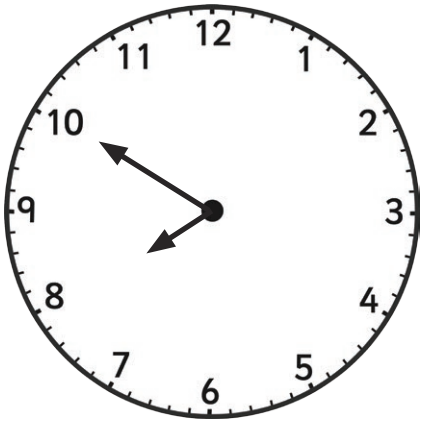

**7:50**

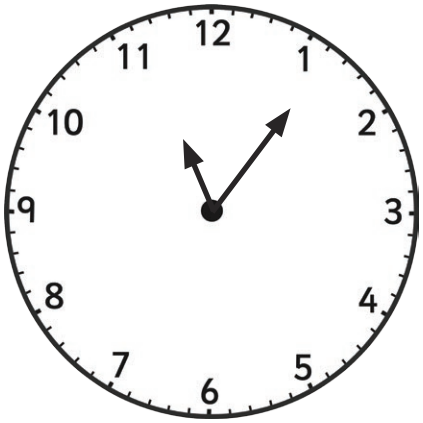

**11:06**

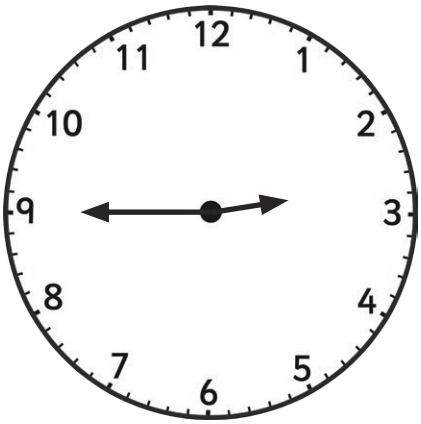

**2:45**

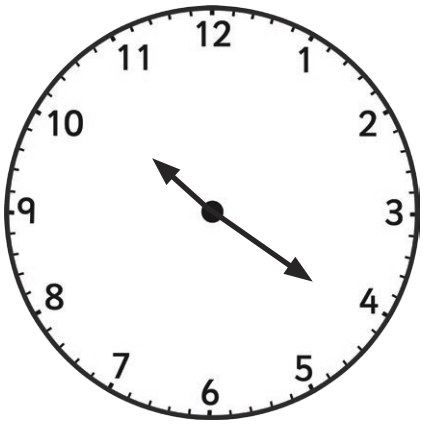

**10:21**

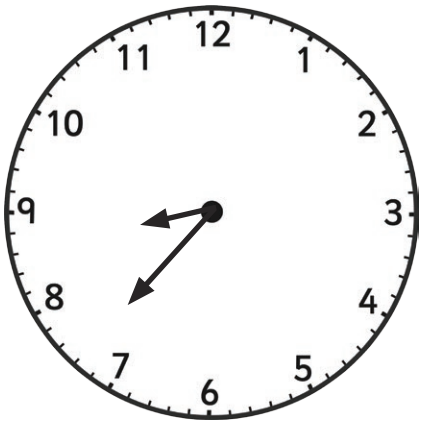

**8:37**

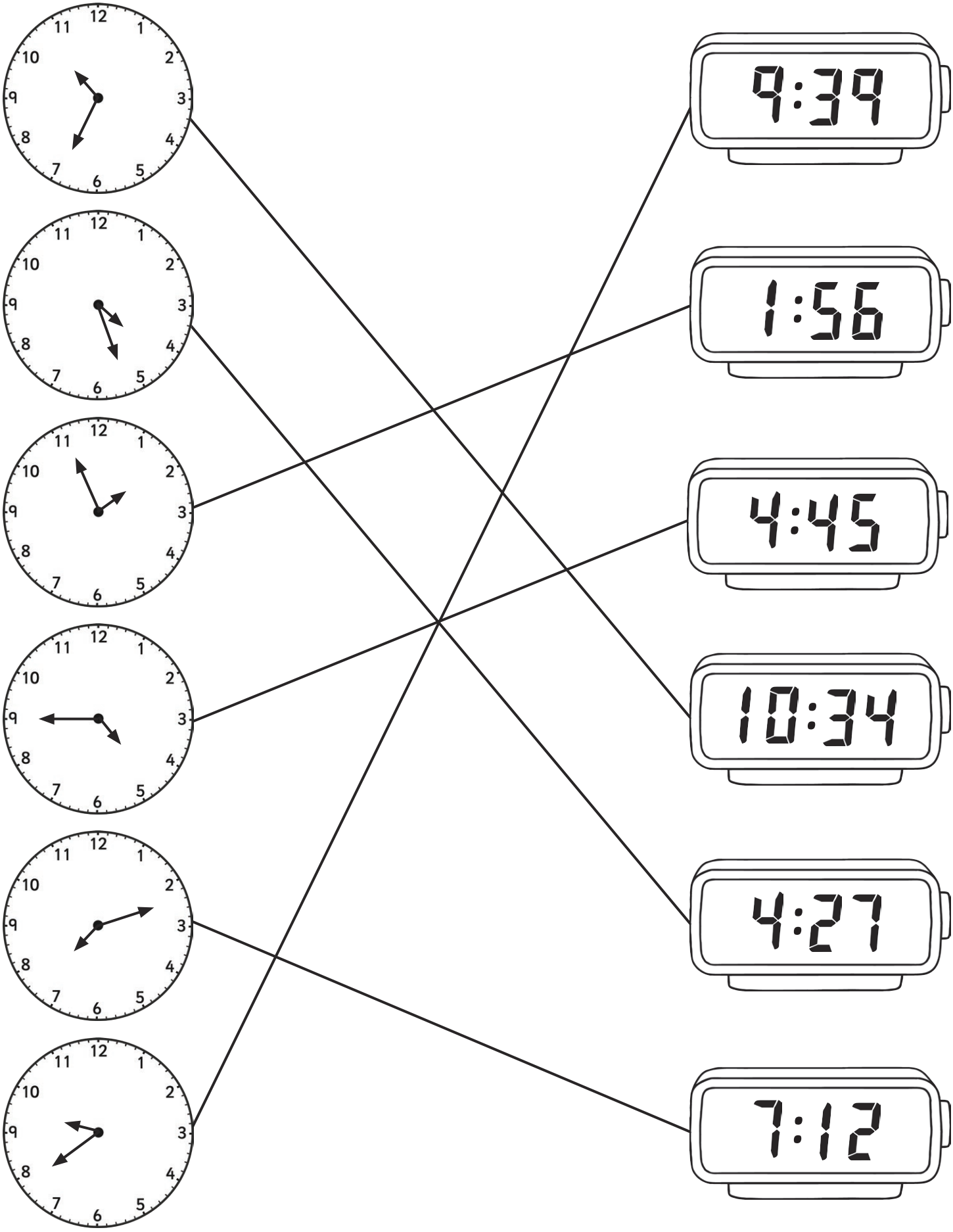

Match the analogue to the digital by drawing a line between clocks with the same time.

# Tell the Time: Writing the Time

Write the time shown on each clock.

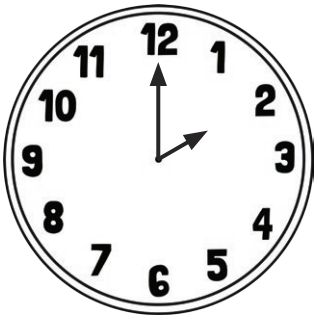

_____ o'clock

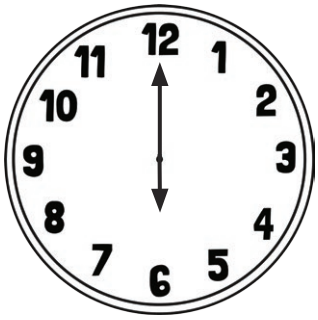

_____ o'clock

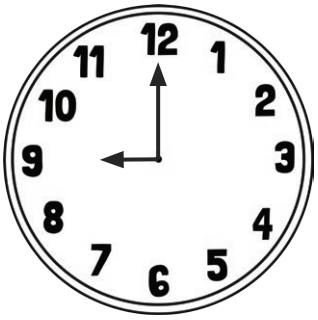

_____ o'clock

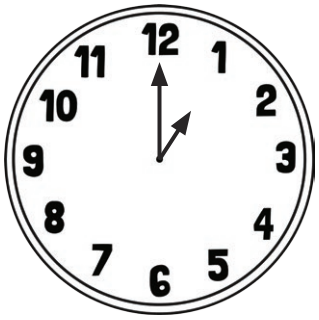

_____ o'clock

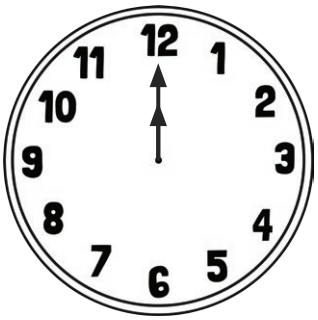

_____ o'clock

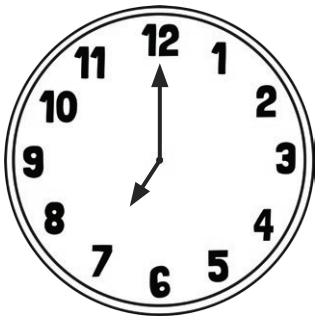

_____ o'clock

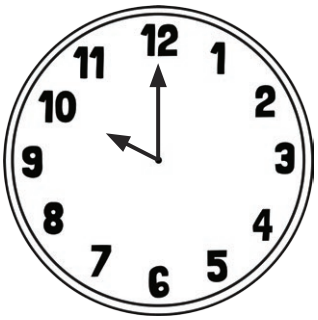

_____ o'clock

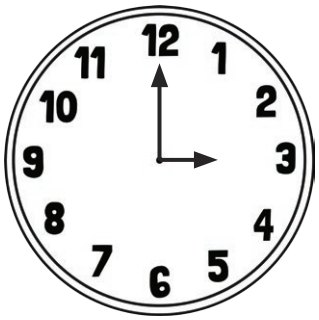

_____ o'clock

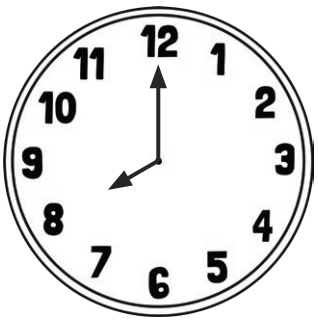

_____ o'clock

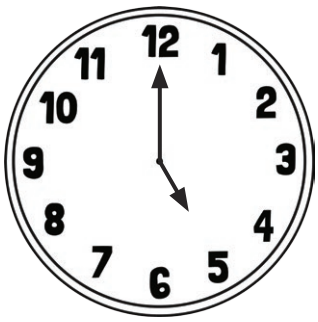

_____ o'clock

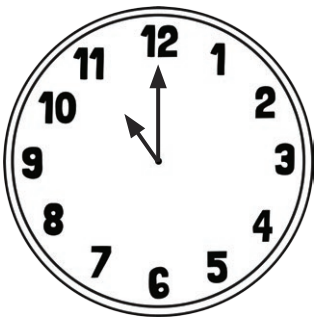

_____ o'clock

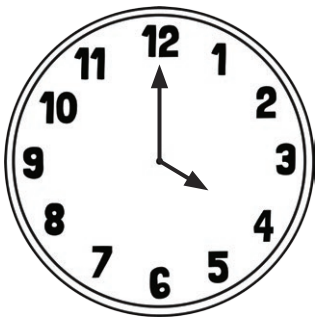

_____ o'clock

# Tell the Time: Drawing the Time

Draw the time on each clock.

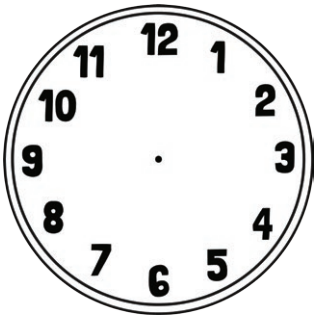

5 o'clock

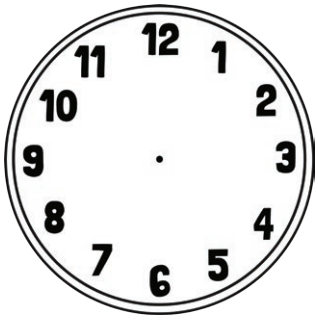

11 o'clock

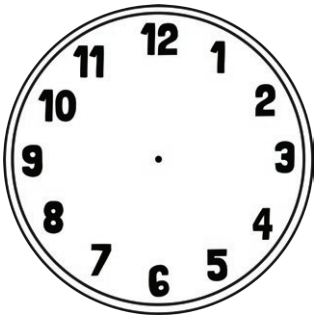

4 o'clock

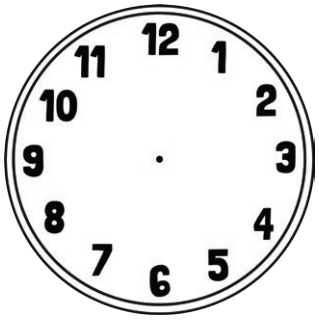

9 o'clock

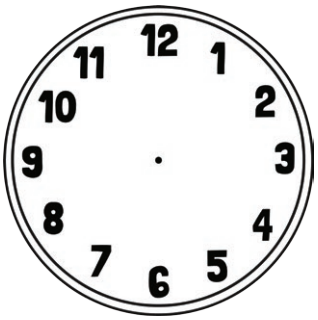

1 o'clock

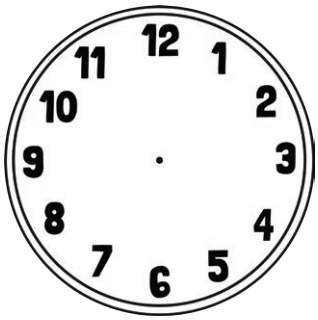

10 o'clock

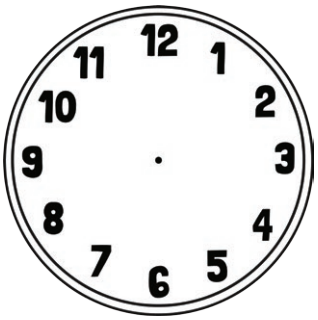

2 o'clock

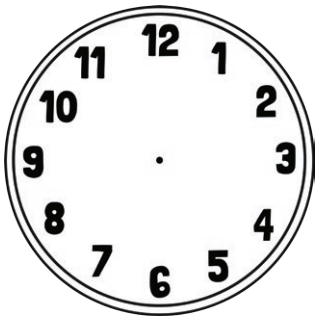

6 o'clock

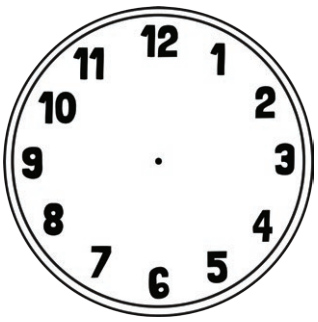

3 o'clock

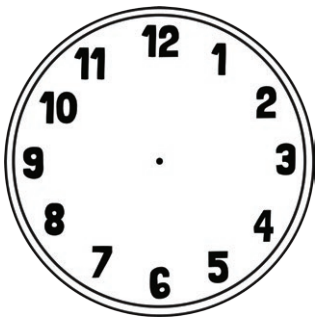

8 o'clock

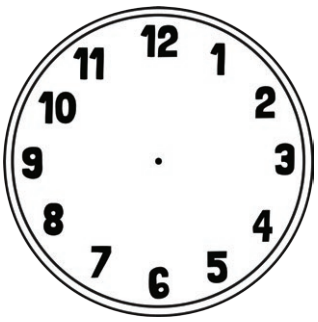

12 o'clock

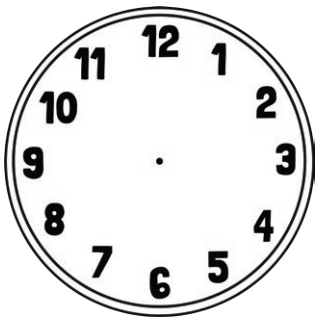

7 o'clock

# Tell the Time: Writing the Time
## **Answers**

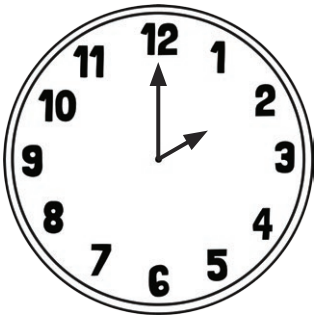

2 o'clock

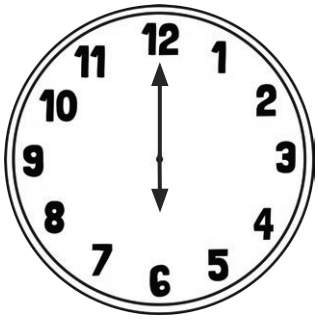

6 o'clock

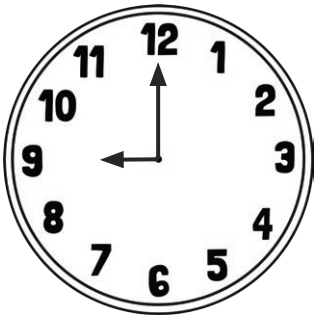

9 o'clock

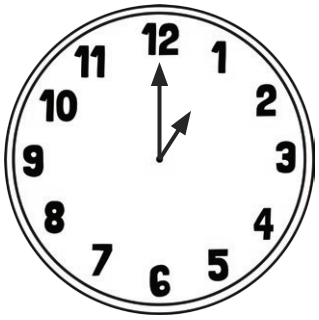

1 o'clock

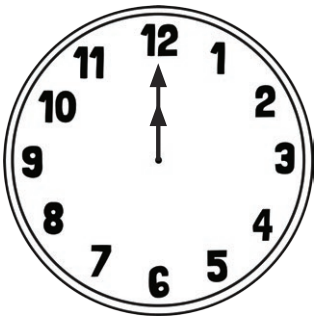

12 o'clock

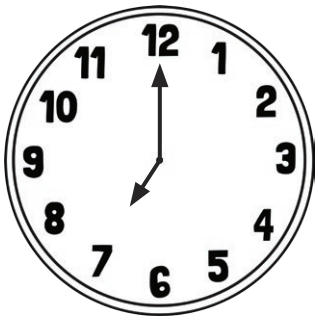

7 o'clock

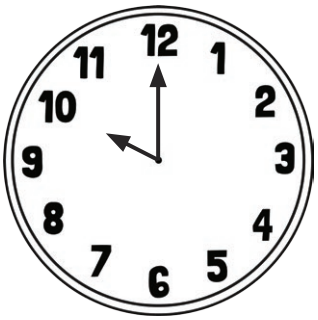

10 o'clock

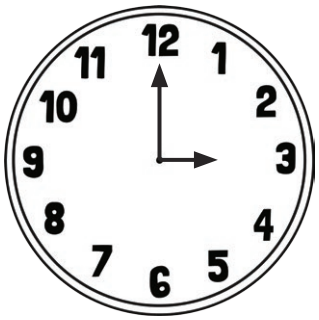

3 o'clock

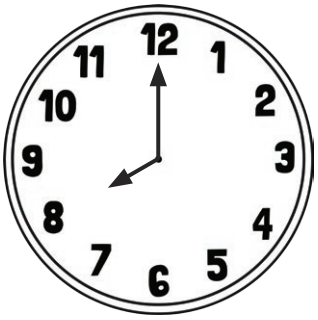

8 o'clock

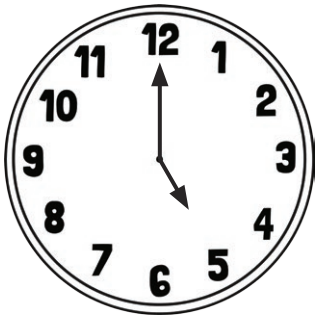

5 o'clock

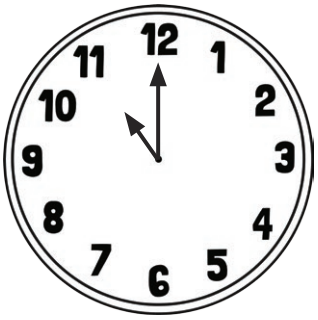

11 o'clock

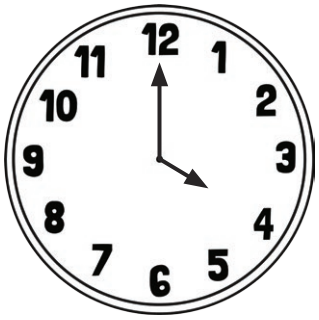

4 o'clock

# Tell the Time: Drawing the Time
## **Answers**

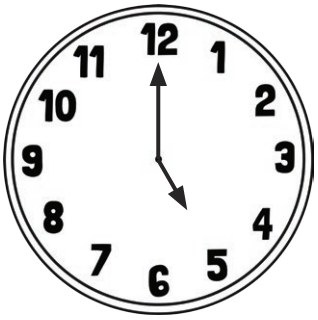

5 o'clock

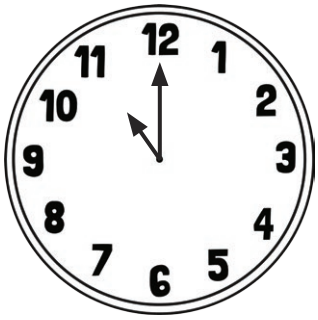

11 o'clock

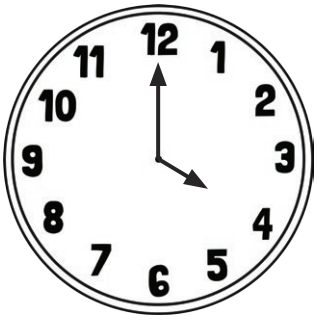

4 o'clock

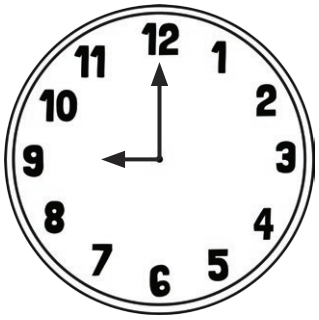

9 o'clock

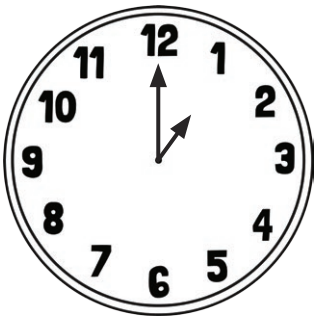

1 o'clock

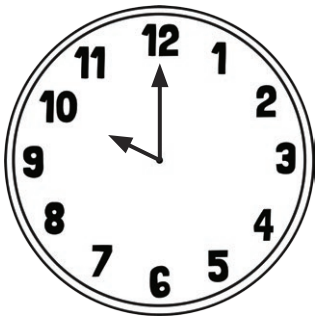

10 o'clock

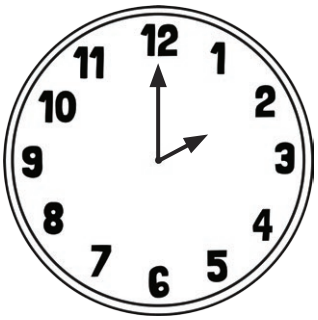

2 o'clock

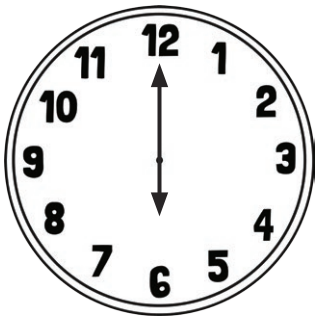

6 o'clock

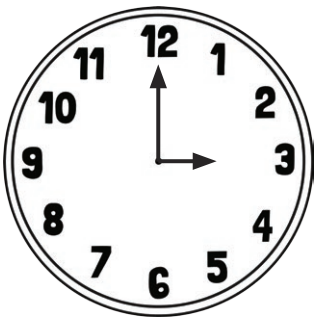

3 o'clock

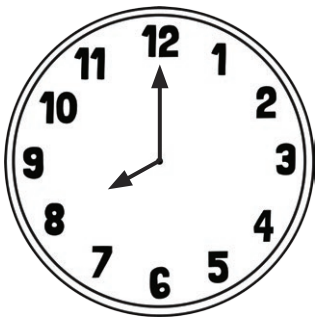

8 o'clock

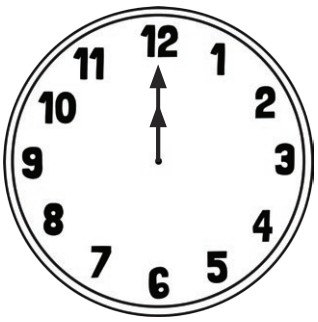

12 o'clock

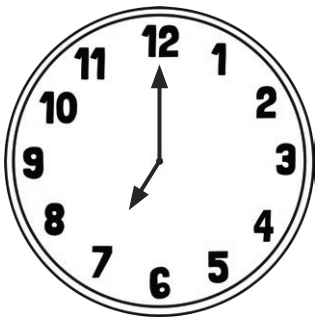

7 o'clock

# Working with Time

## Middle Ability

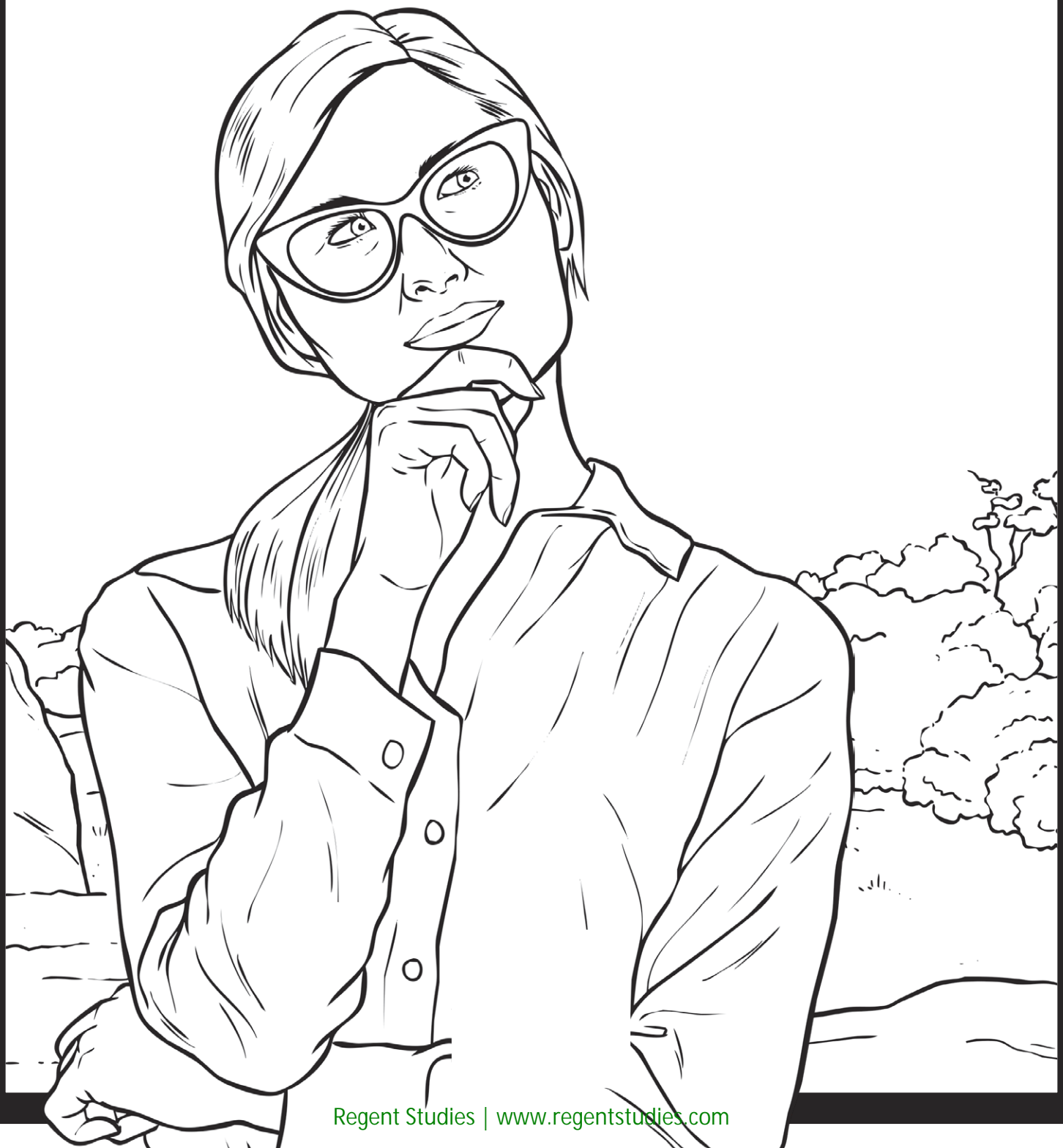

# Read, Write and Compare the Time: 12-Hour and 24-Hour

Read the time on these analogue clocks. Write each time in 12-hour and 24-hour formats.

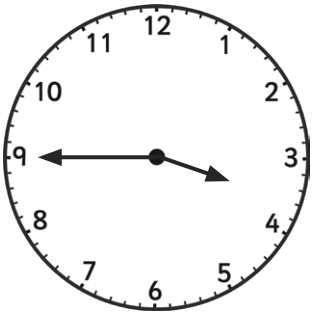

In the morning

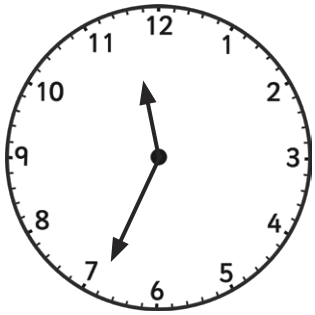

In the evening

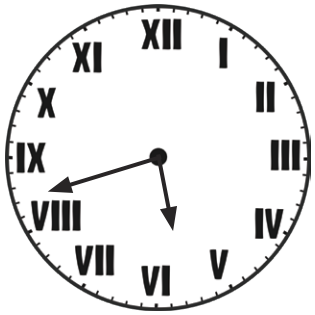

In the afternoon

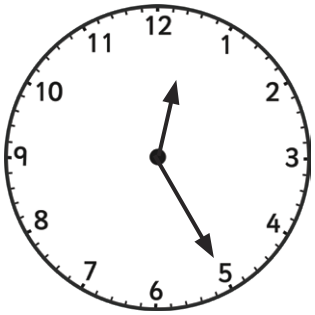

In the early morning

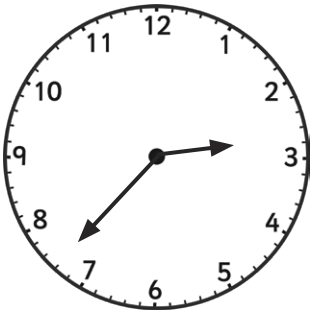

In the afternoon

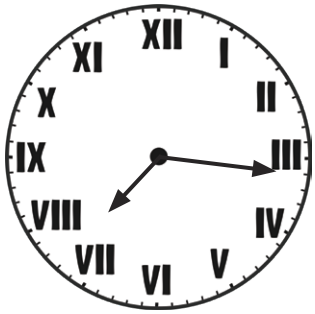

In the morning

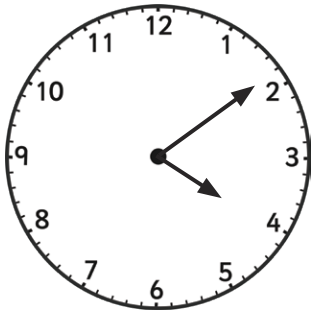

In the morning

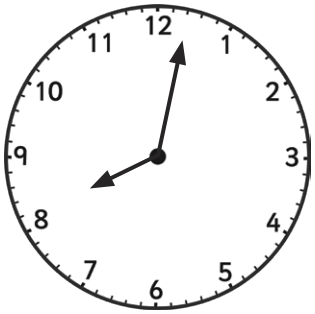

In the evening

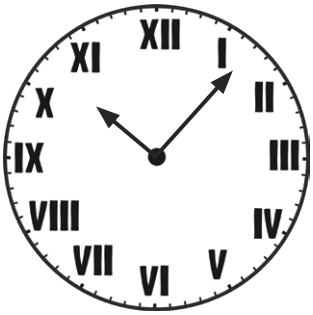

In the morning

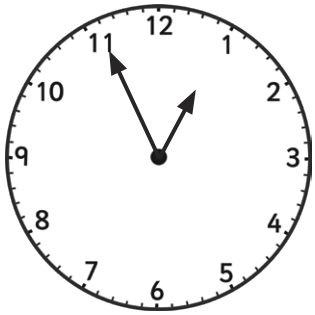

In the afternoon

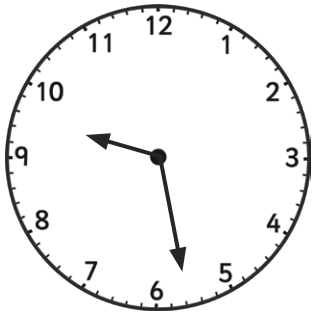

In the evening

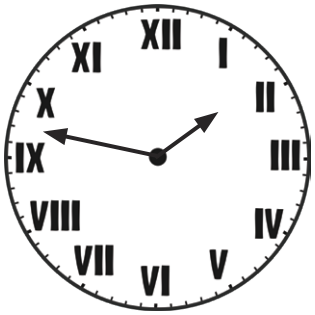

In the afternoon

# Read, Write and Compare the Time:
## Match Analogue to Digital

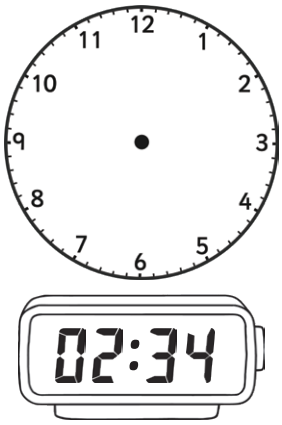

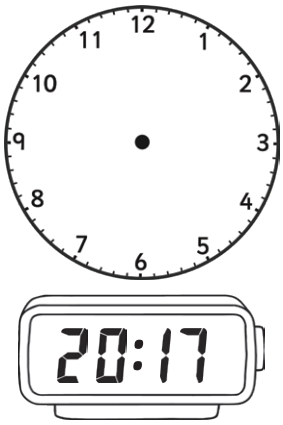

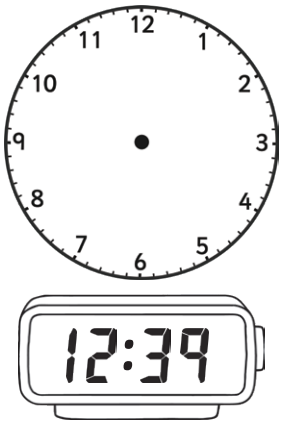

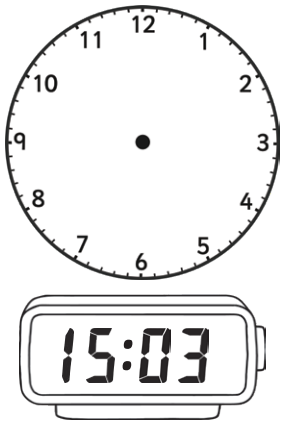

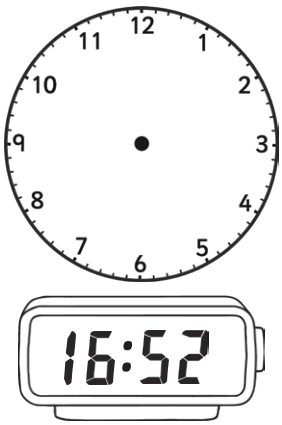

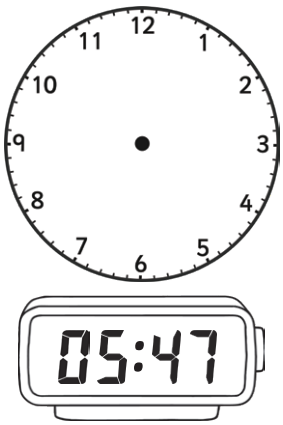

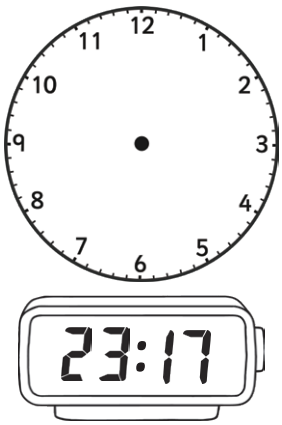

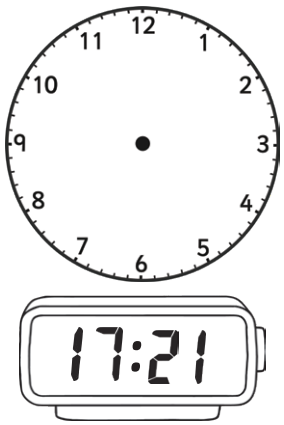

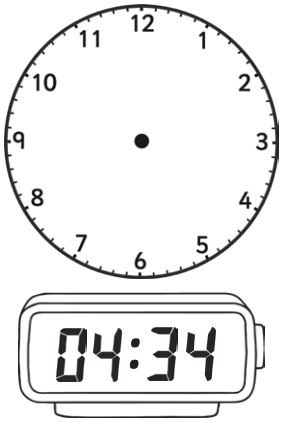

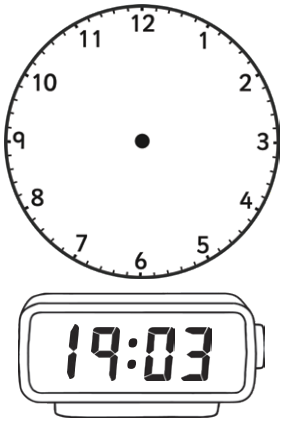

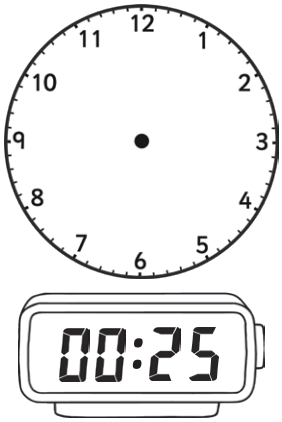

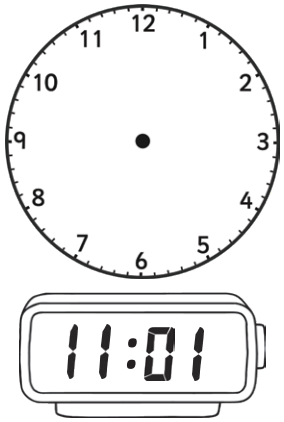

Draw the time on each clock to match the digital time.

# Compare the Time: Which Is Earlier?

For each pair of clocks, ring the earlier time.

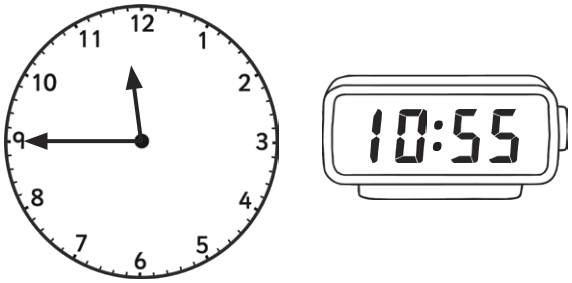


(morning)

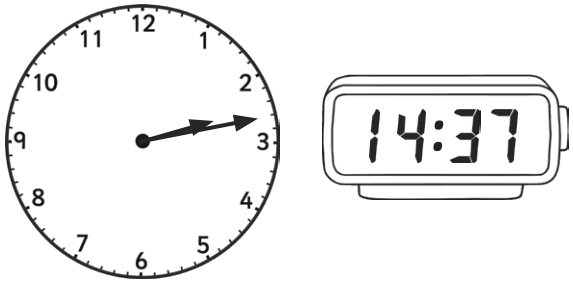


(afternoon)

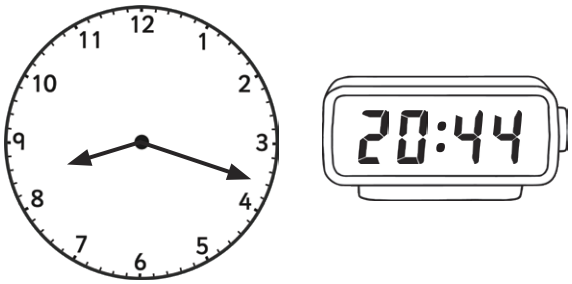


(evening)

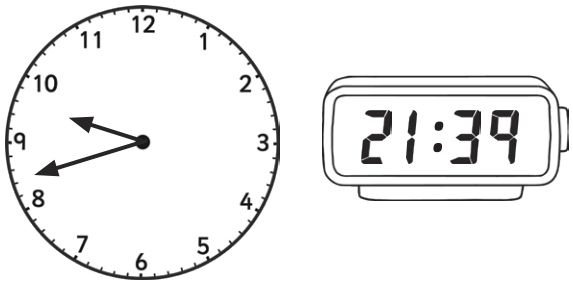


(evening)

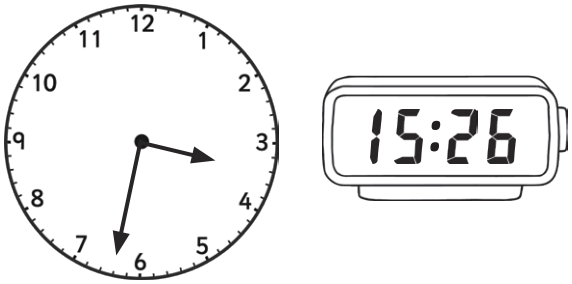


(afternoon)

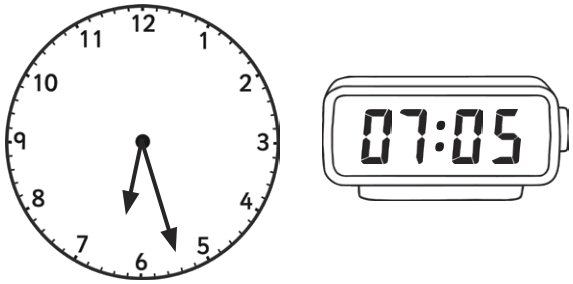


(morning)

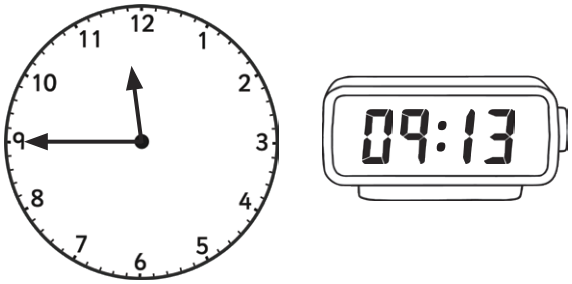


(morning)

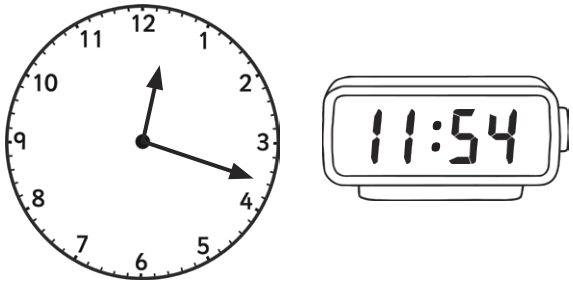


(afternoon)

# Read, Write and Compare the Time: 12-Hour and 24-Hour Answers

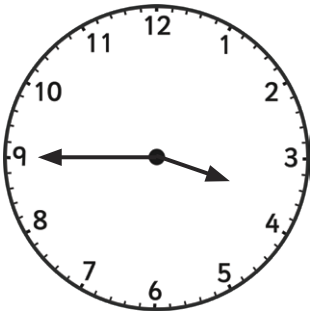

Read the time on these analogue clocks. Write each time in 12-hour and 24-hour formats.

In the morning
**3:45 a.m.**
**03:45**

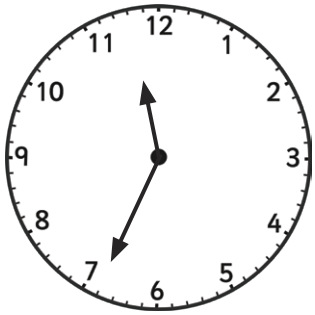

In the evening
**11:34 p.m.**
**23:34**

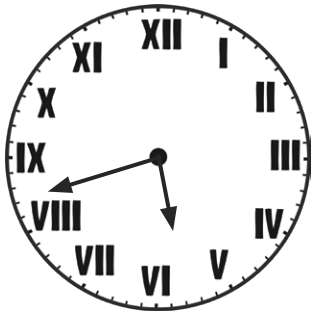

In the afternoon
**5:42 p.m.**
**17:42**

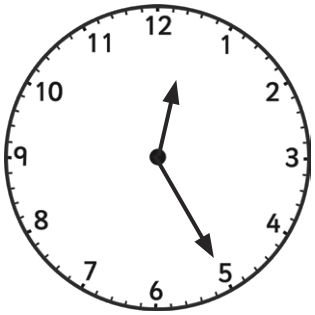

In the early morning
**12:25 a.m.**
**00:25**

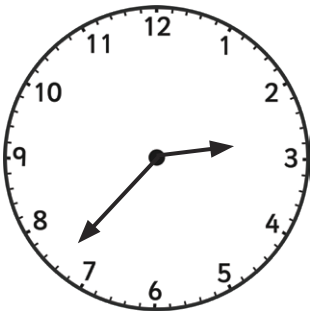

In the afternoon
**2:37 p.m.**
**14:37**

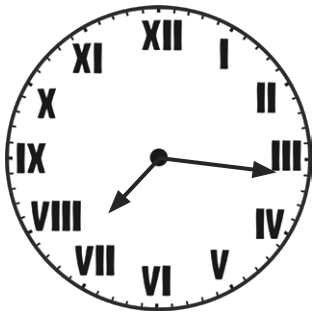

In the morning
**7:16 a.m.**
**07:16**

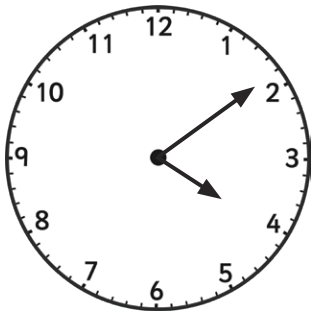

In the morning
**4:09 a.m.**
**04:09**

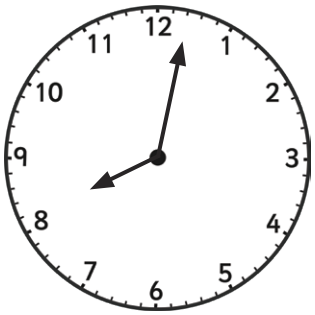

In the evening
**8:02 p.m.**
**20:02**

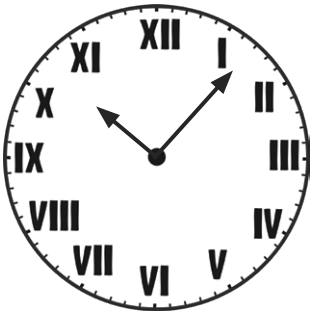

In the morning
**10:07 a.m.**
**10:07**

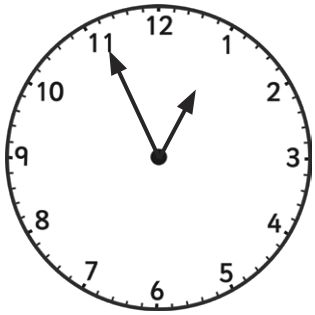

In the afternoon
**12:56 p.m.**
**12:56**

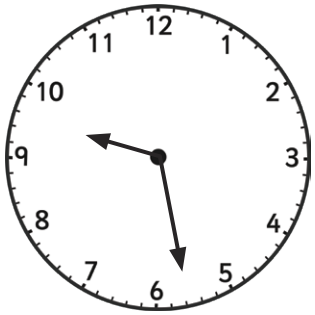

In the evening
**9:28 p.m.**
**21:28**

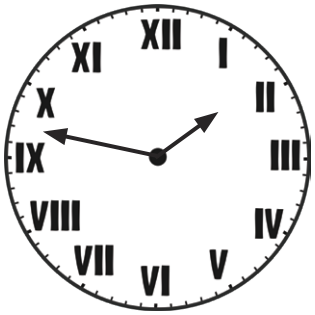

In the afternoon
**1:47 p.m.**
**13:47**

# Read, Write and Compare the Time: Match Analogue to Digital Answers

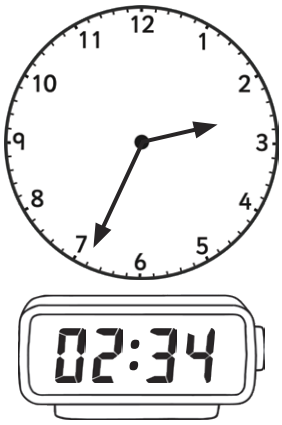

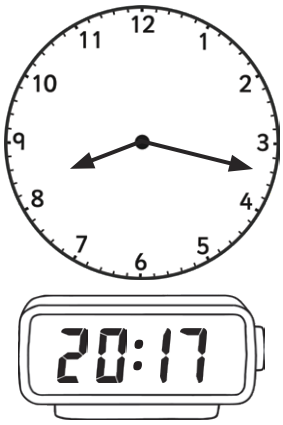

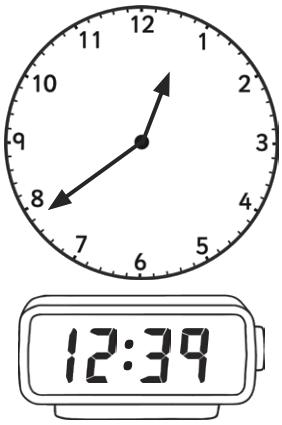

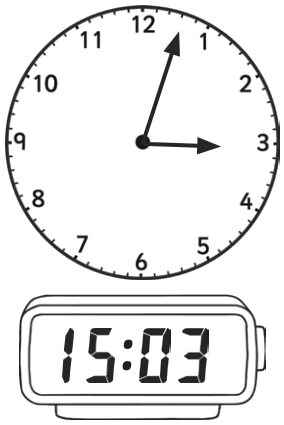

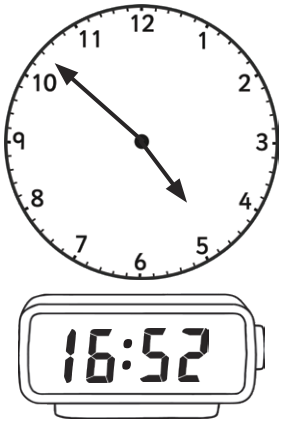

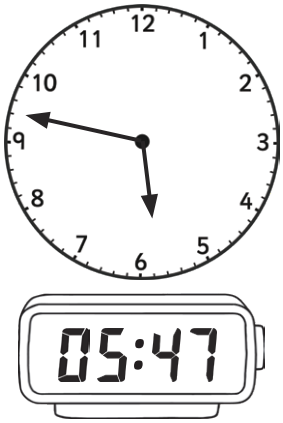

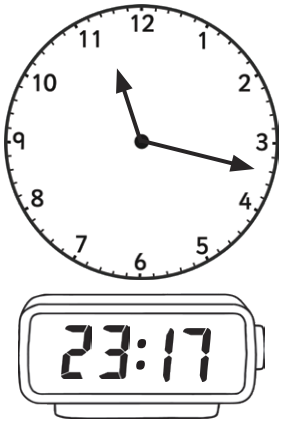

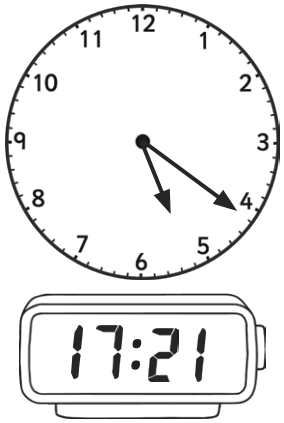

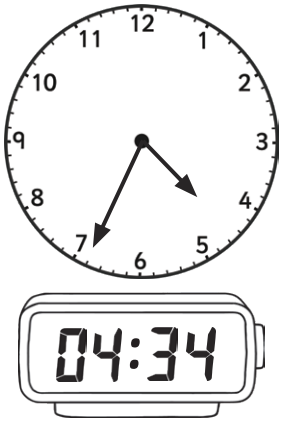

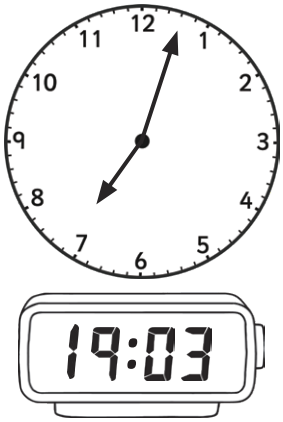

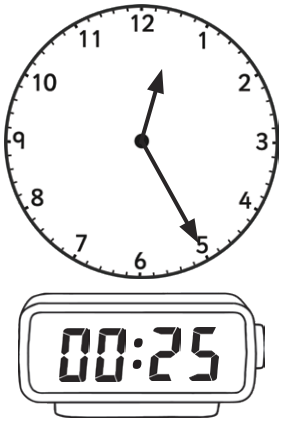

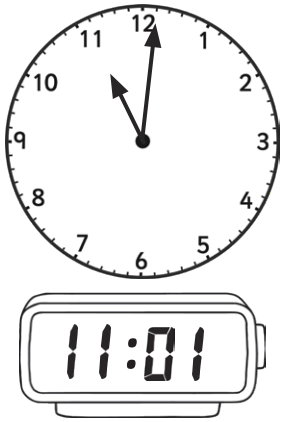

Draw the time on each clock to match the digital time.

# Compare the Time: Which Is Earlier? Answers

For each pair of clocks, ring the earlier time.

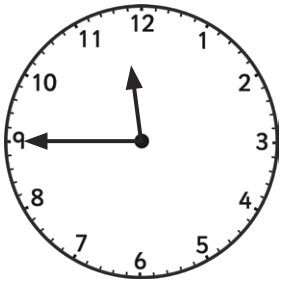

(morning)

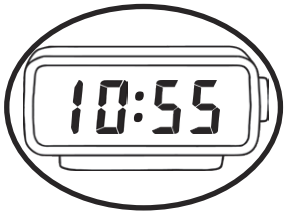


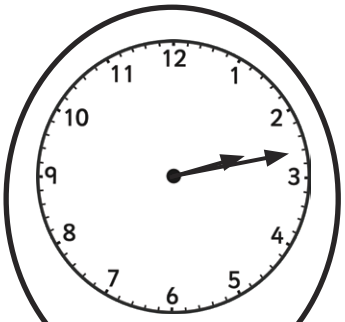

(afternoon)

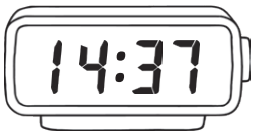


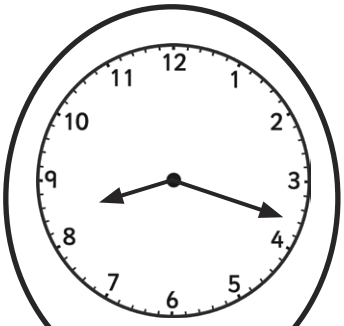

(evening)

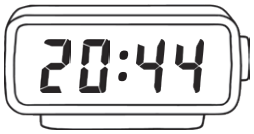


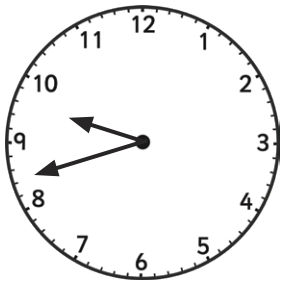

(evening)

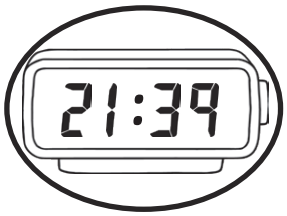


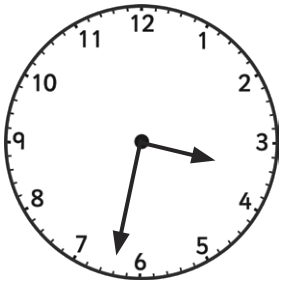

(afternoon)

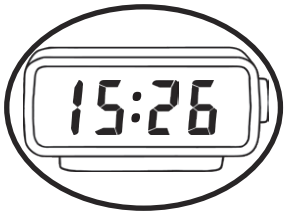


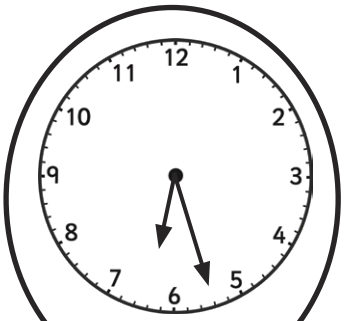

(morning)

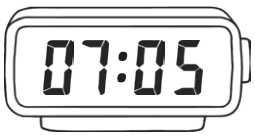


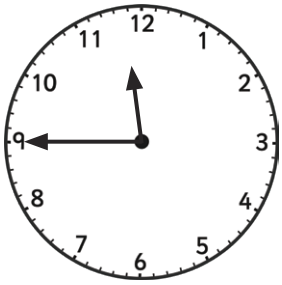

(morning)

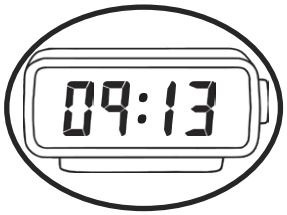


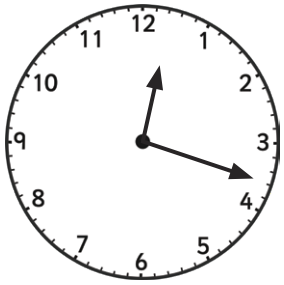

(afternoon)

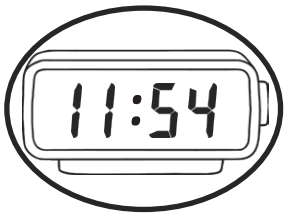

# Tell the Time: Writing the Time

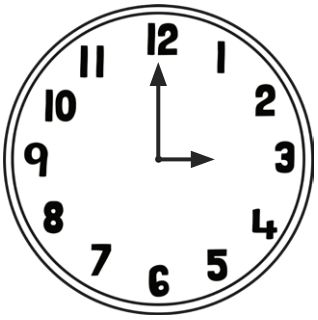

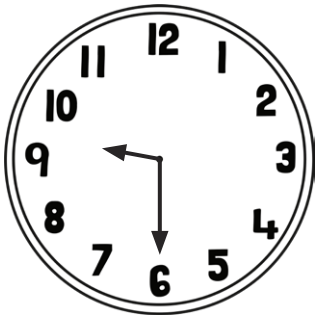

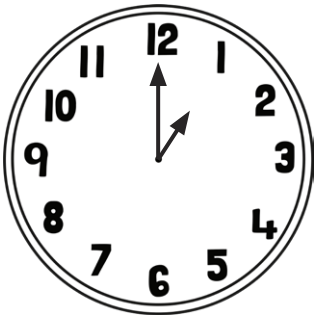

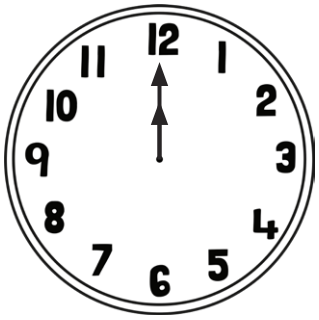

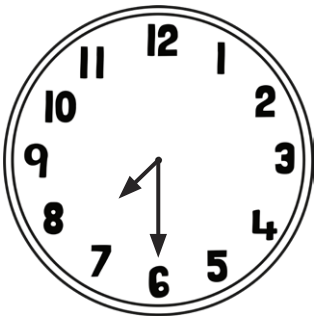

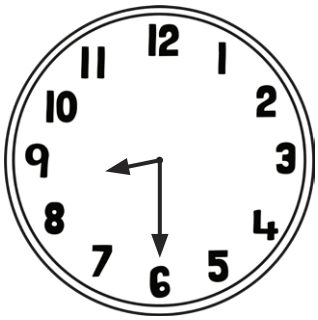

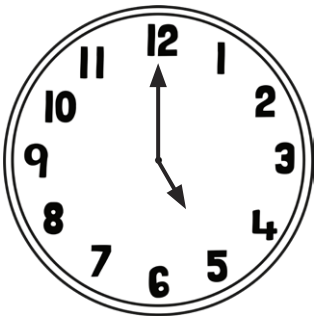

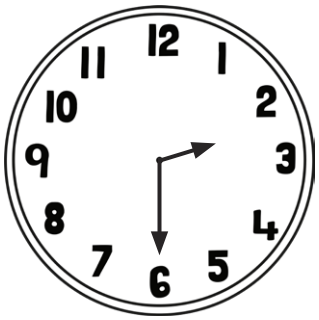

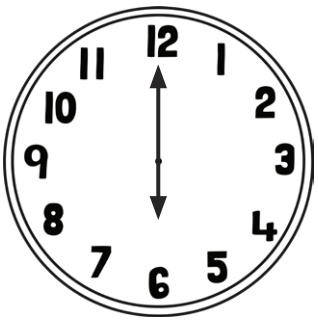

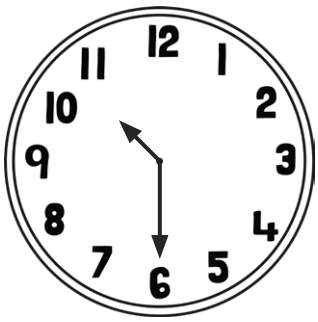

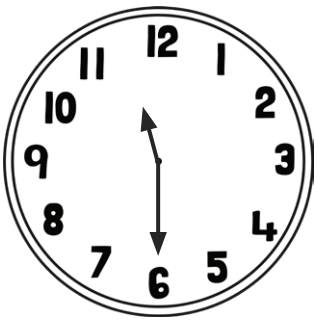

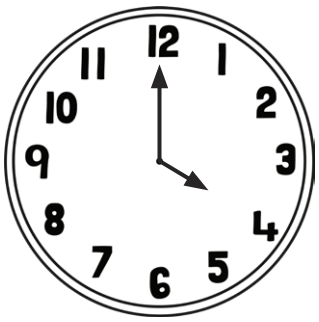

Write the time shown on each clock.

# Tell the Time: Drawing the Time

Draw the time on each clock.

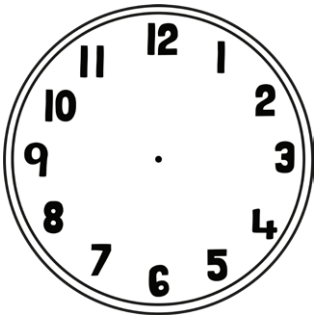

9 o'clock

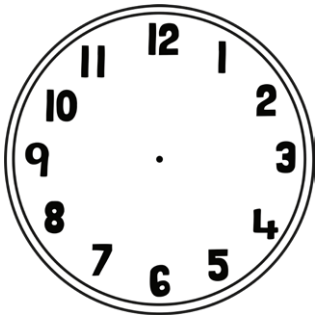

half past 3

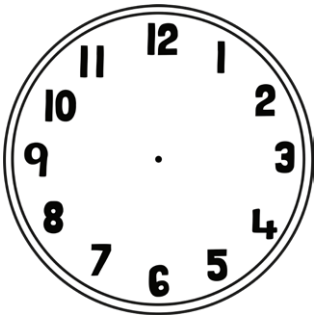

5 o'clock

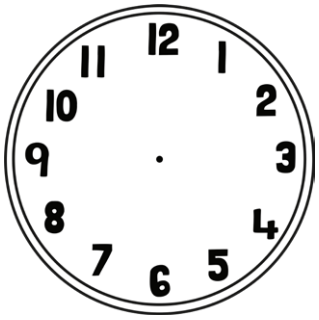

1 o'clock

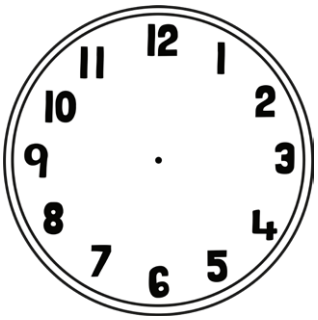

half past 7

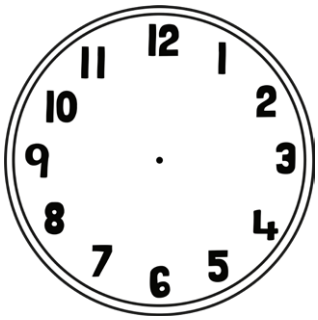

half past 8

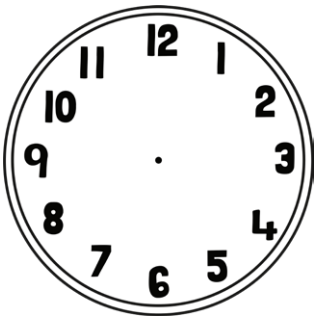

10 o'clock

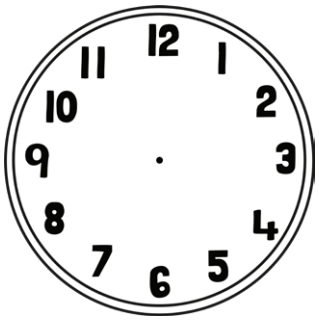

half past 12

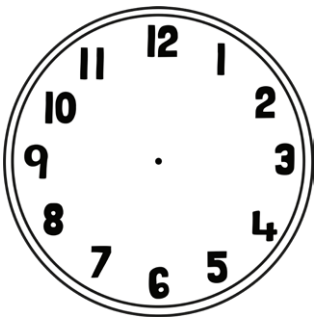

11 o'clock

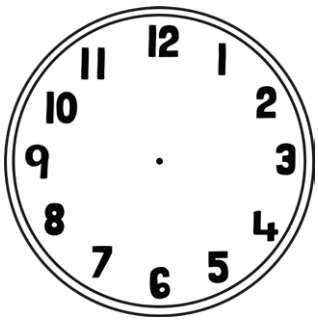

half past 4

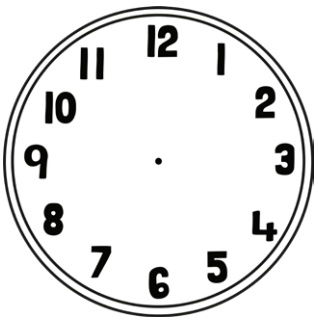

half past 6

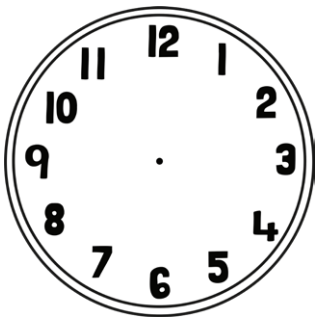

2 o'clock

# Tell the Time: Writing the Time
## **Answers**

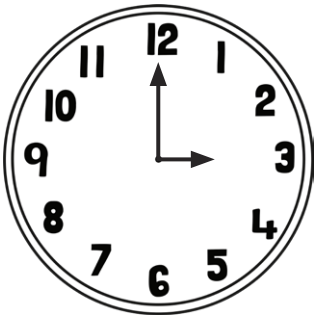

3 o'clock

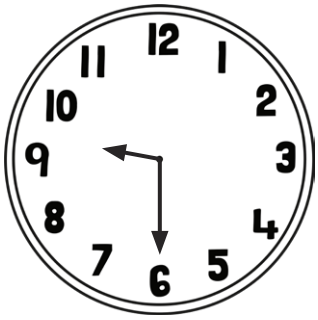

half past 9

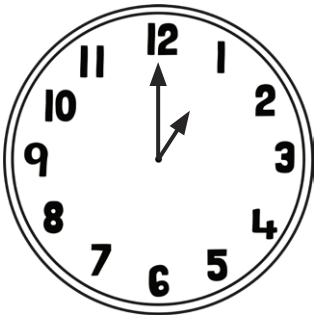

1 o'clock

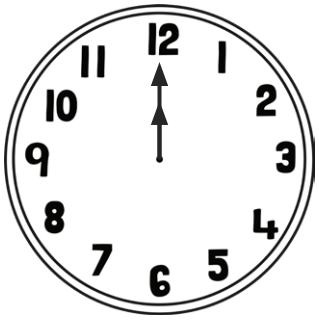

12 o'clock

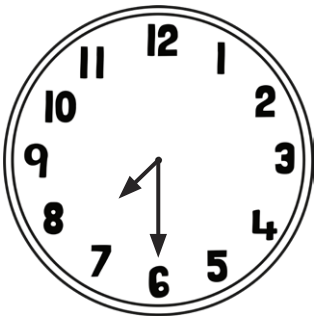

half past 7

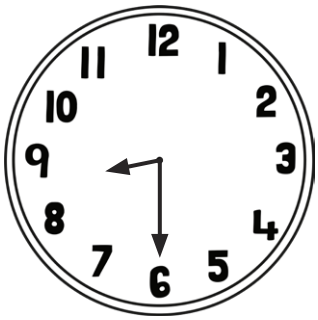

half past 8

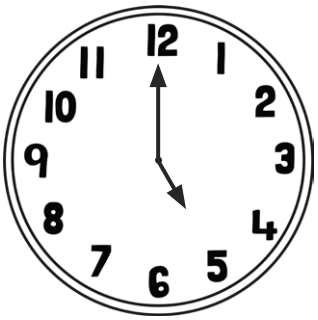

5 o'clock

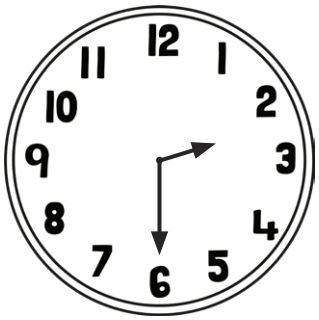

half past 2

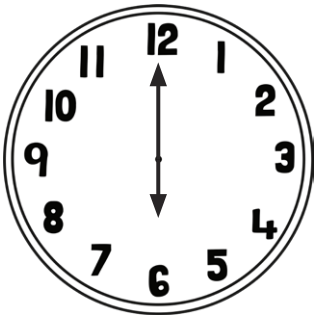

6 o'clock

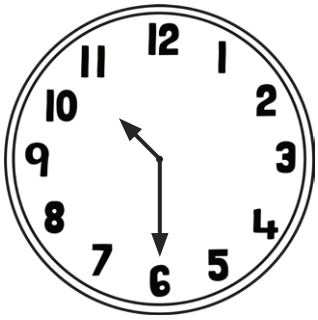

half past 10

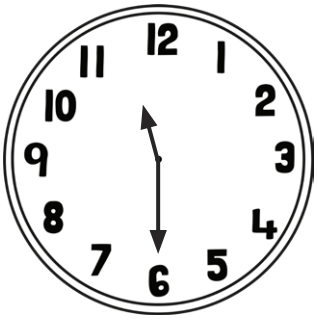

half past 11

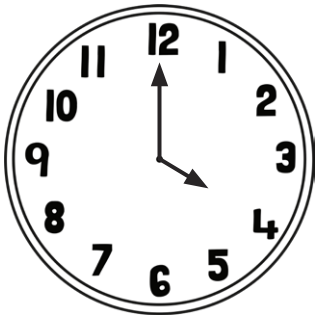

4 o'clock

# Tell the Time: Drawing the Time
## **Answers**

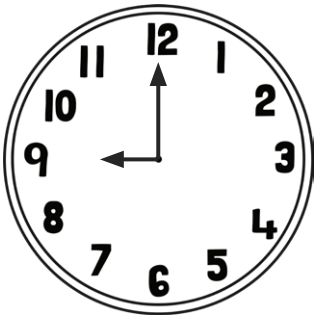

9 o'clock

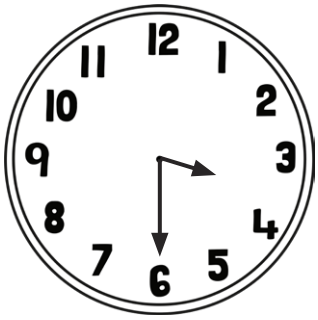

half past 3

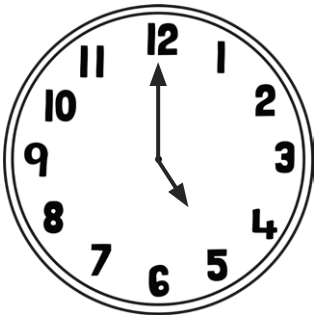

5 o'clock

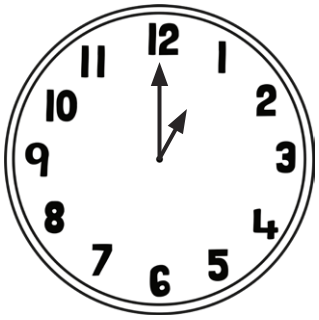

1 o'clock

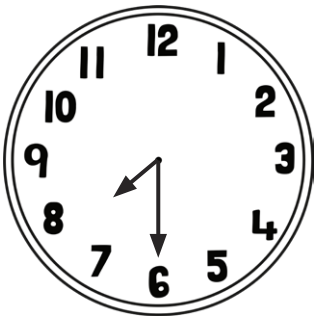

half past 7

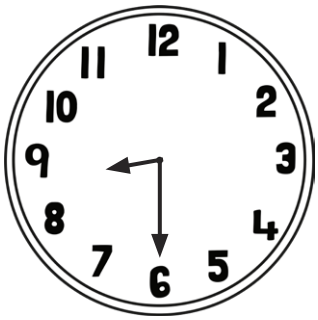

half past 8

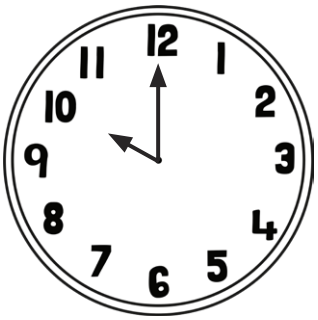

10 o'clock

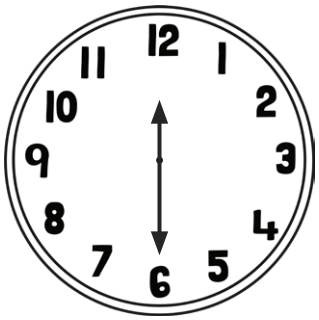

half past 12

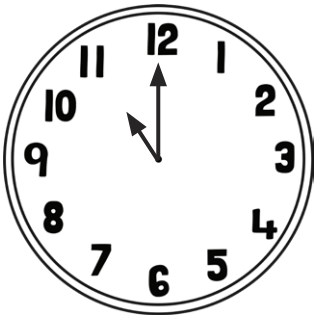

11 o'clock

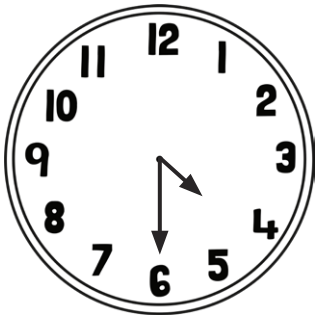

half past 4

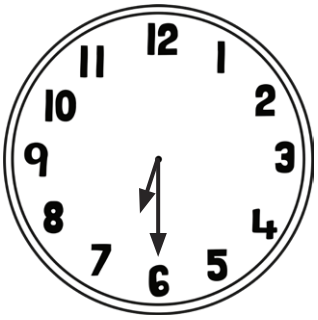

half past 6

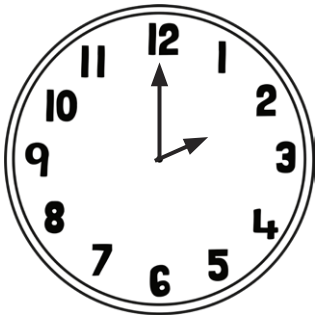

2 o'clock

# Tell the Time: Writing the Time

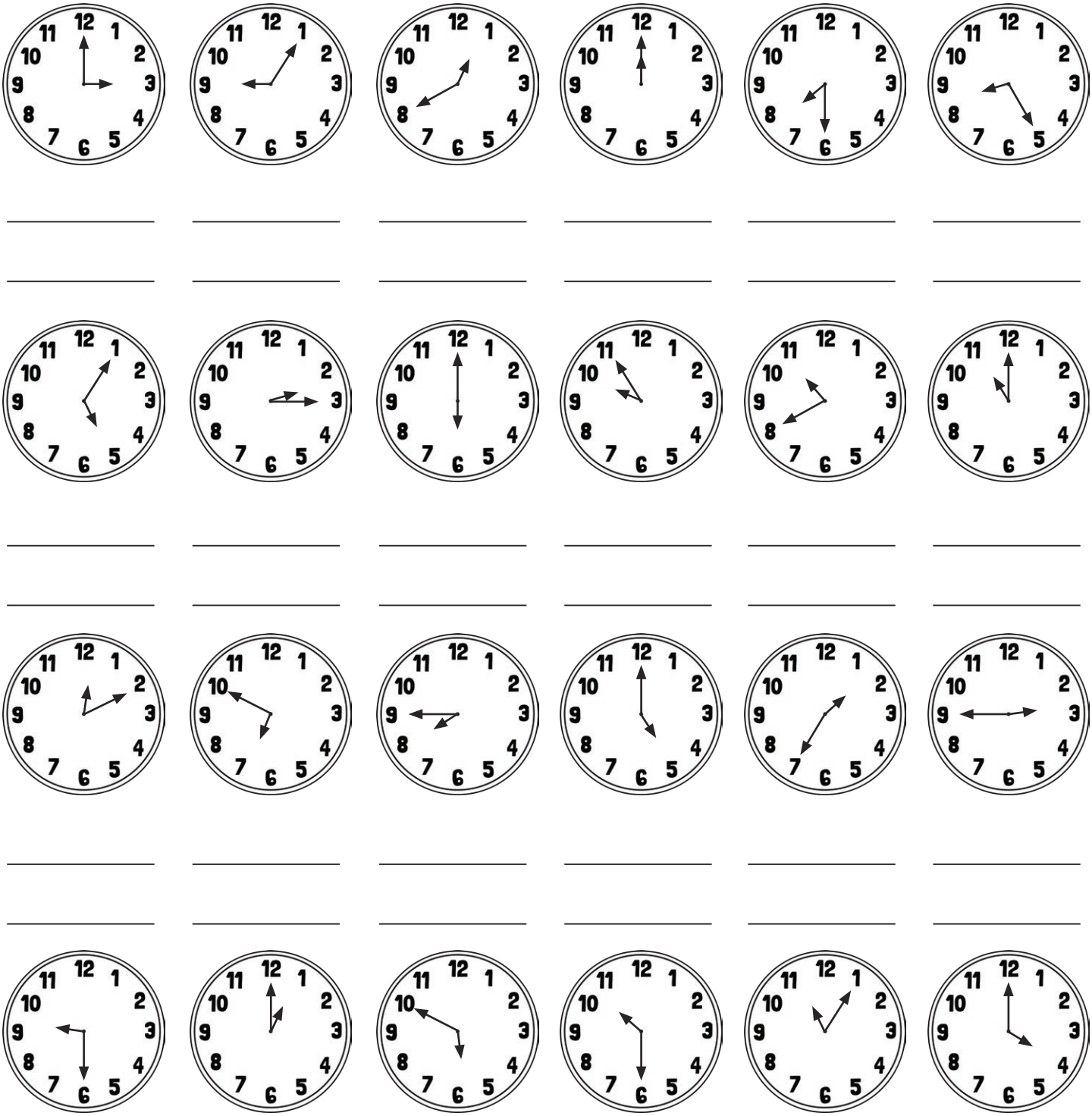

Write the time shown on each clock.

# Tell the Time: Drawing the Time

Draw the time on each clock.

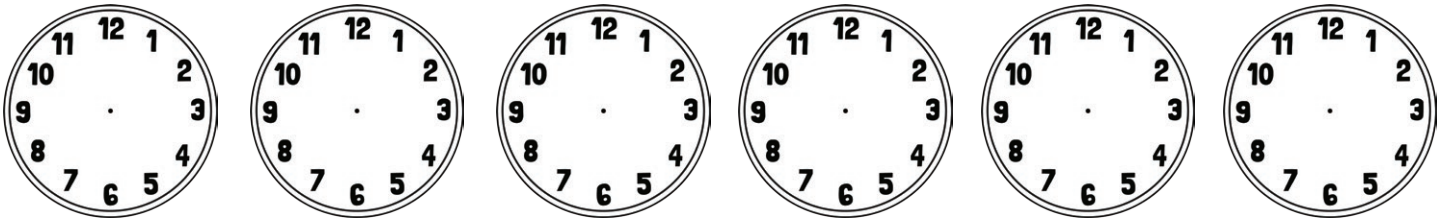

9 o'clock | half past 3 | 10 to 5 | 25 past 4 | quarter past 2 | half past 12

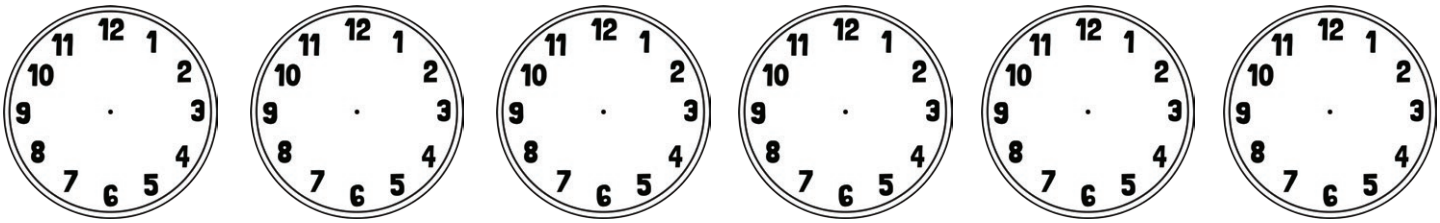

20 to 11 | 3 o'clock | half past 9 | 25 to 5 | quarter to 1 | 10 to 7

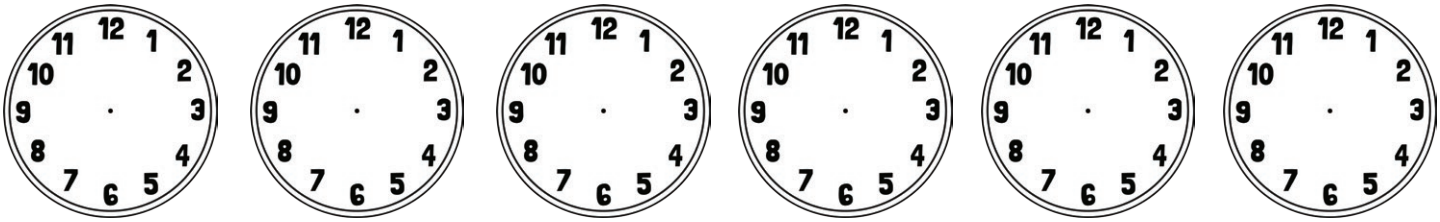

quarter to 8 | 10 o'clock | half past 6 | 25 to 1 | half past 7 | quarter past 8

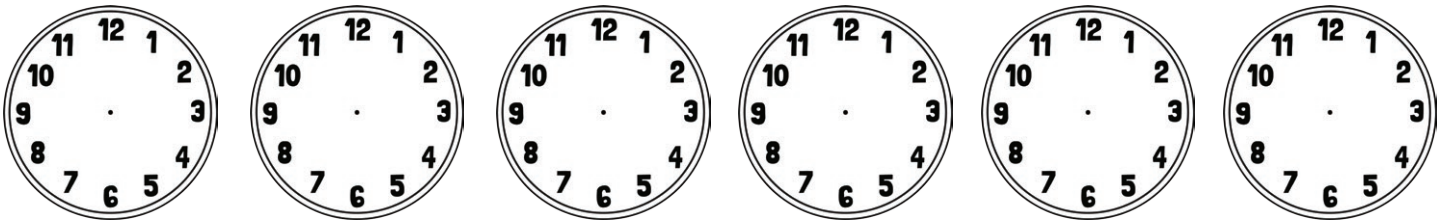

20 to 10 | 20 past 12 | 25 past 11 | 10 to 4 | half past 6 | 2 o'clock

# Tell the Time: Writing the Time
# **Answers**

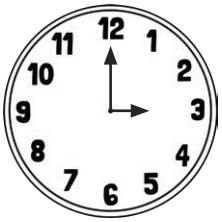
3 o'clock

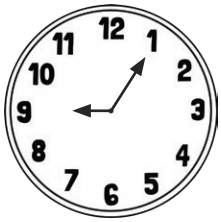
5 past 9

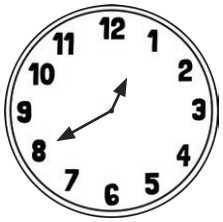
20 to 1

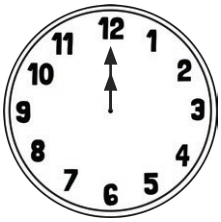
12 o'clock

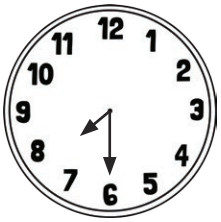
half past 7

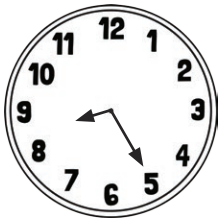
25 past 8

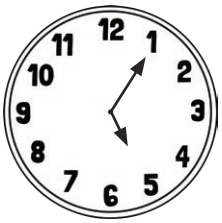
5 past 5

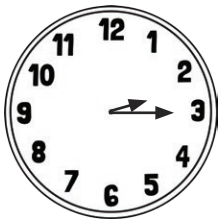
quarter past 2

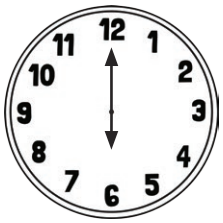
6 o'clock

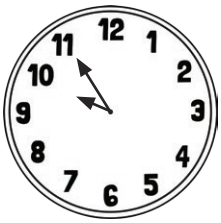
5 to 10

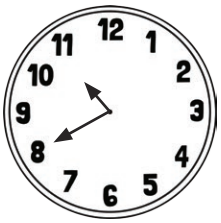
20 to 11

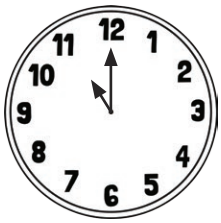
11 o'clock

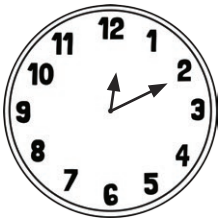
10 past 12

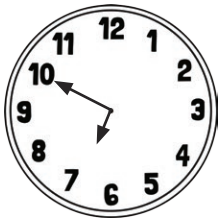
10 to 7

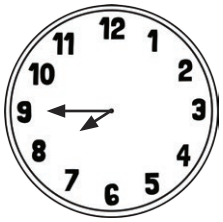
quarter to 8

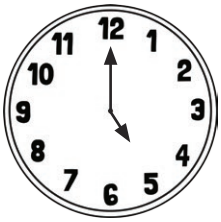
5 o'clock

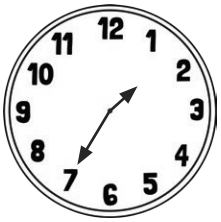
25 to 2

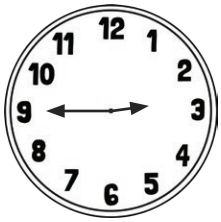
quarter to 3

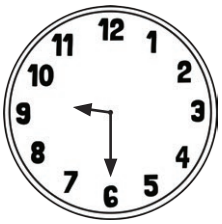
half past 9

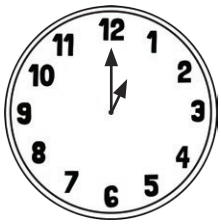
1 o'clock

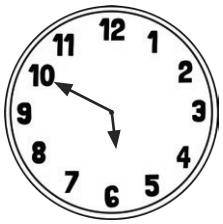
10 to 6

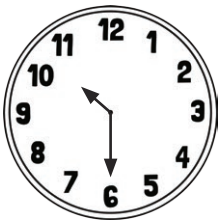
half past 10

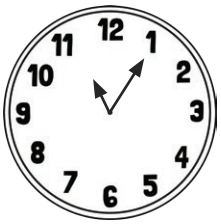
5 past 11

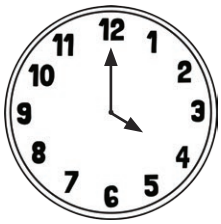
4 o'clock

# Tell the Time: Drawing the Time
# **Answers**

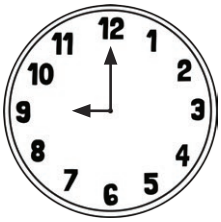
9 o'clock

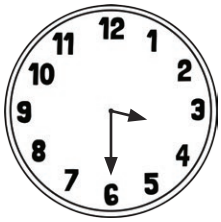
half past 3

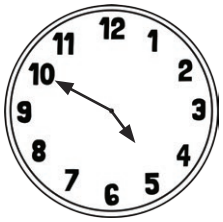
10 to 5

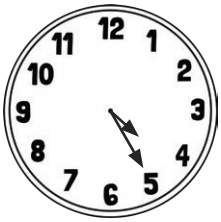
25 past 4

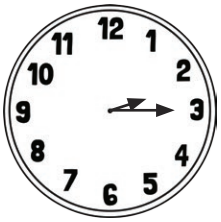
quarter past 2

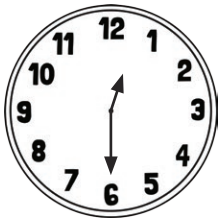
half past 12

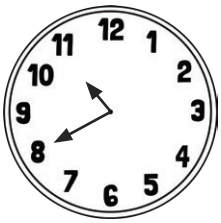
20 to 11

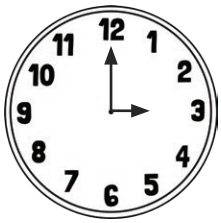
3 o'clock

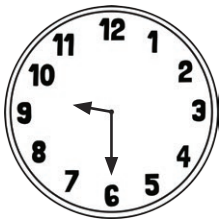
half past 9

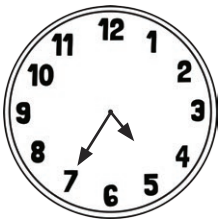
25 to 5

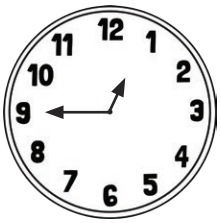
quarter to 1

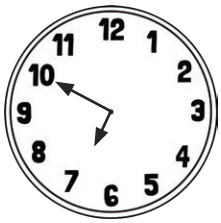
10 to 7

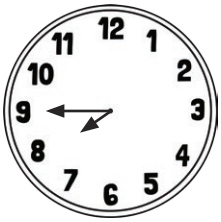
quarter to 8

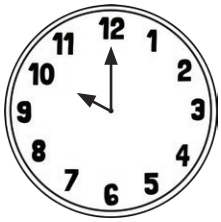
10 o'clock

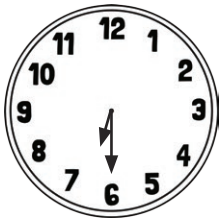
half past 6

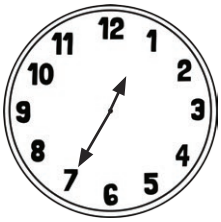
25 to 1

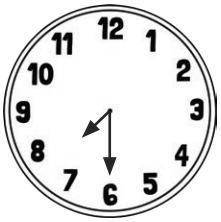
half past 7

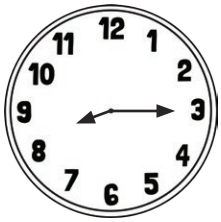
quarter past 8

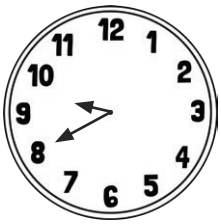
20 to 10

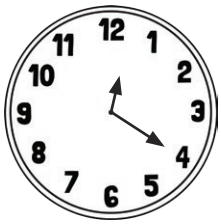
20 past 12

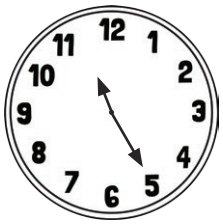
25 past 11

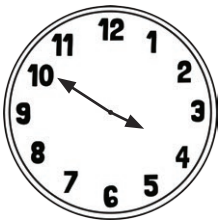
10 to 4

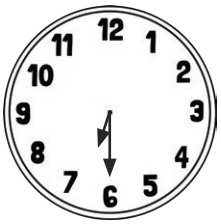
half past 6

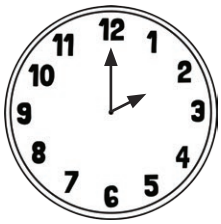
2 o'clock

# Tell the Time with Roman Numerals: Writing the Time

Write the time shown on each clock.

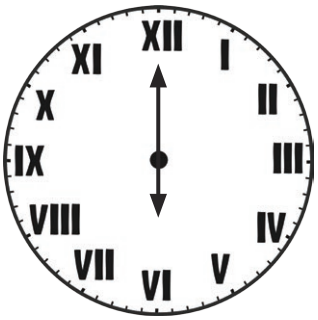

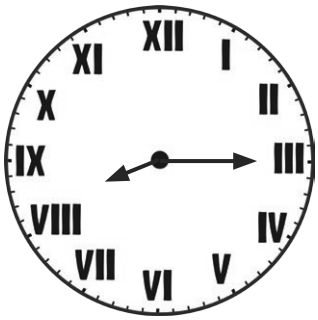

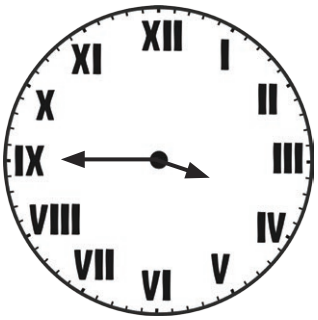

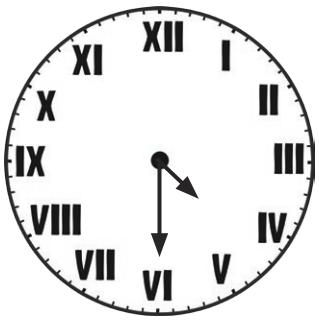

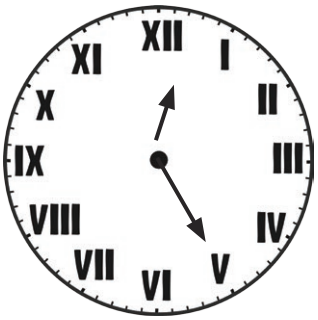

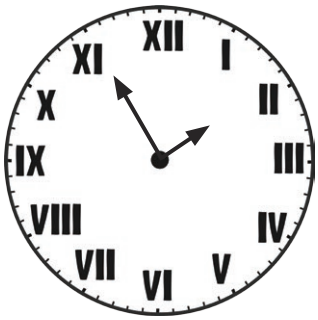

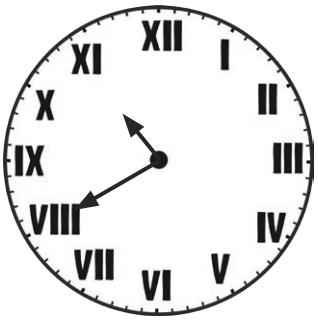

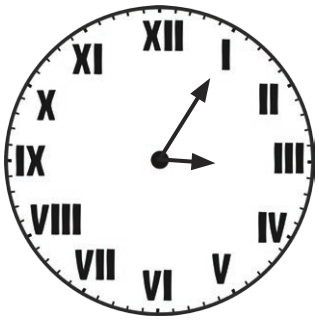

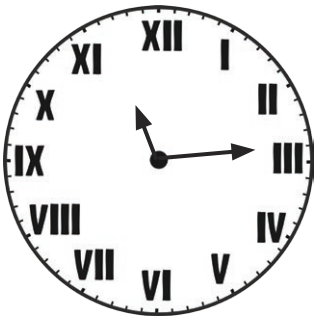

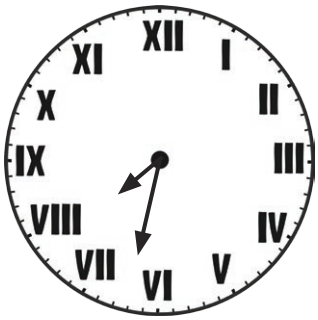

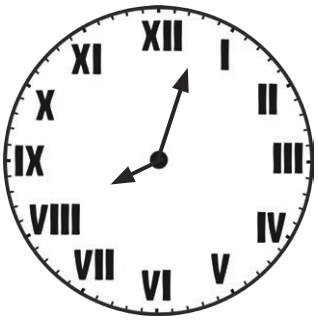

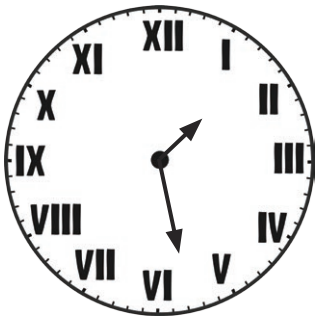

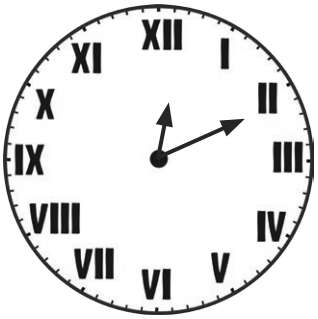
XII I II III IV V VI VII VIII IX X XI

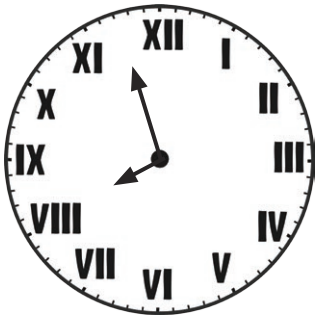
XII I II III IV V VI VII VIII IX X XI

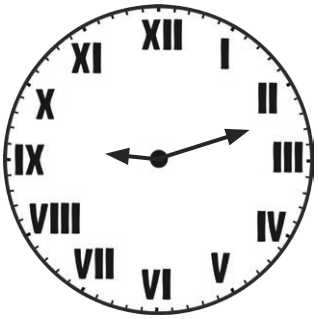
XII I II III IV V VI VII VIII IX X XI

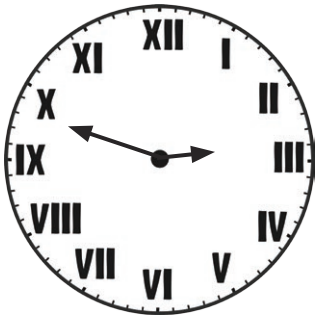
XII I II III IV V VI VII VIII IX X XI

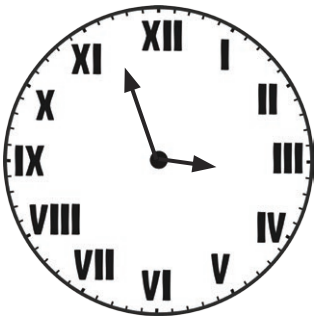
XII I II III IV V VI VII VIII IX X XI

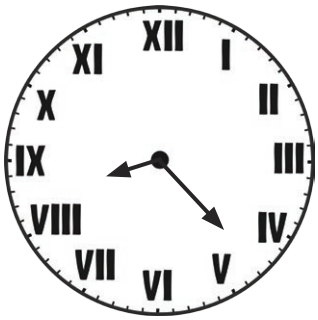
XII I II III IV V VI VII VIII IX X XI

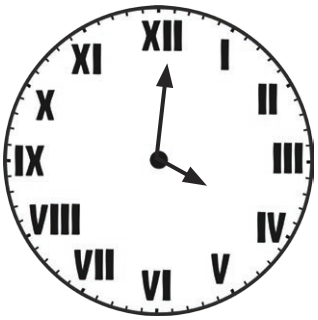
XII I II III IV V VI VII VIII IX X XI

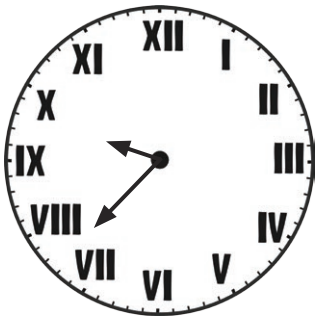
XII I II III IV V VI VII VIII IX X XI

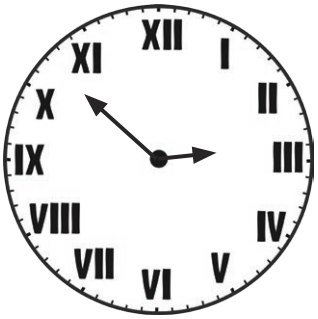
XII I II III IV V VI VII VIII IX X XI

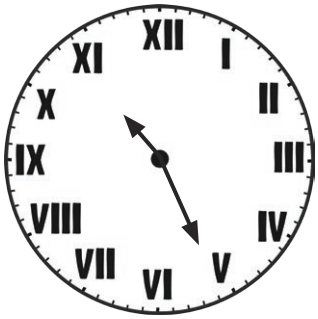
XII I II III IV V VI VII VIII IX X XI

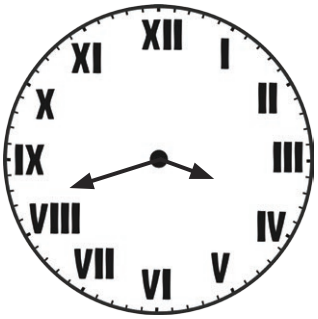
XII I II III IV V VI VII VIII IX X XI

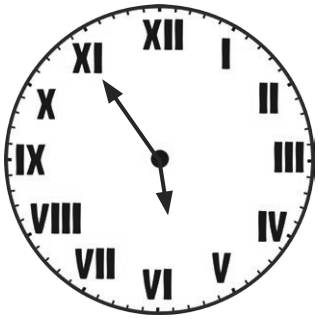
XII I II III IV V VI VII VIII IX X XI

# Tell the Time with Roman Numerals: Drawing the Time

Draw the time on each clock.

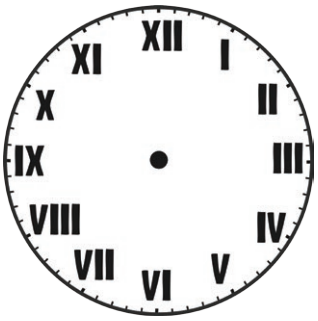

7 o'clock

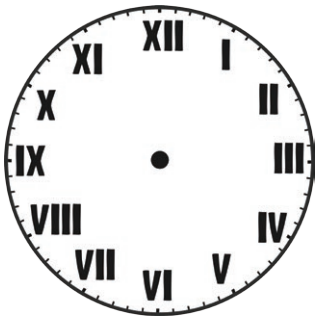

half past 8

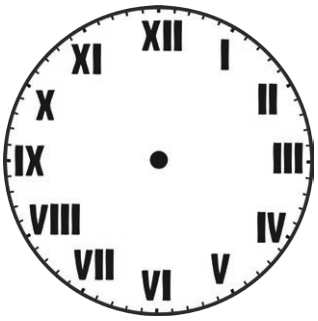

quarter to 12

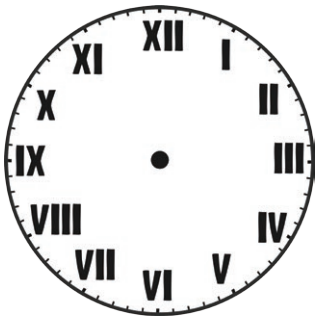

quarter past 2

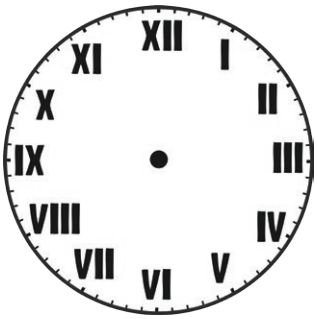

4:20

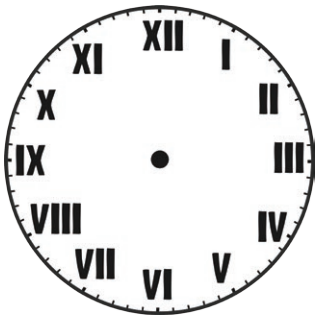

6:40

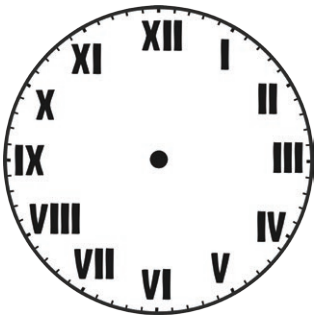

11:55

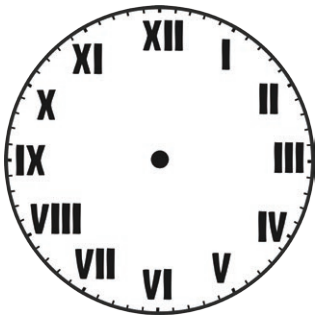

3:05

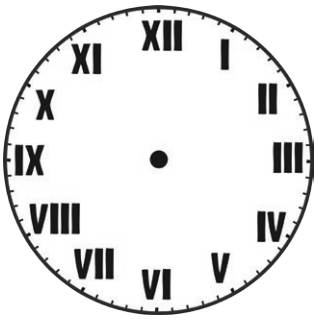

5:12

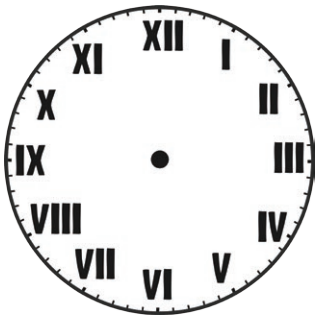

10:41

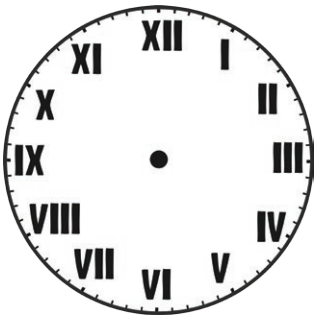

2:27

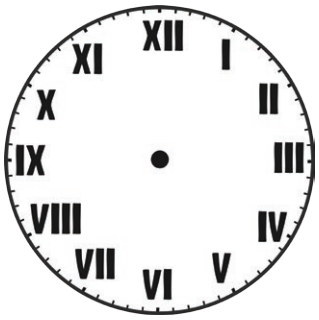

7:11

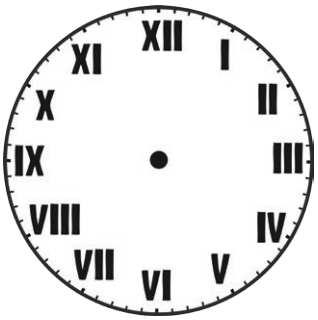

9:56

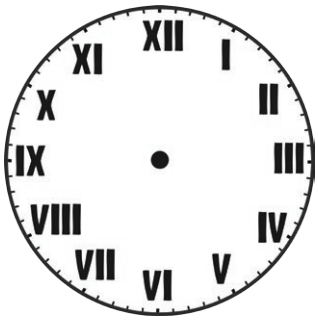

6:03

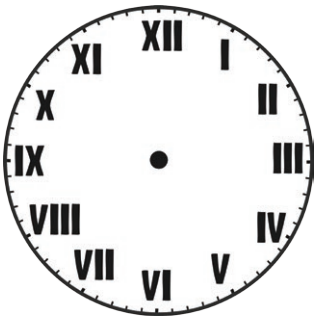

10:59

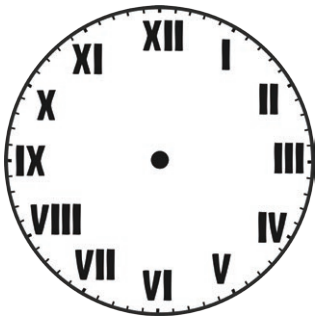

3:21

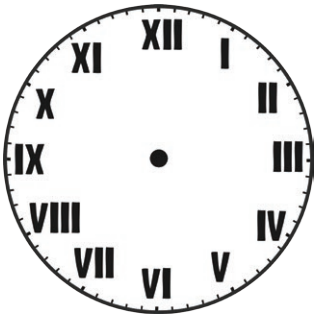

12:37

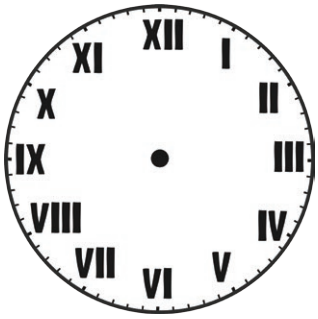

8:52

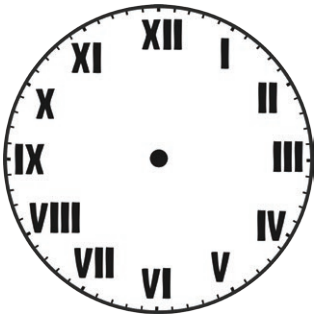

2:19

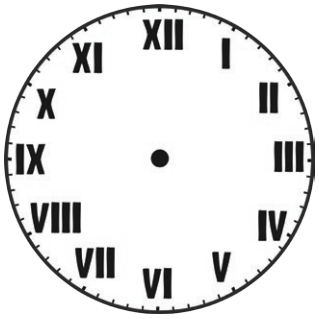

1:32

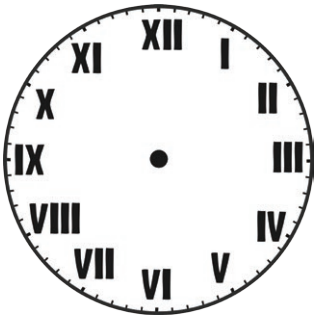

12:16

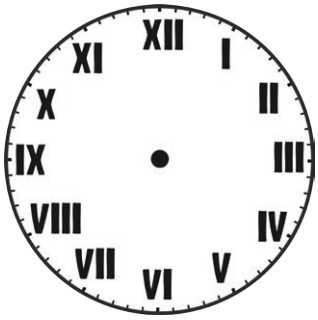

11:02

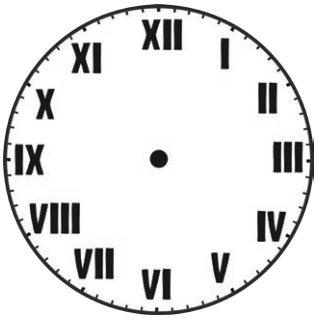

4:49

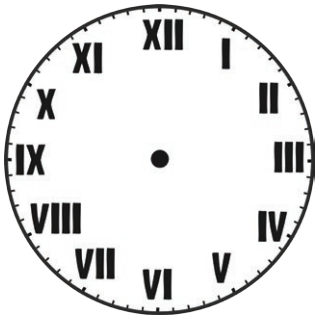

9:24

# Tell the Time with Roman Numerals: Writing the Time Answers

Answers can be written in any correct format.

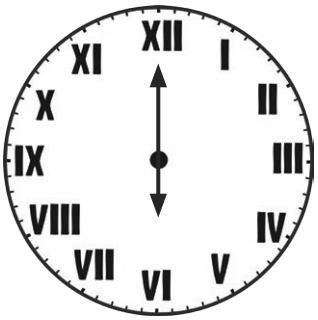

6 o'clock

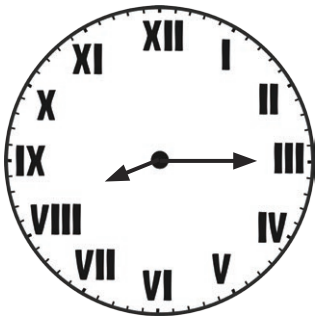

quarter past 8

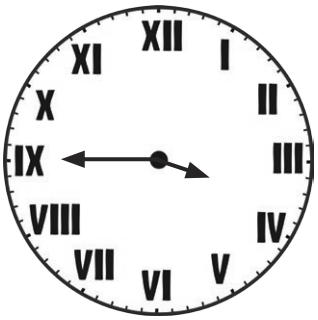

quarter to 3

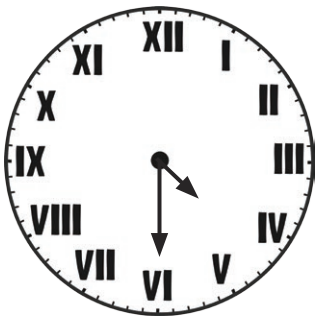

half past 4

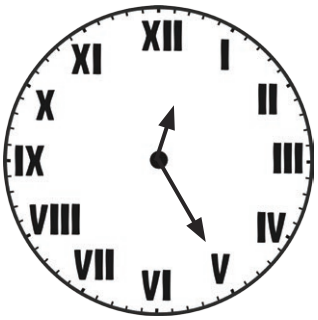

12:25

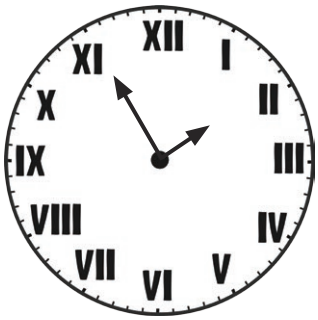

1:55

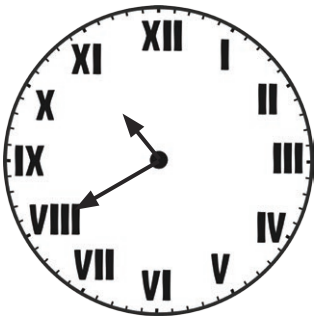

10:40

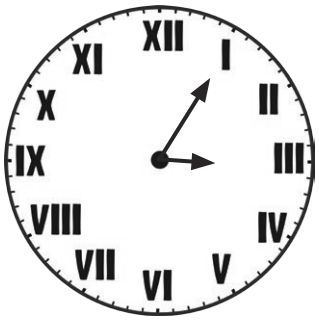

3:05

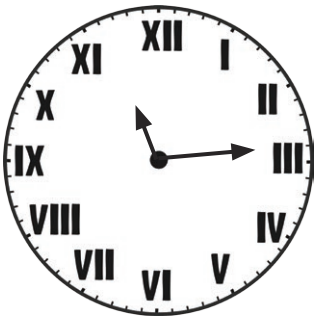

11:14

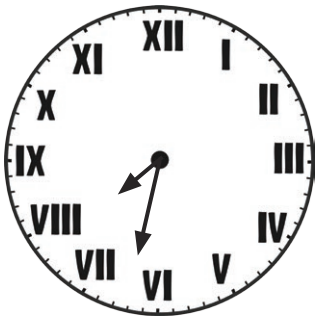

7:32

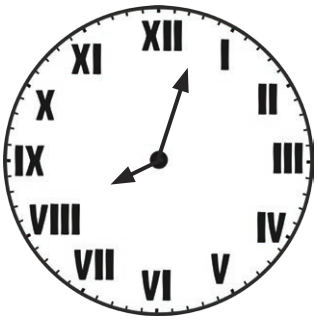

8:03

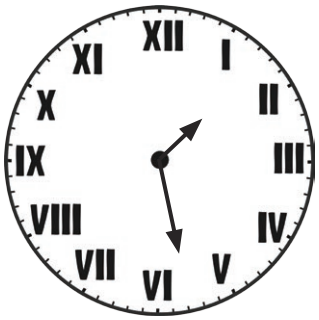

1:28

# Tell the Time with Roman Numerals:
## Writing the Time Answers

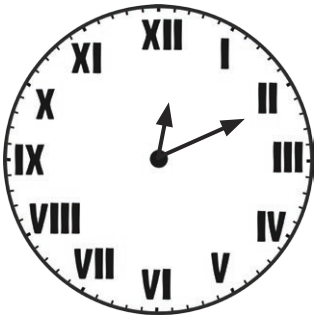
12:11

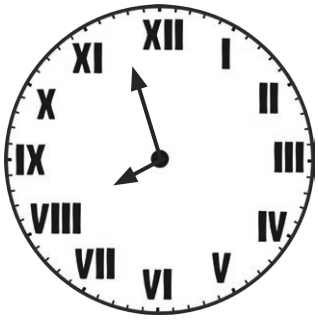
7:57

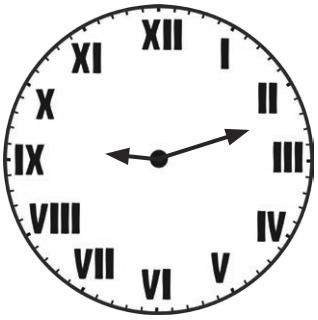
9:12

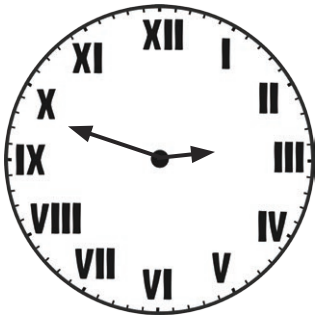
2:48

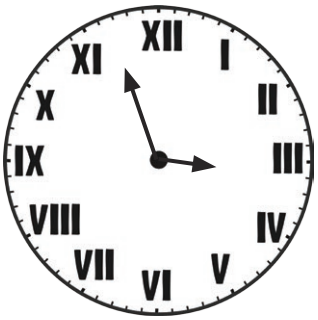
2:57

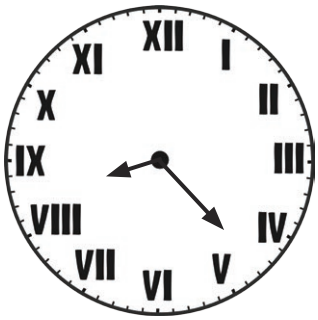
8:23

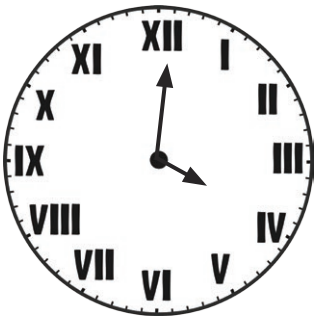
4:01

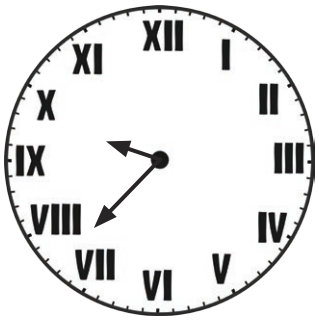
9:37

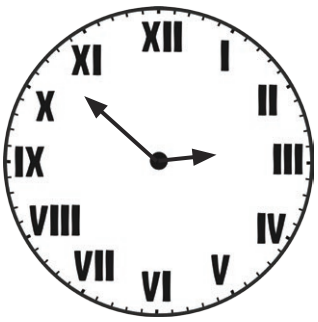
2:52

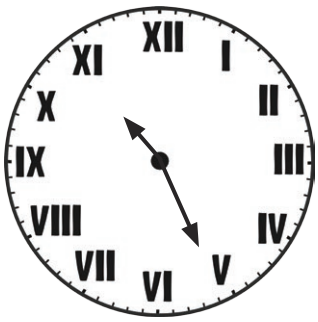
10:26

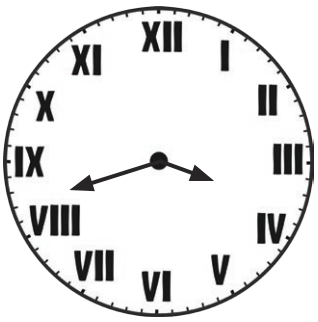
3:42

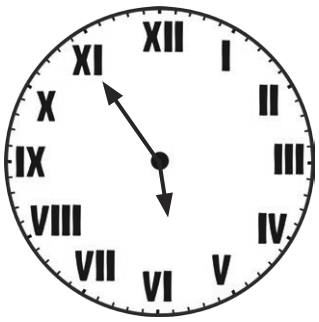
5:54

# Tell the Time with Roman Numerals: Drawing the Time Answers

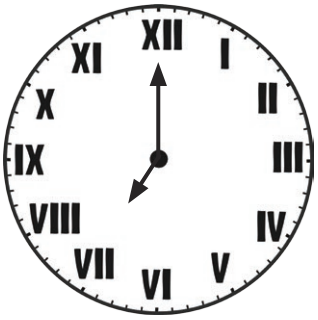


7 o'clock

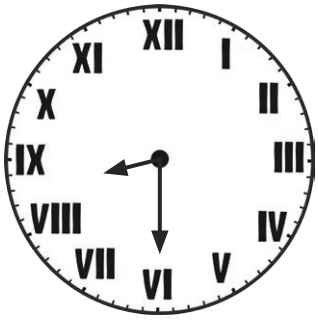


half past 8

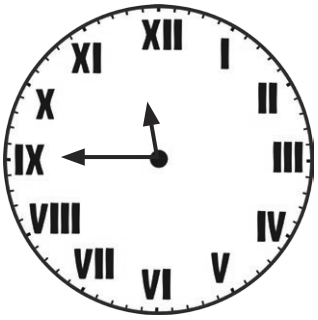


quarter to 12

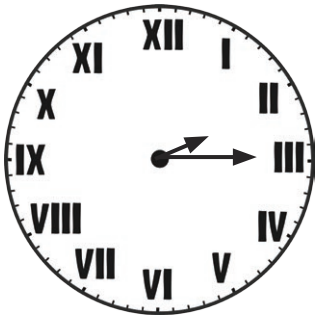


quarter past 2

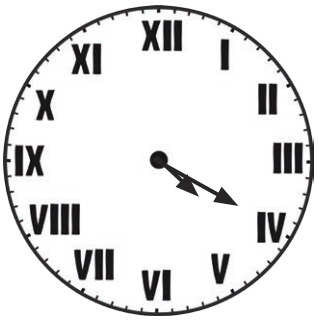


4:20

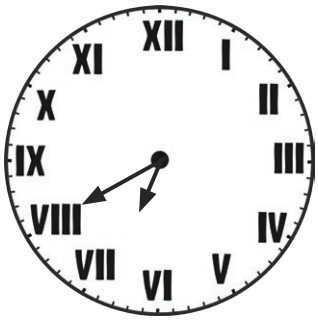


6:40

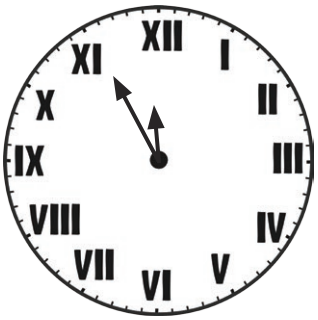


11:55

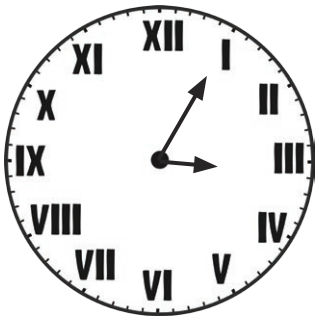


3:05

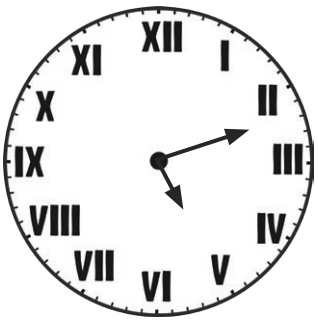


5:12

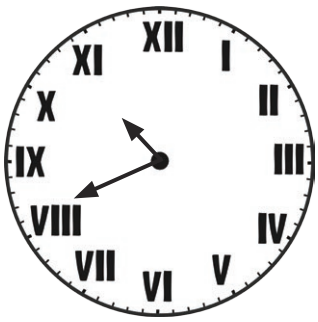


10:41

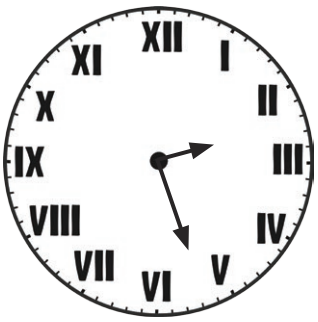


2:27

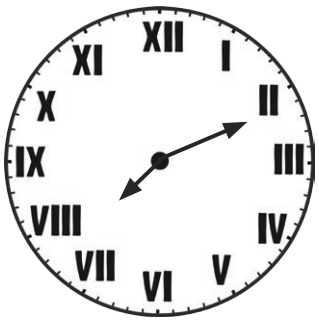


7:11

# Tell the Time with Roman Numerals: Drawing the Time Answers

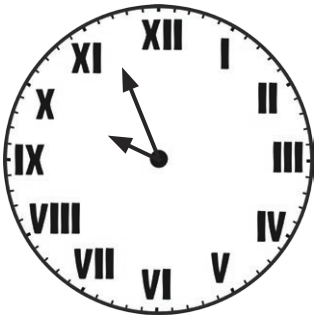


9:56

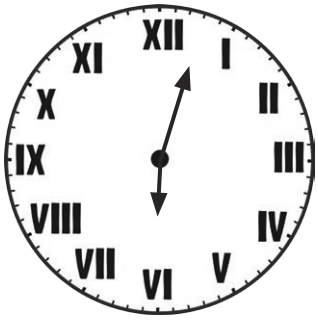


6:03

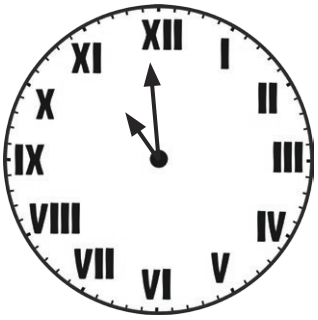


10:59

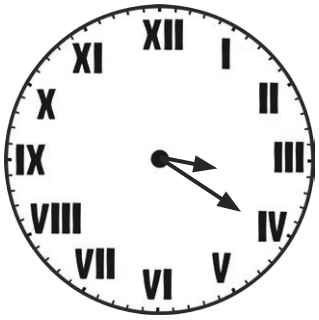


3:21

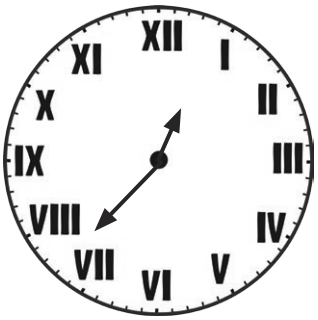


12:37

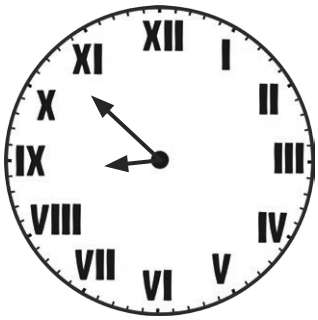


8:52

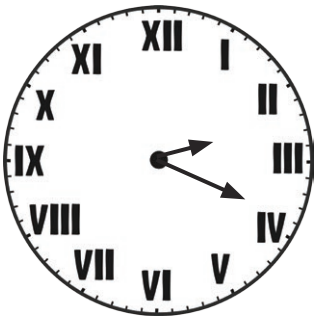


2:19

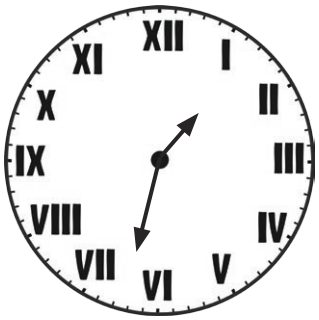


1:32

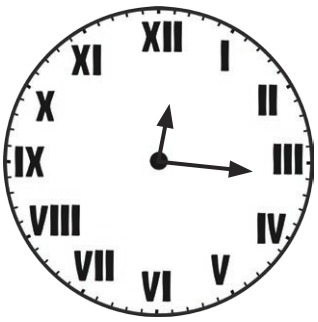


12:16

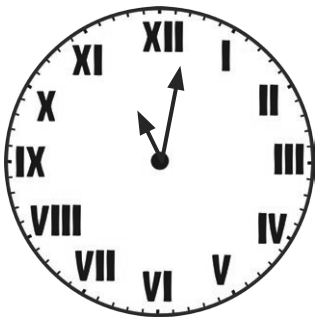


11:02

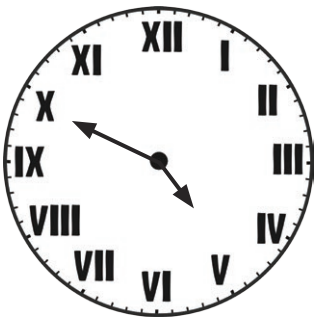


4:49

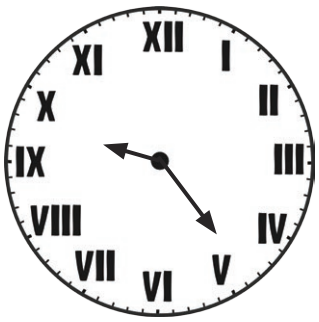


9:24

# Tell the Time in 24-Hour Format: Writing the Time

Write the time shown on each clock.

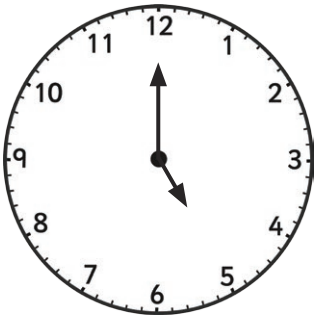

_____

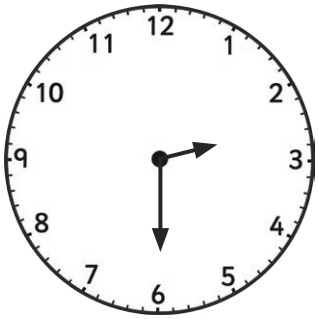

_____

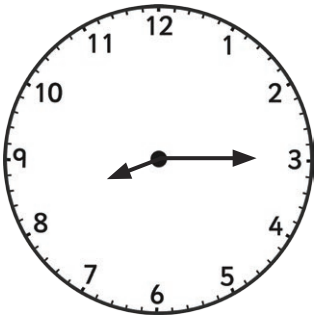

_____

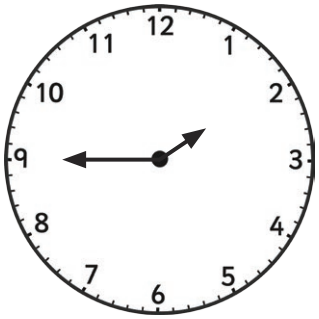

_____

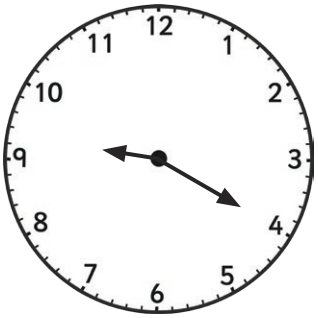

_____

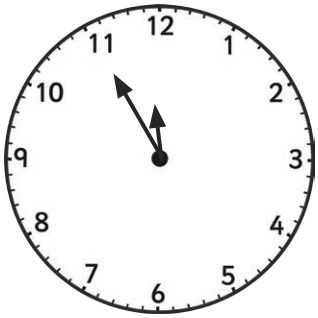

_____

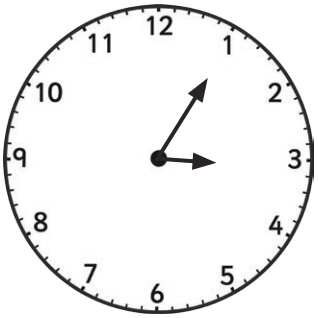

_____

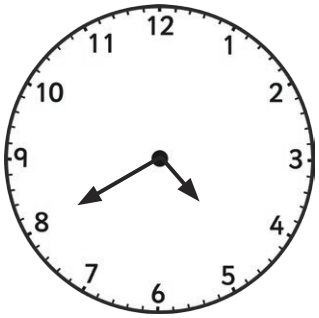

_____

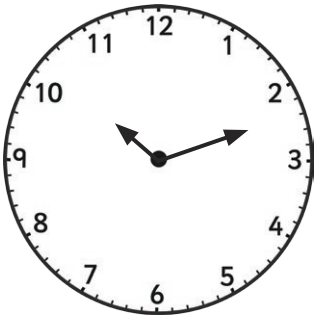

_____

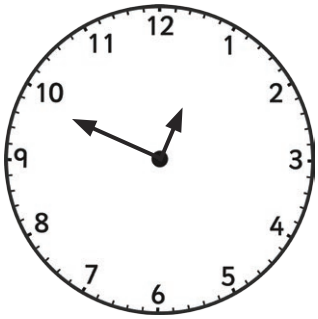

_____

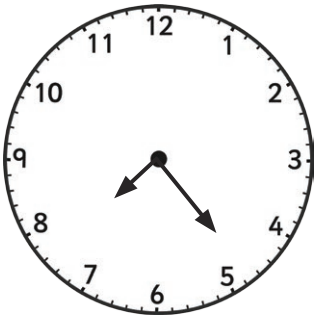

_____

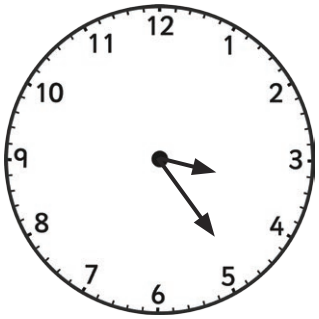

_____

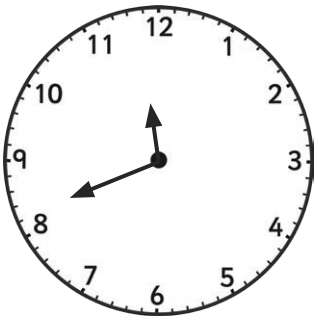

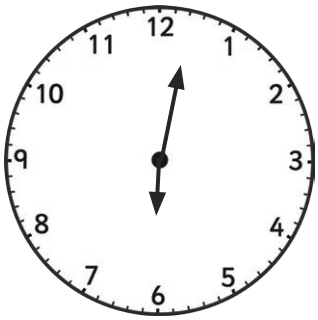

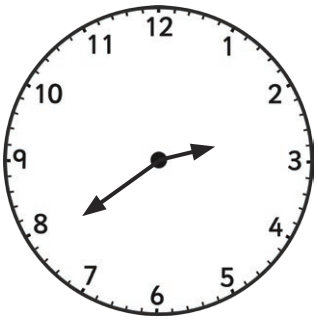

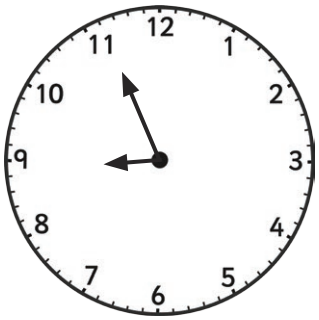

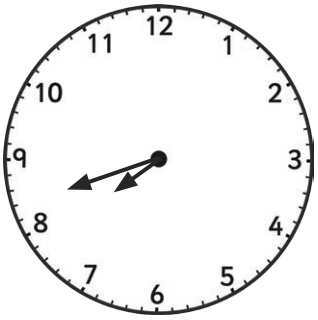

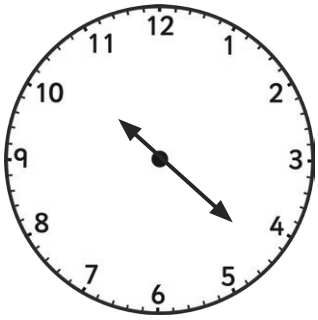

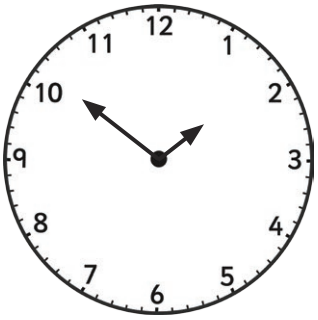

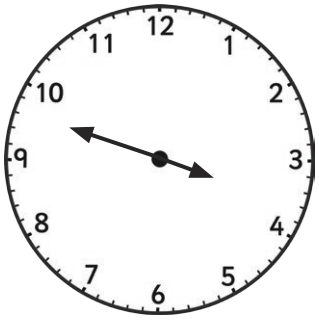

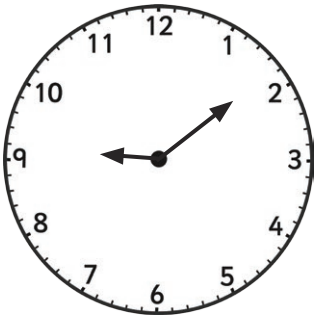

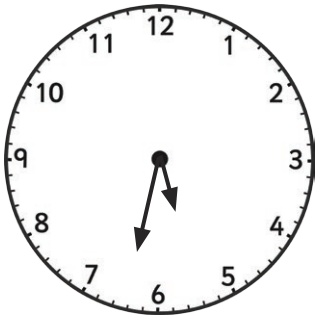

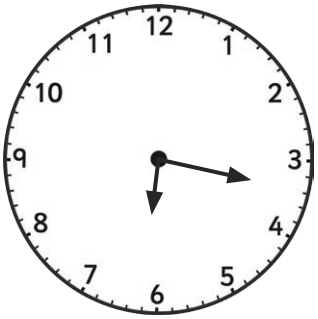

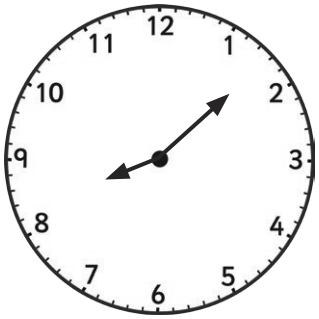

# Tell the Time in 24-Hour Format: Drawing the Time

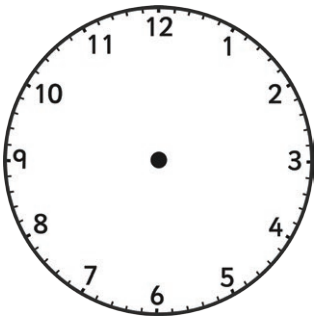

Draw the time on each clock.

15:00

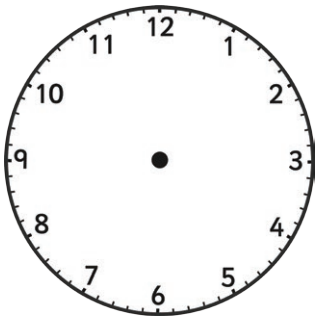

18:30

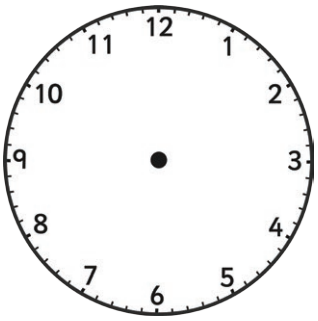

23:15

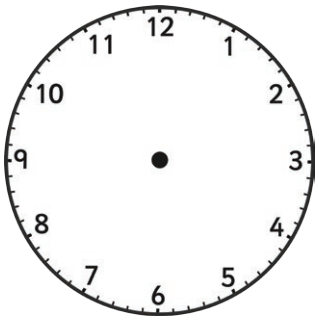

13:45

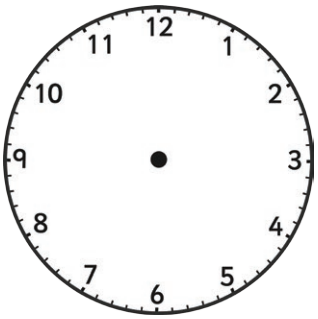

12:18

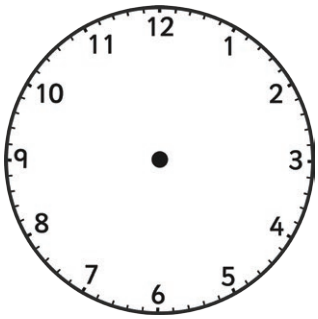

17:21

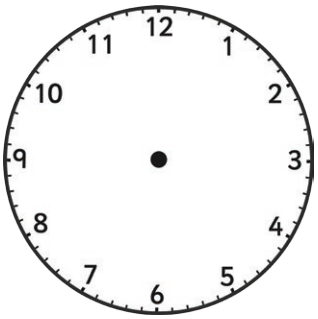

20:43

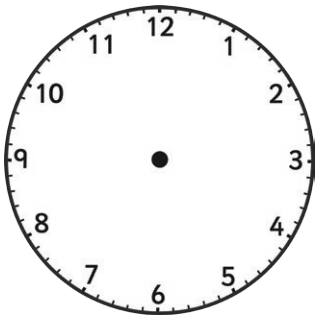

23:56

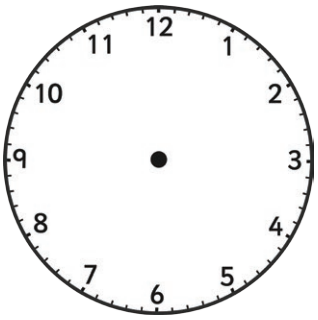

12:43

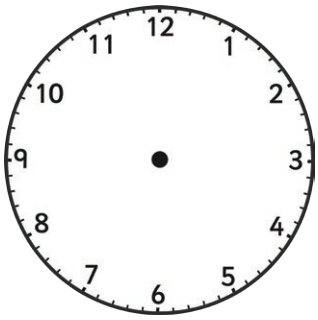

17:44

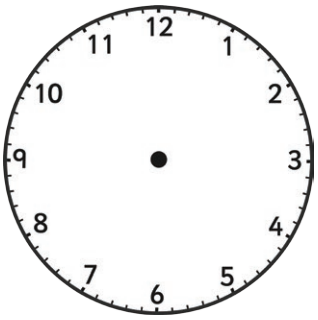

22:29

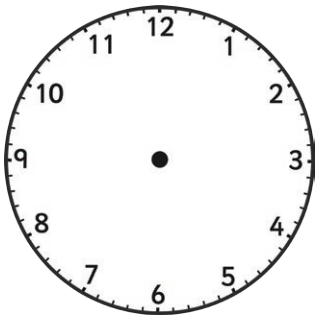

14:47

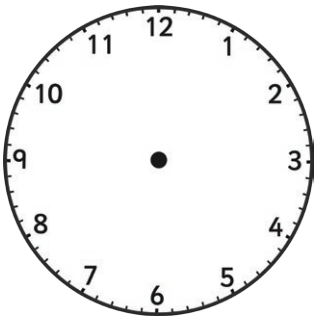

21:37

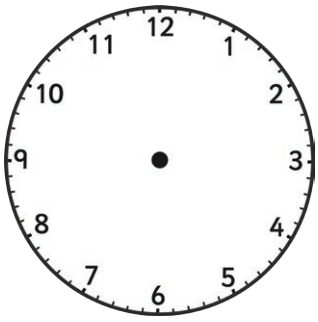

19:22

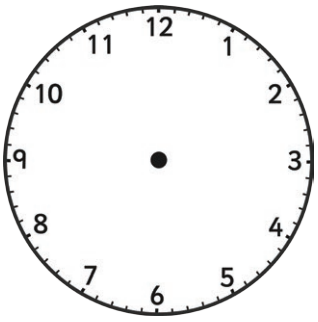

15:06

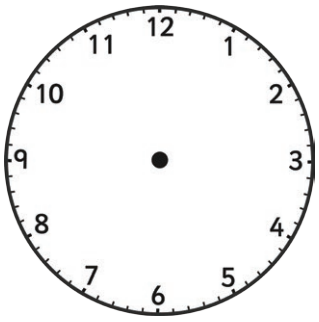

18:31

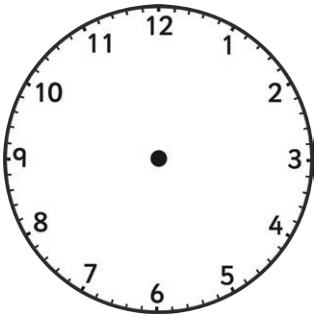

13:13

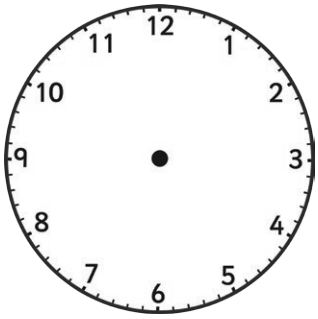

15:24

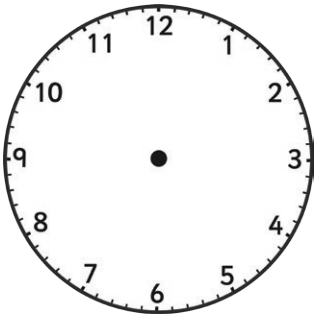

21:17

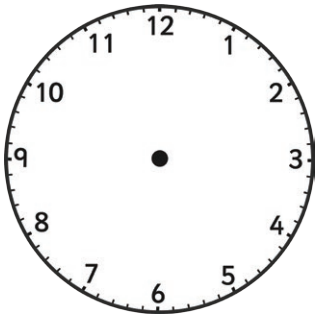

16:23

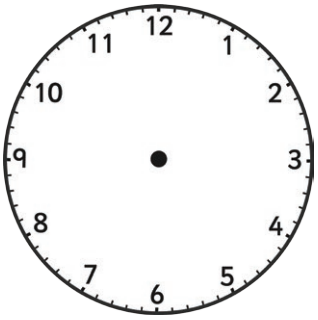

22:36

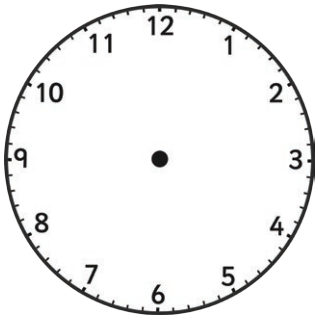

19:51

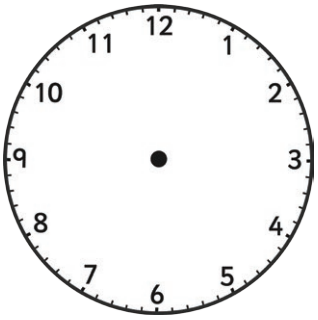

23:04

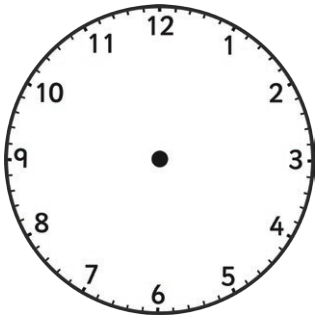

15:51

# Tell the Time in 24-Hour Format: Writing the Time Answers

Answers can be written in any correct format.

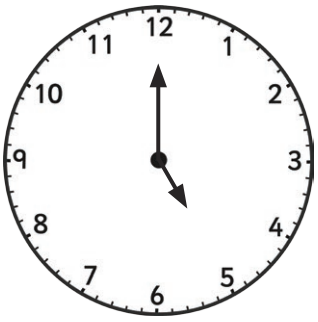

17:00

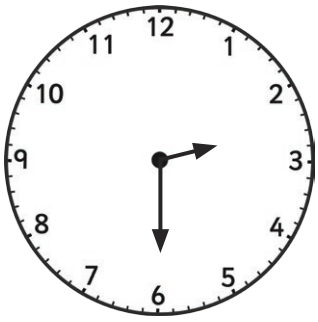

14:30

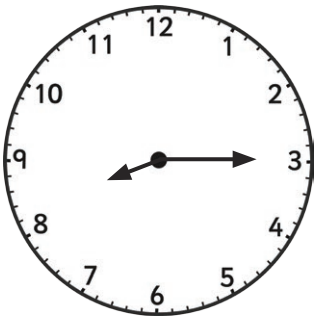

20:15

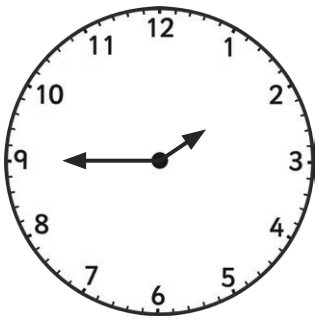

13:45

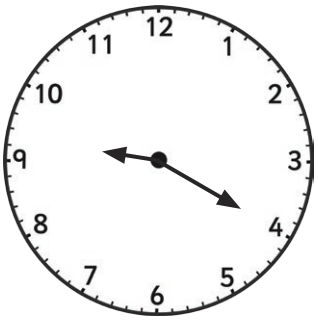

21:20

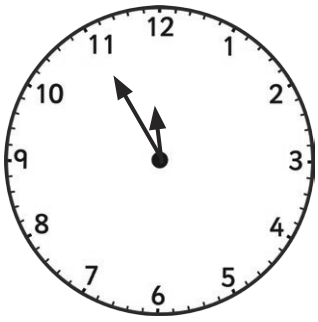

23:55

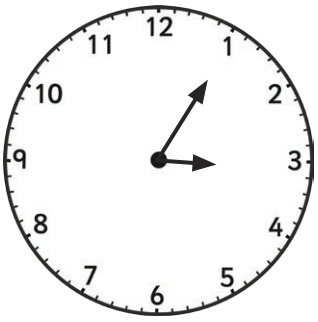

15:05

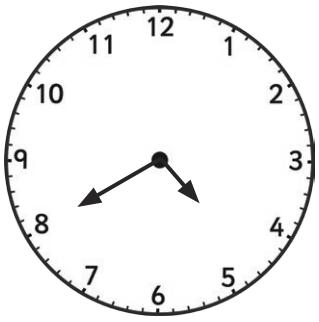

16:40

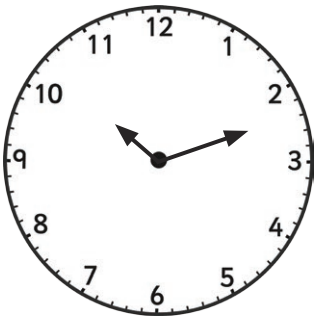

22:12

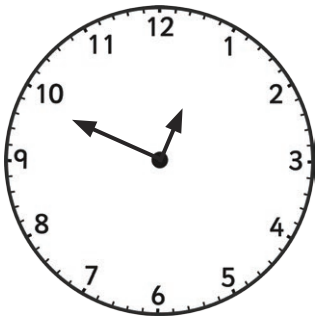

12:49

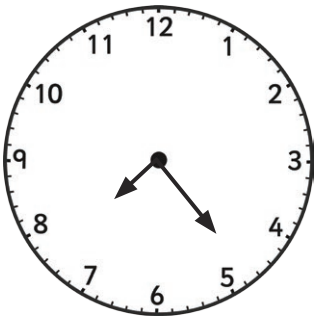

19:24

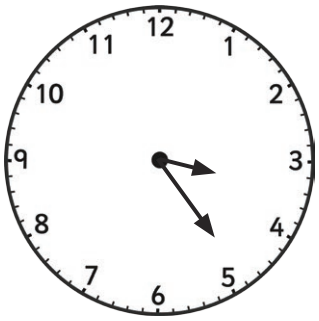

15:24

# Tell the Time in 24-Hour Format:
## Writing the Time Answers

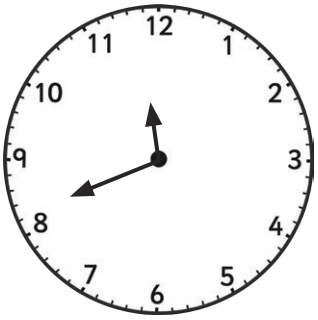

23:41

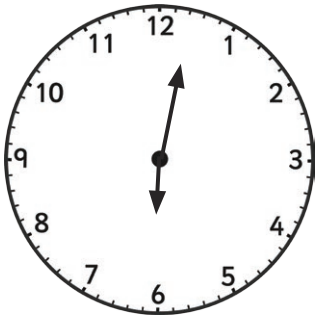

18:02

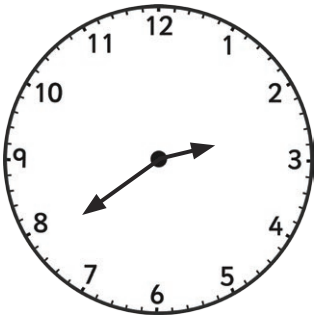

14:39

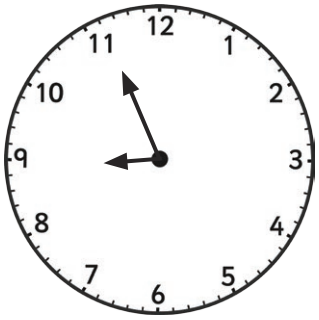

20:56

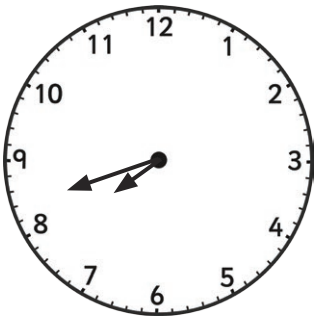

19:42

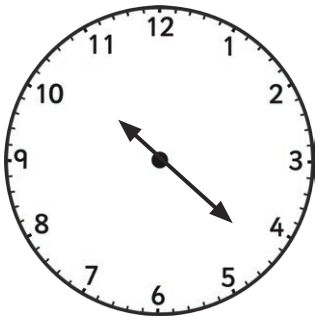

22:22

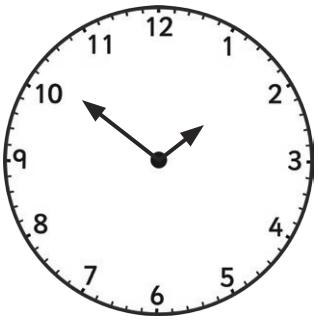

13:51

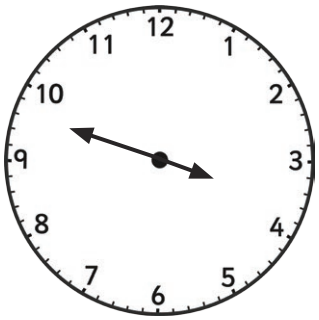

15:48

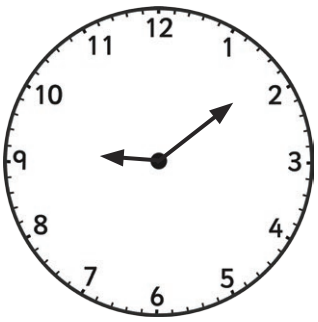

21:09

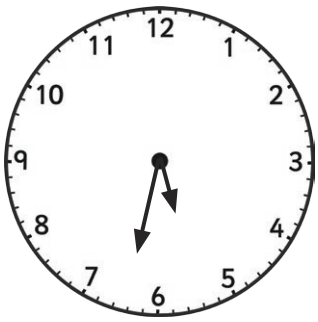

17:32

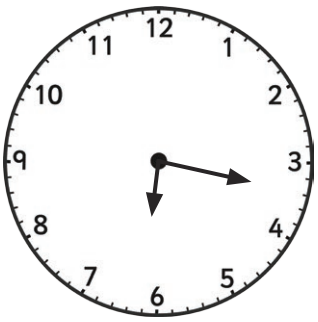

18:17

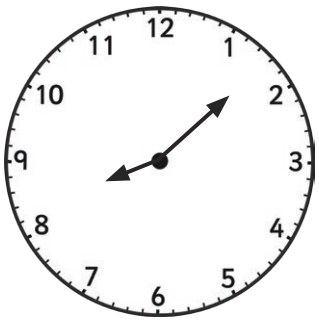

20:08

# Tell the Time in 24-Hour Format: Drawing the Time Answers

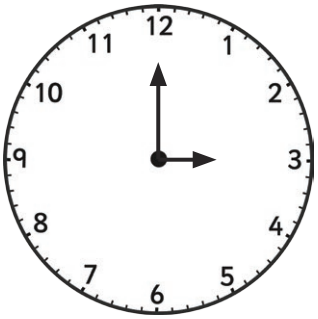
15:00

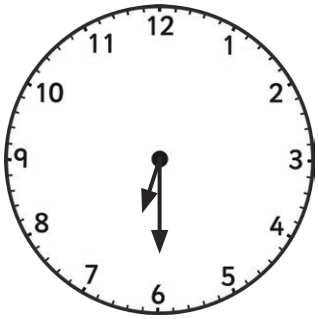
18:30

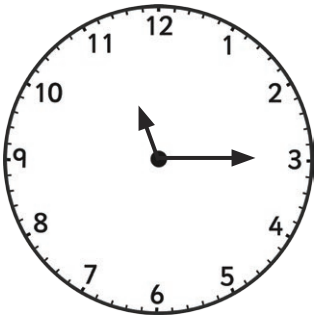
23:15

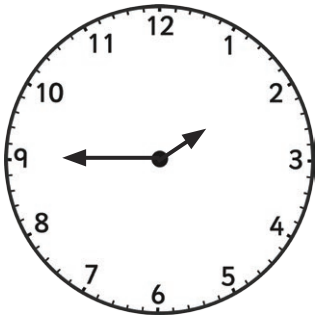
13:45

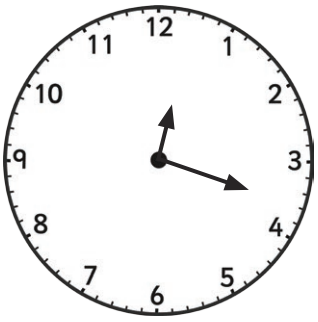
12:18

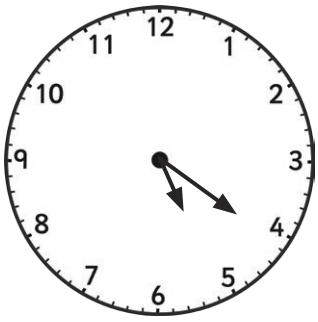
17:21

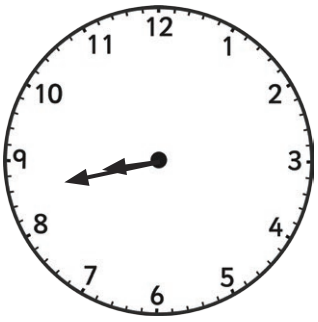
20:43

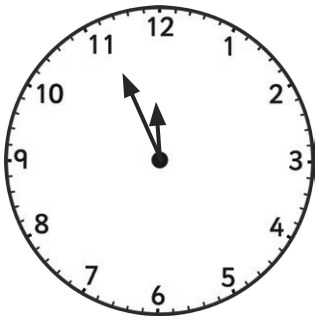
23:56

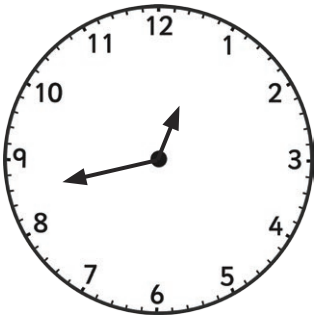
12:43

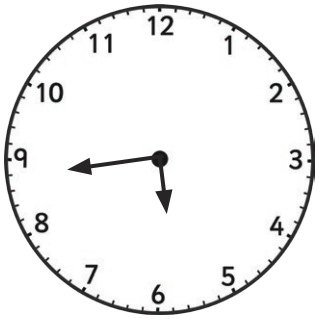
17:44

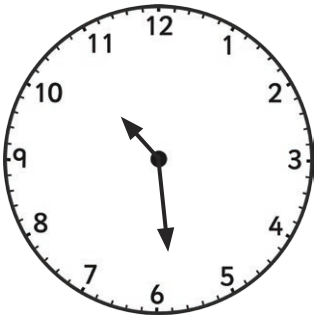
22:29

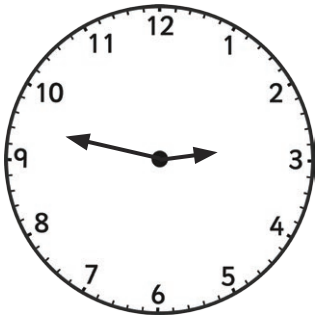
14:47

# Tell the Time in 24-Hour Format: Drawing the Time Answers

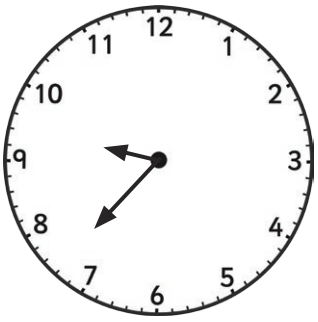

21:37

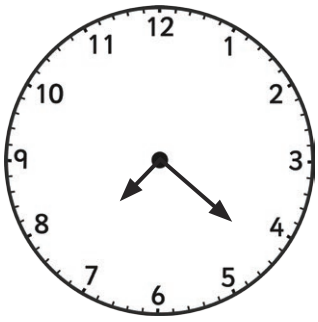

19:22

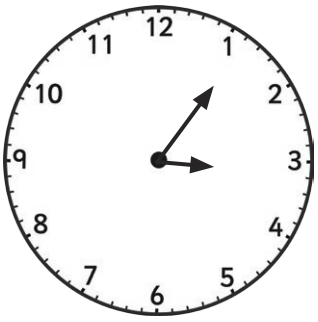

15:06

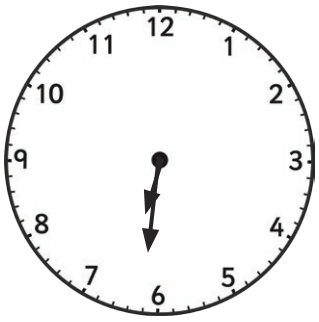

18:31

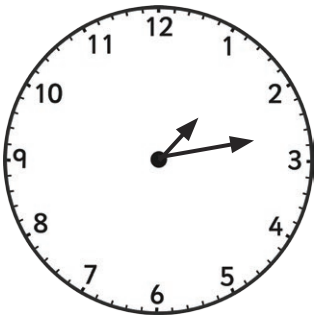

13:13

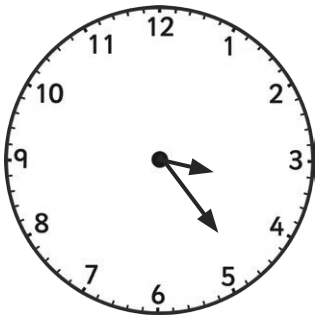

15:24

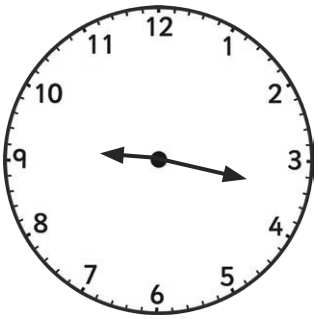

21:17

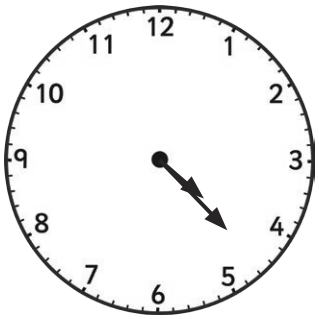

16:23

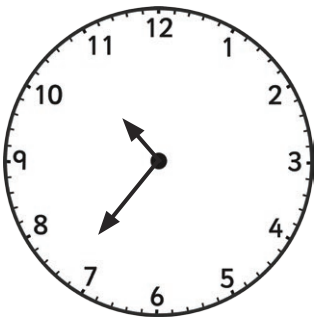

22:36

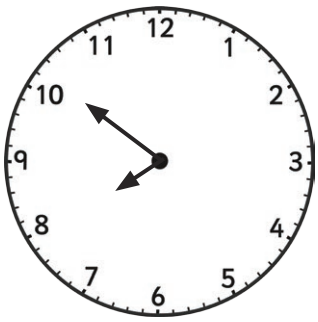

19:51

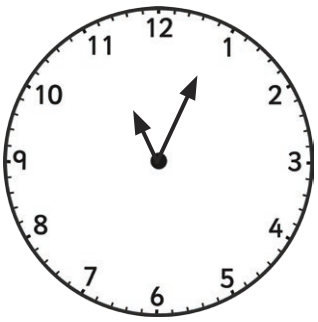

23:04

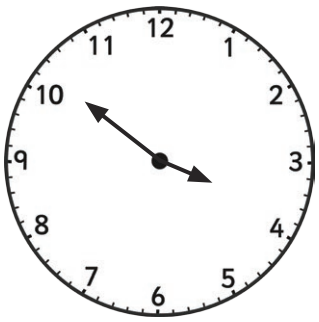

15:51

# Read, Write and Compare the Time: 12-Hour and 24-Hour

Read the time on these analogue clocks. Write each time in 12-hour and 24-hour formats.

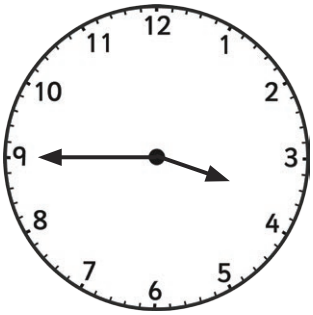

In the morning

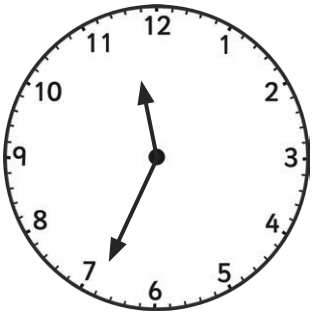

In the evening

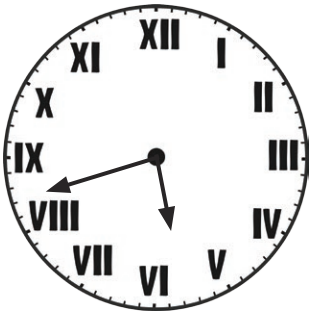

In the afternoon

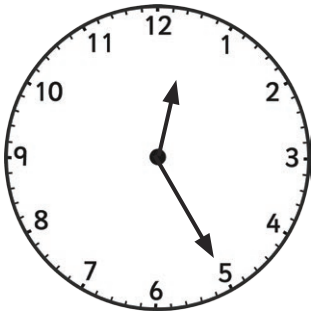

In the early morning

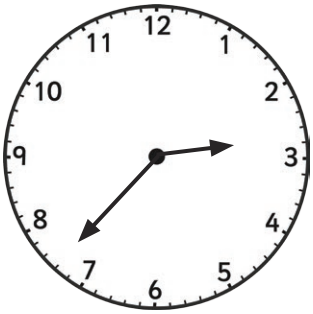

In the afternoon

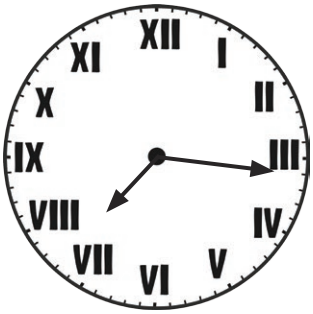

In the morning

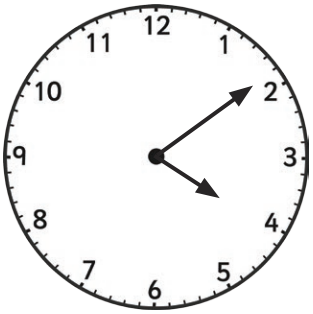

In the morning

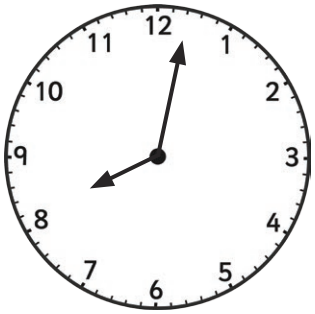

In the evening

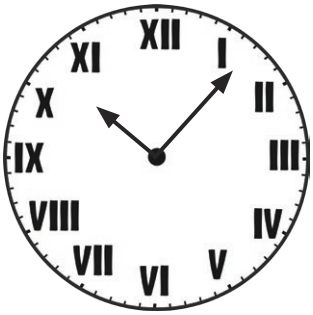

In the morning

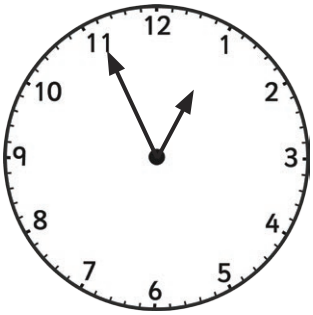

In the afternoon

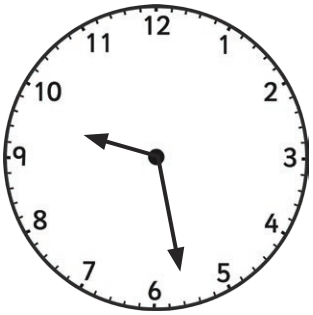

In the evening

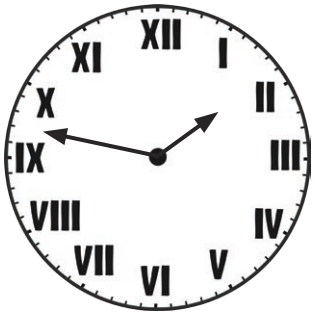

In the afternoon

# Read, Write and Compare the Time:
## Match Analogue to Digital

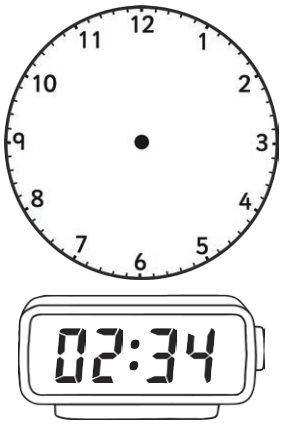

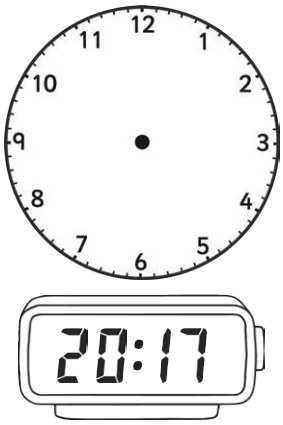

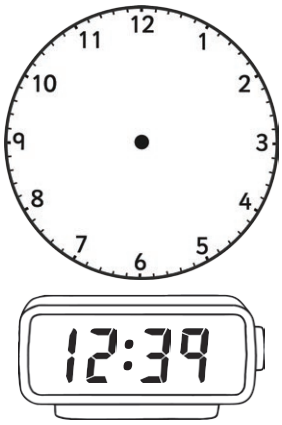

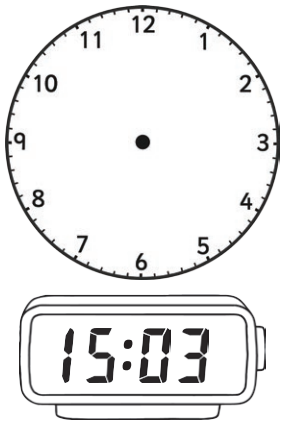

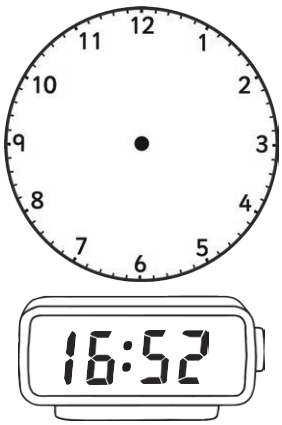

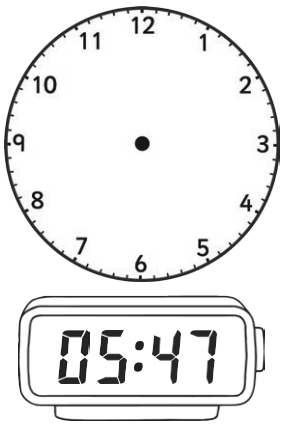

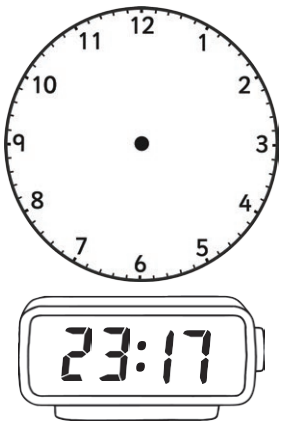

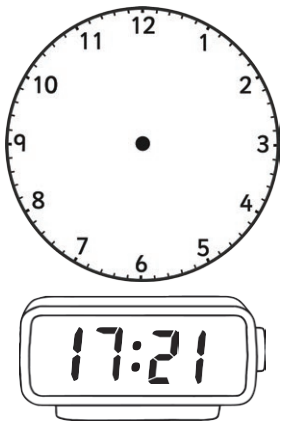

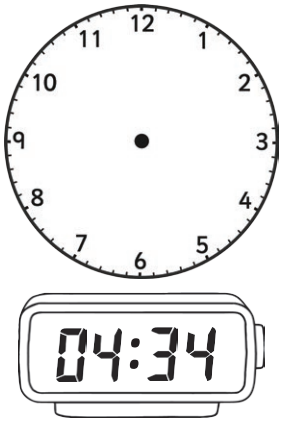

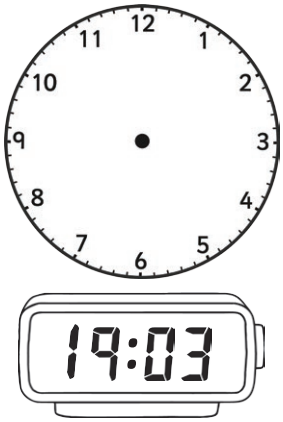

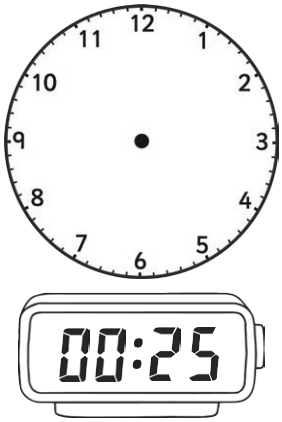

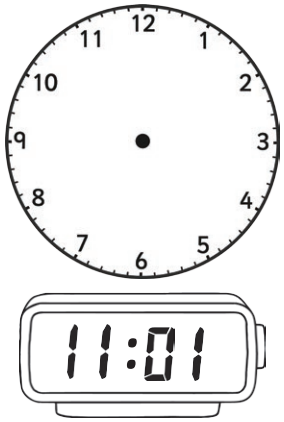

Draw the time on each clock to match the digital time.

# Compare the Time: Which Is Earlier?

For each pair of clocks, ring the earlier time.

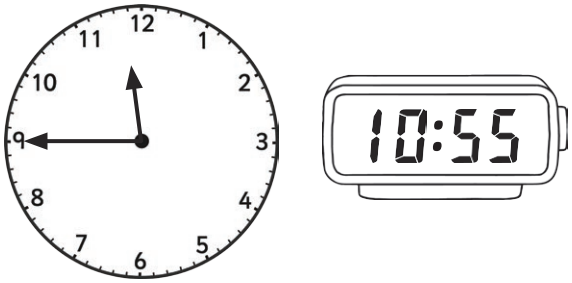


(morning)

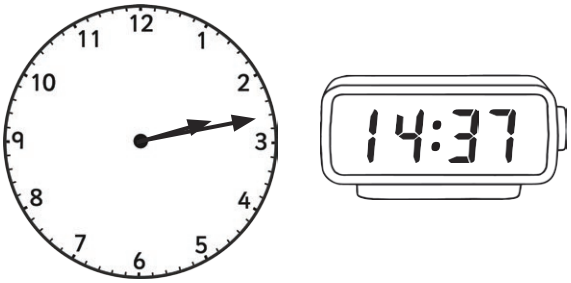


(afternoon)

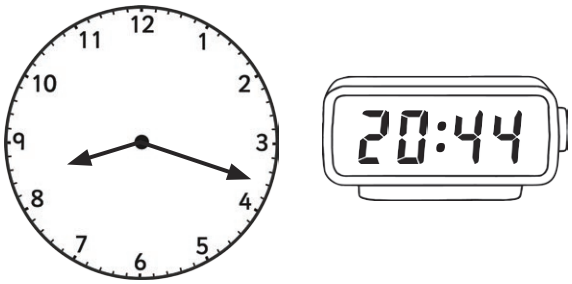


(evening)

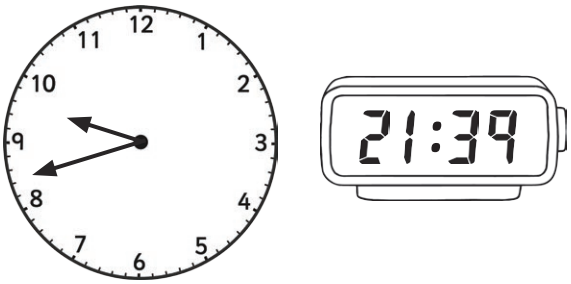


(evening)

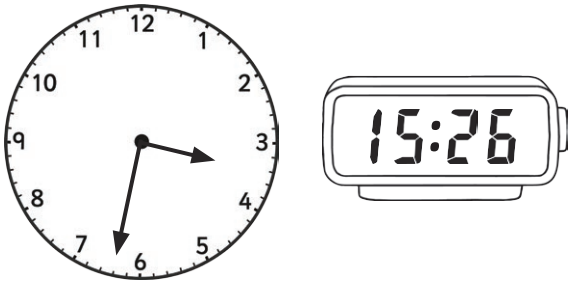


(afternoon)

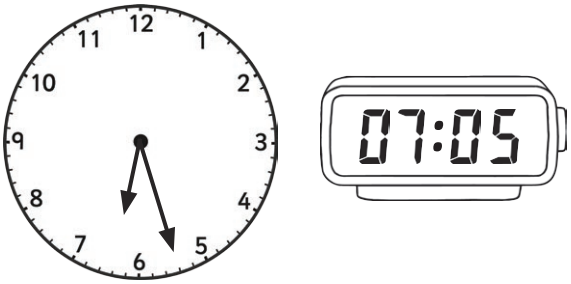


(morning)

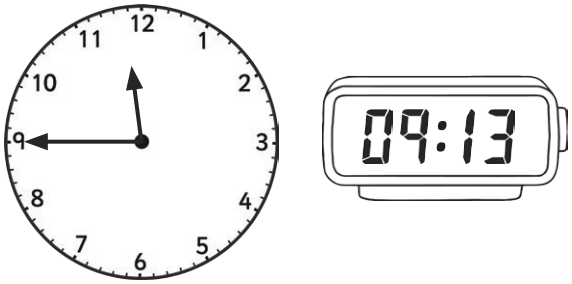


(morning)

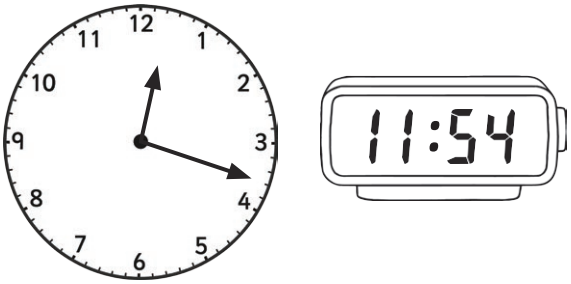


(afternoon)

# Read, Write and Compare the Time: 12-Hour and 24-Hour Answers

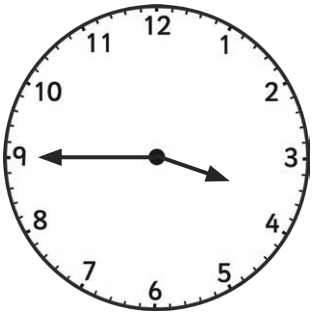

Read the time on these analogue clocks. Write each time in 12-hour and 24-hour formats.

In the morning
**3:45 a.m.**
**03:45**

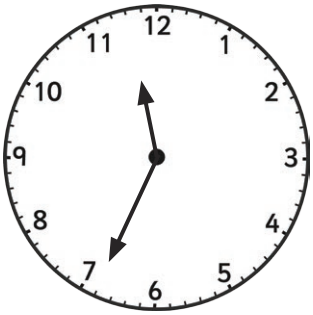

In the evening
**11:34 p.m.**
**23:34**

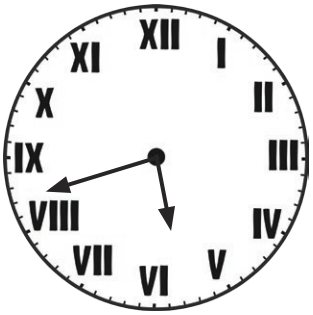

In the afternoon
**5:42 p.m.**
**17:42**

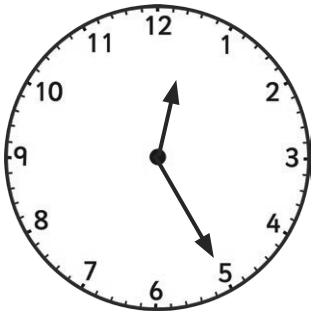

In the early morning
**12:25 a.m.**
**00:25**

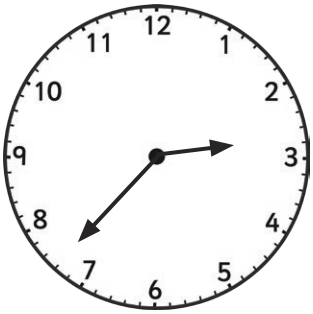

In the afternoon
**2:37 p.m.**
**14:37**

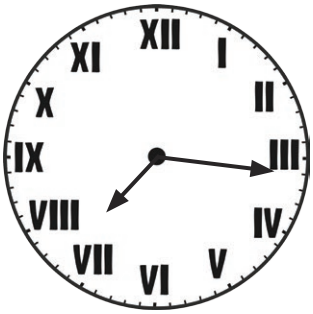

In the morning
**7:16 a.m.**
**07:16**

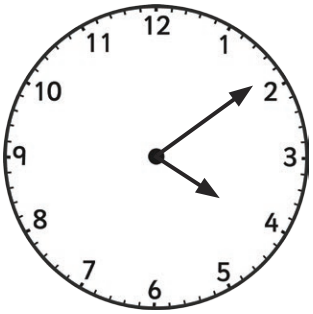

In the morning
**4:09 a.m.**
**04:09**

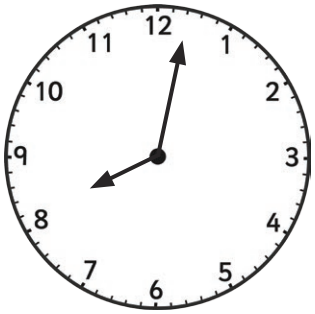

In the evening
**8:02 p.m.**
**20:02**

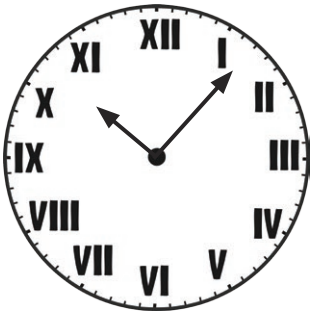

In the morning
**10:07 a.m.**
**10:07**

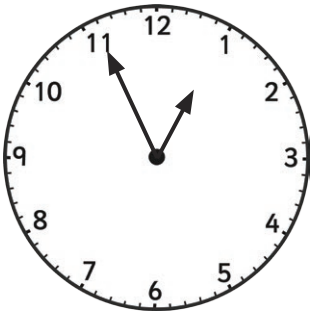

In the afternoon
**12:56 p.m.**
**12:56**

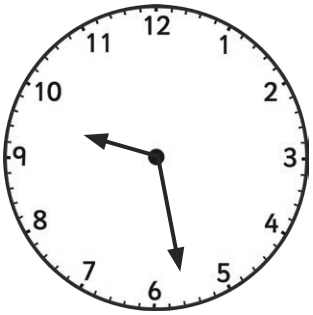

In the evening
**9:28 p.m.**
**21:28**

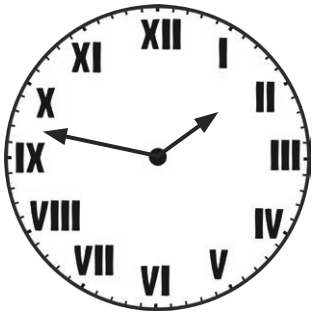

In the afternoon
**1:47 p.m.**
**13:47**

# Read, Write and Compare the Time: Match Analogue to Digital Answers

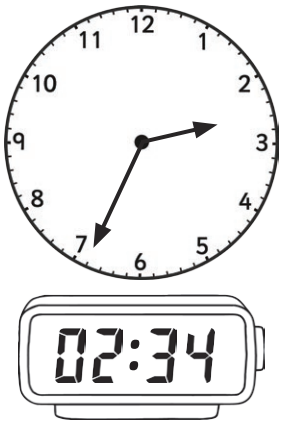

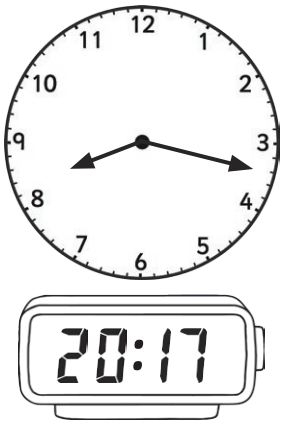

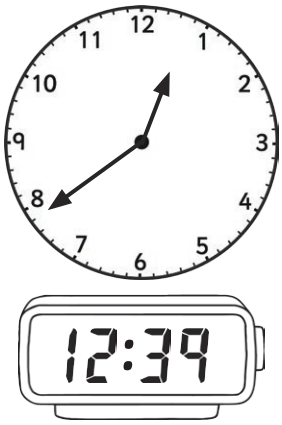

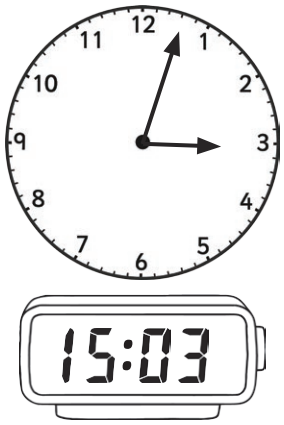

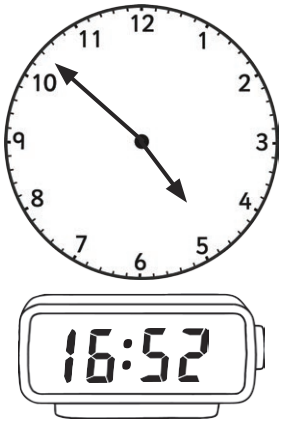

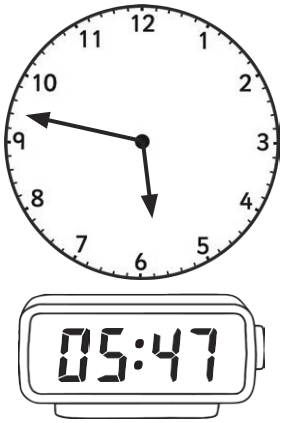

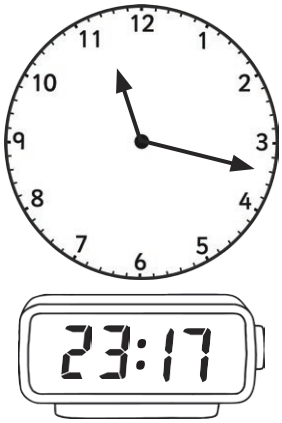

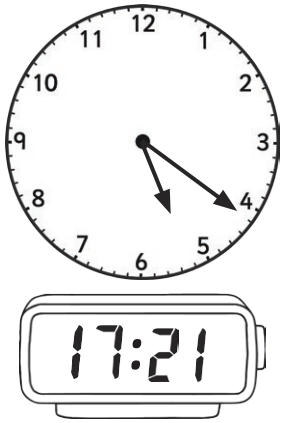

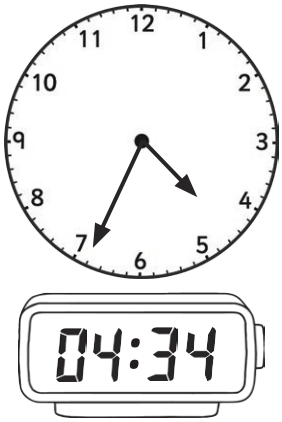

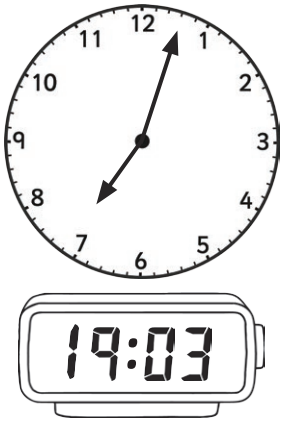

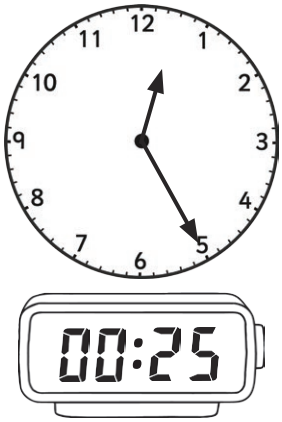

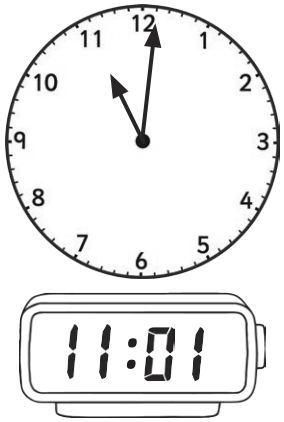

Draw the time on each clock to match the digital time.

# Compare the Time: Which Is Earlier? Answers

For each pair of clocks, ring the earlier time.

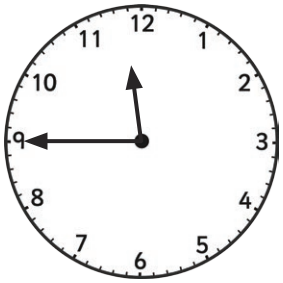

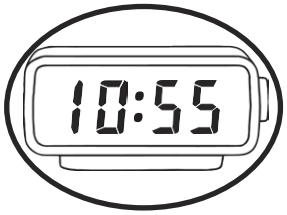


(morning)

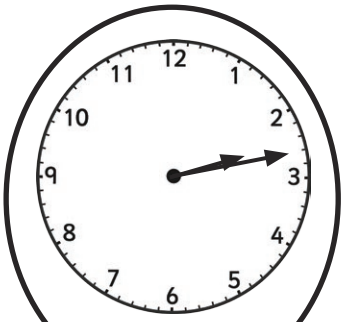

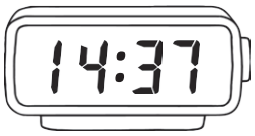


(afternoon)

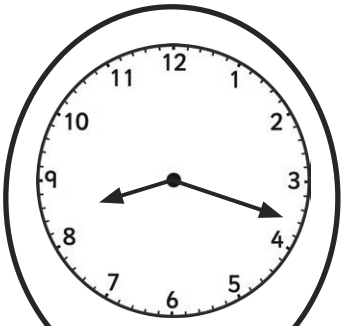

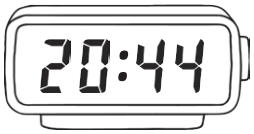


(evening)

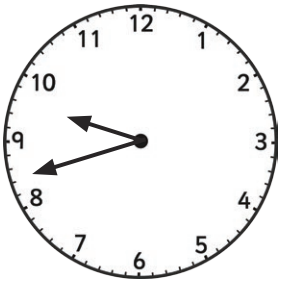

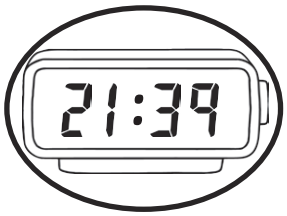


(evening)

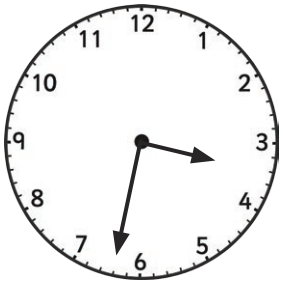

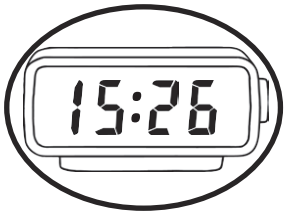


(afternoon)

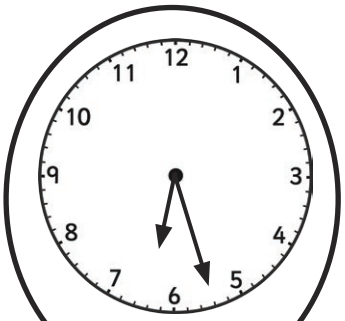

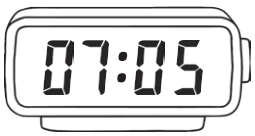


(morning)

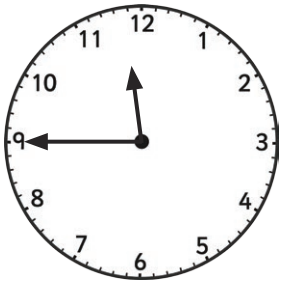

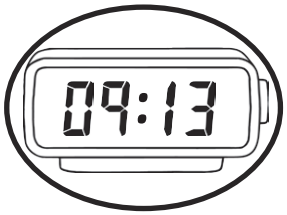


(morning)

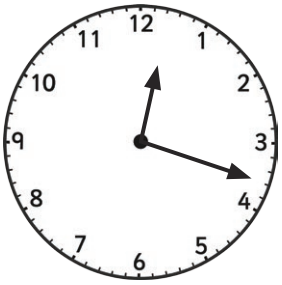

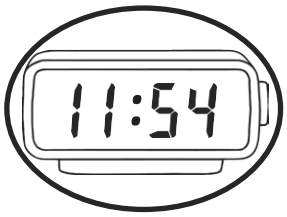


(afternoon)

# Tell the Time: Writing the Time

Write the time shown on each clock.

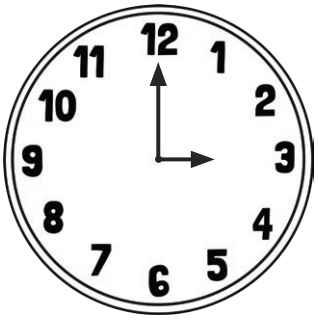

_____

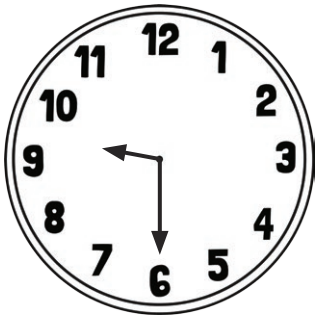

_____

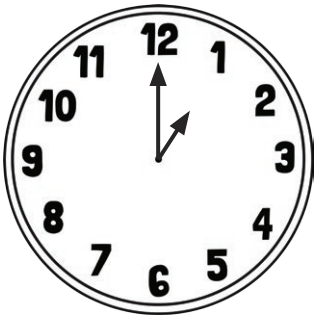

_____

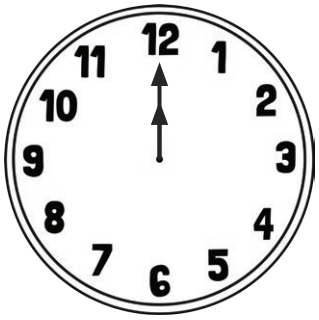

_____

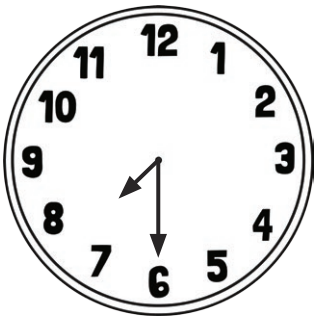

_____

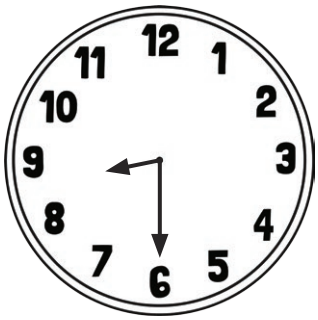

_____

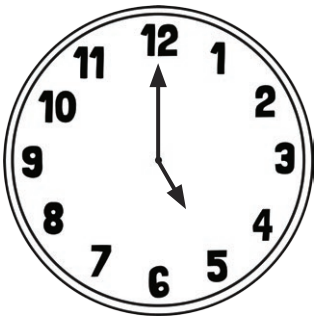

_____

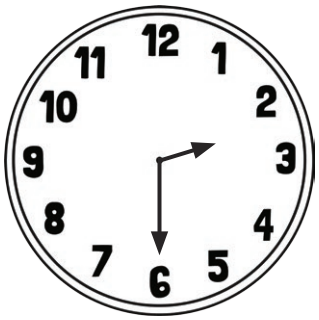

_____

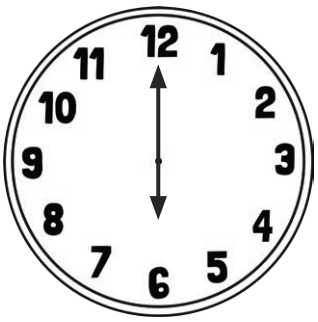

_____

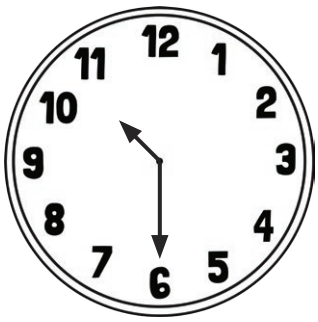

_____

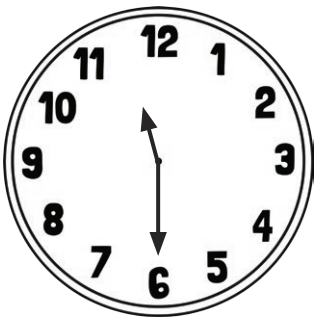

_____

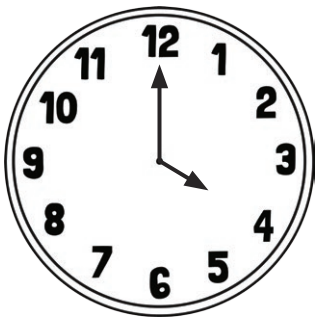

_____

# Tell the Time: Drawing the Time

Draw the time on each clock.

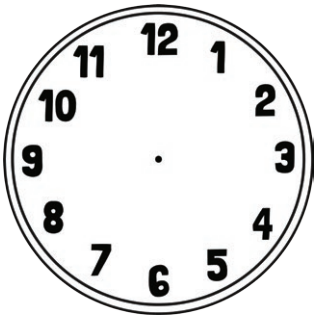

9 o'clock

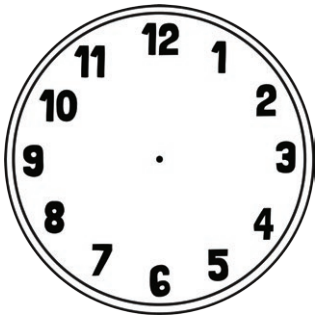

half past 3

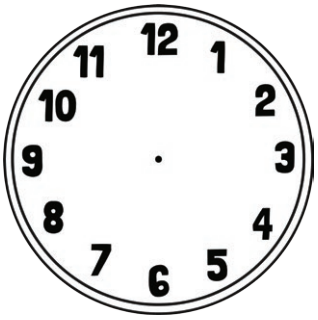

5 o'clock

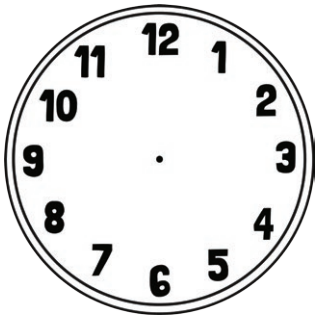

1 o'clock

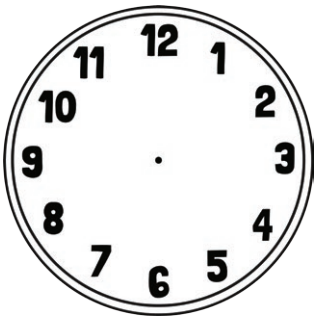

half past 7

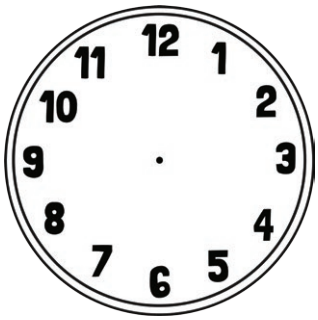

half past 8

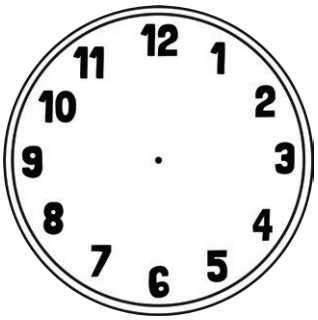

10 o'clock

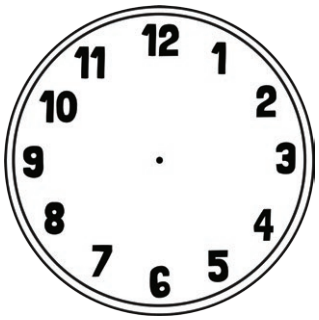

half past 12

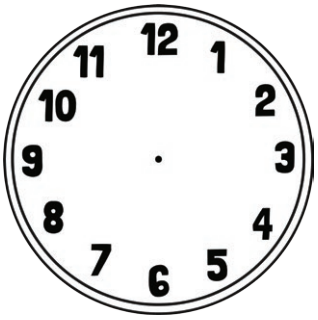

11 o'clock

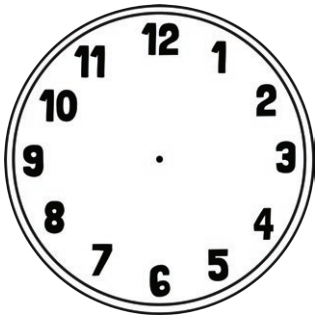

half past 4

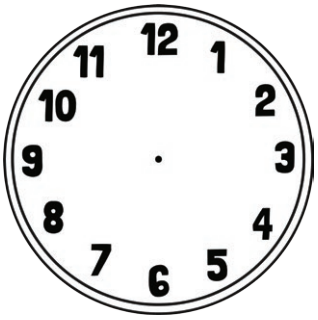

half past 6

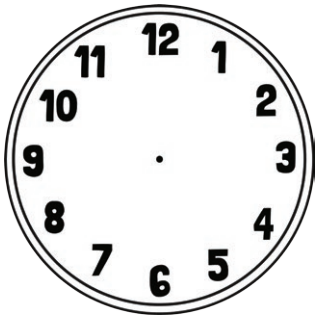

2 o'clock

# Tell the Time: Writing the Time
## **Answers**

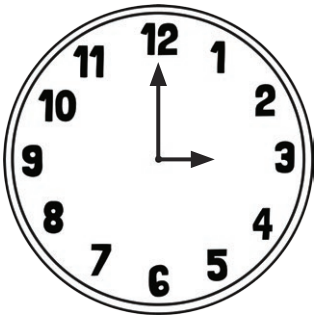

3 o'clock

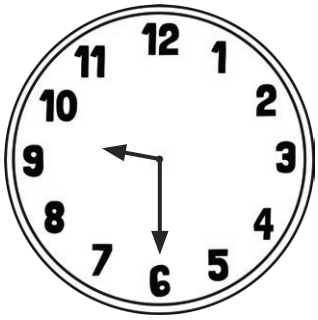

half past 9

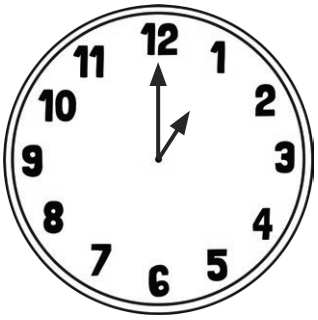

1 o'clock

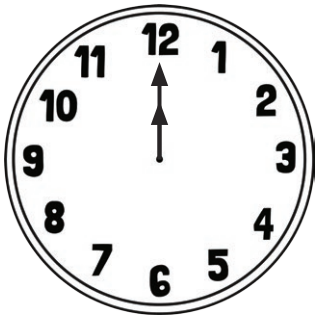

12 o'clock

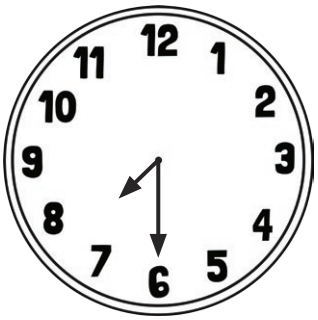

half past 7

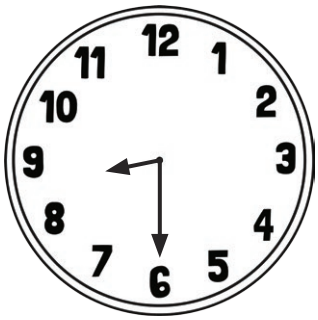

half past 8

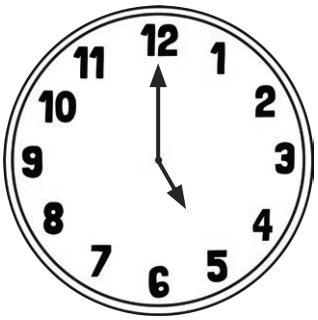

5 o'clock

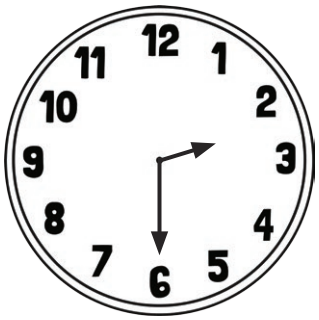

half past 2

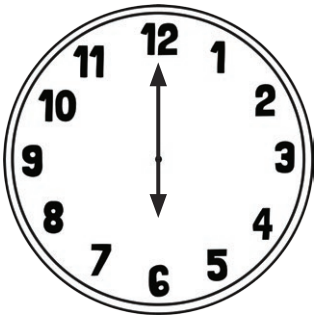

6 o'clock

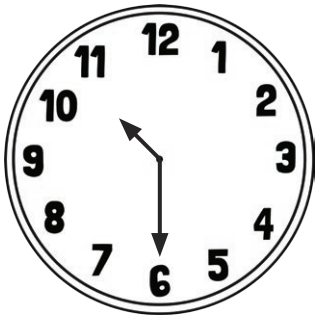

half past 10

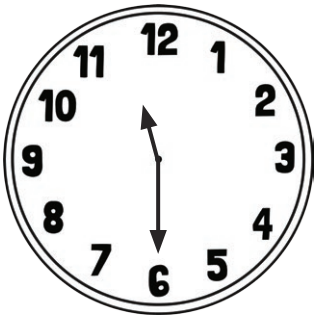

half past 11

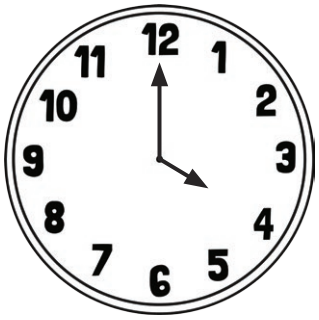

4 o'clock

# Tell the Time: Drawing the Time
# **Answers**

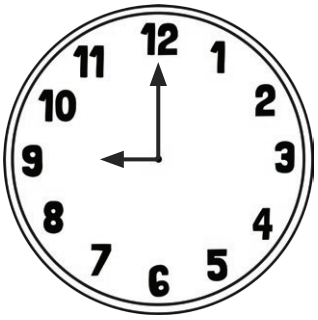

9 o'clock

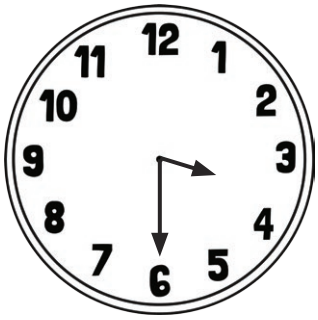

half past 3

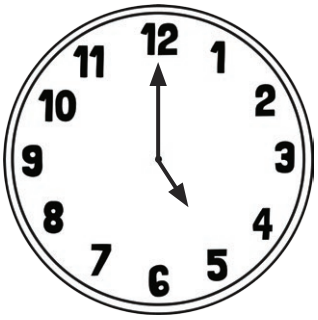

5 o'clock

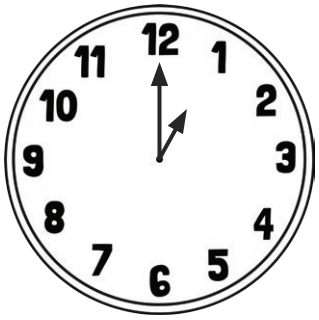

1 o'clock

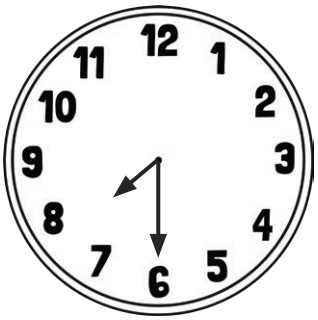

half past 7

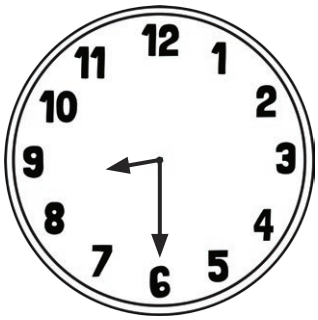

half past 8

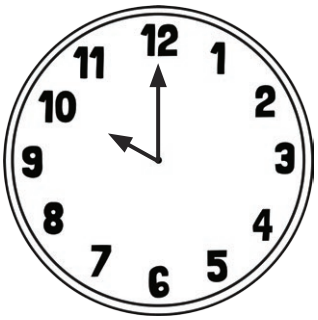

10 o'clock

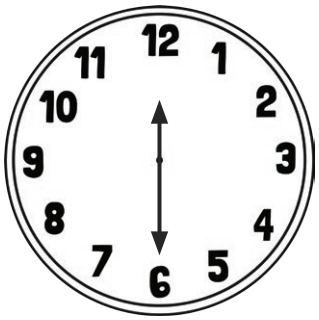

half past 12

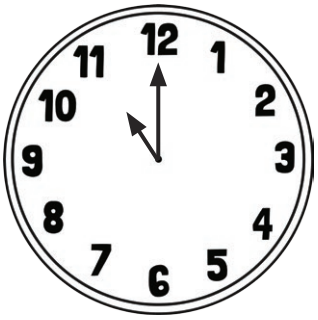

11 o'clock

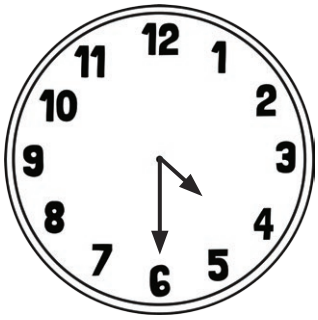

half past 4

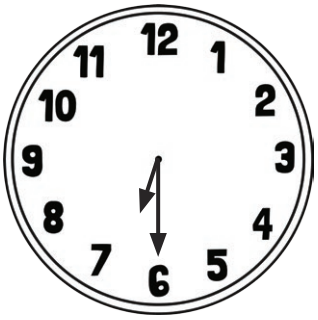

half past 6

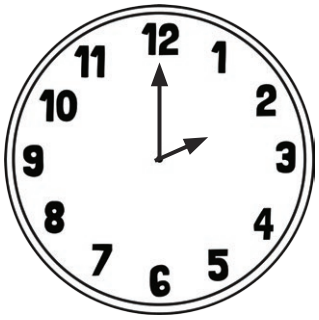

2 o'clock